مع تمنياتي بالنجاح والتفوق
مستر وليد المصري
معلم خبير رياضيات
م: ٠١٢٢٤٧٦٩٤٨

سلسلة سندباد التعليمية

Mathematics

Kindergarten
first level

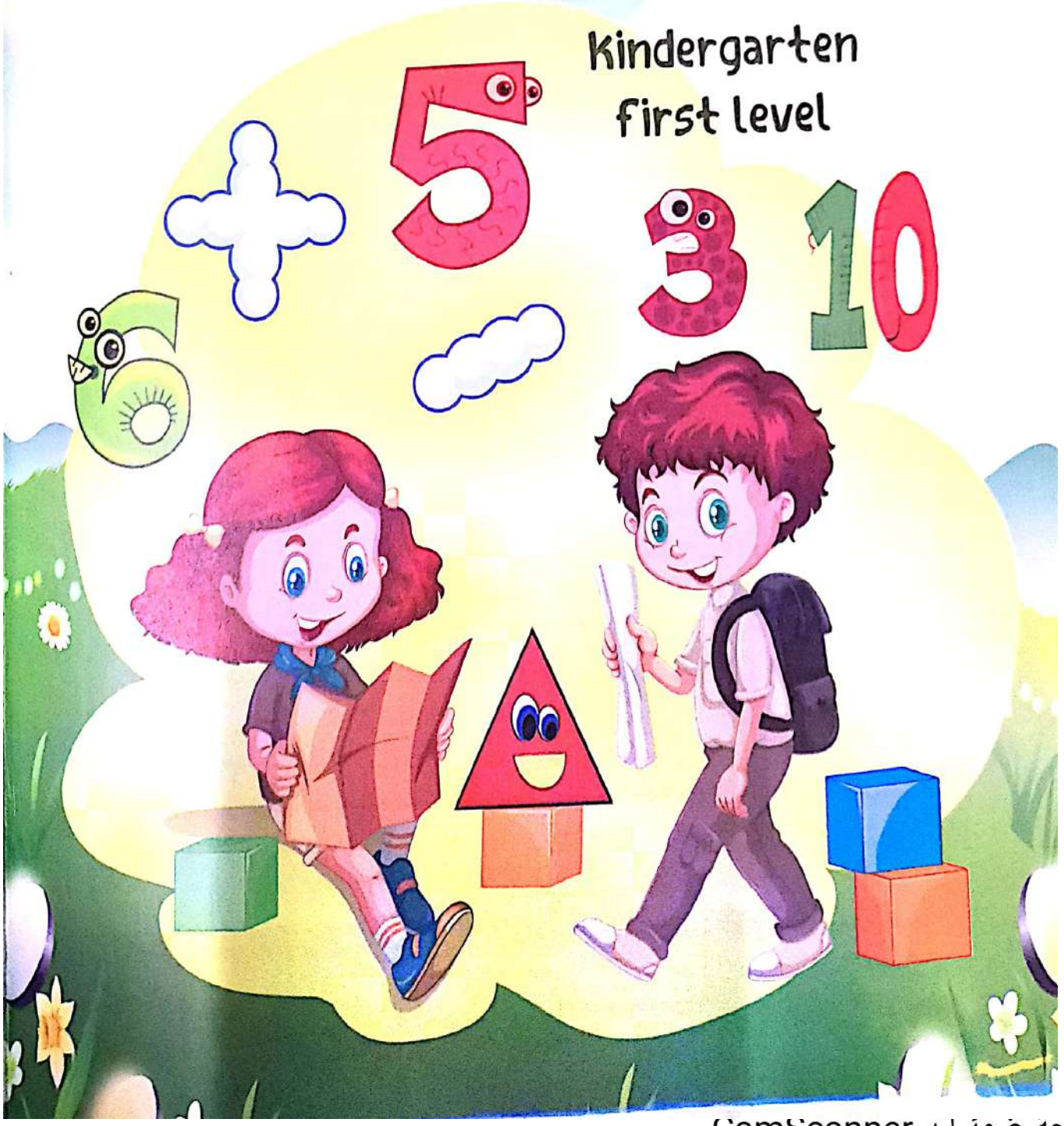

الممسوحة ضوئيا بـ CamScanner

Sinbad

MATH

For 4-5 Years

1 Term

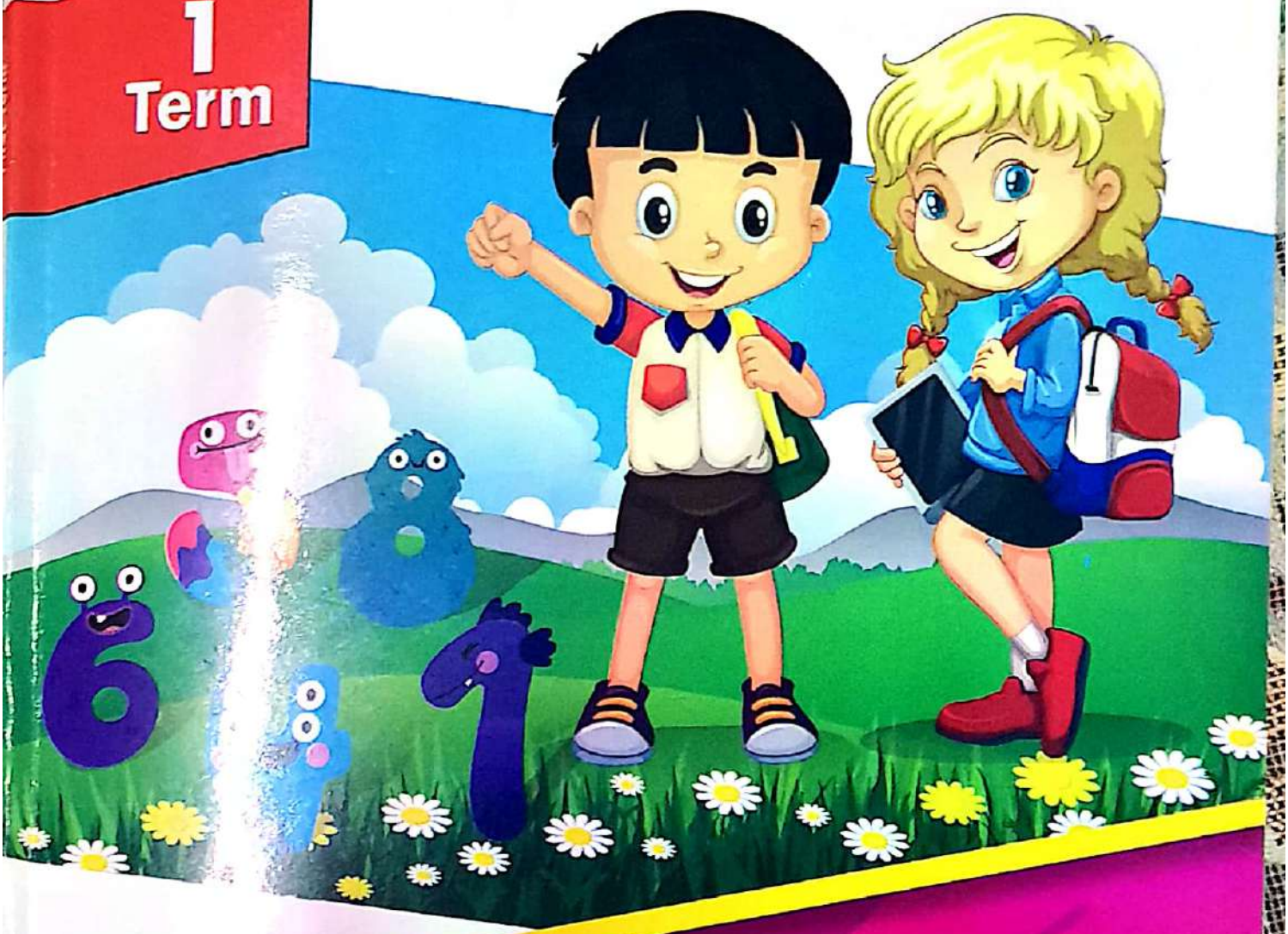

Get Free
Discover Book
With The Main Book

KG1

الممسوحة ضوئيا بـ CamScanner

Table of contents

Title	Page
Chapter 1	4
Chapter 2	27
Chapter 3	44
Chapter 4	70
Chapter 5	83
Chapter 6	94

تمنياتي بالنجاح والتفوق
مستر وليد الحسيني
معلم خبير رياضيات
م : ٠١٢٢٩٤٧٦٩٤٨

الممسوحة ضوئيا بـ CamScanner

Chapter 1

مع تمنياتي بالنجاح والتفوق
مستر وليد المصري
لغة عربية
م: ٠١٢٢٩٤٧٦٩١٨

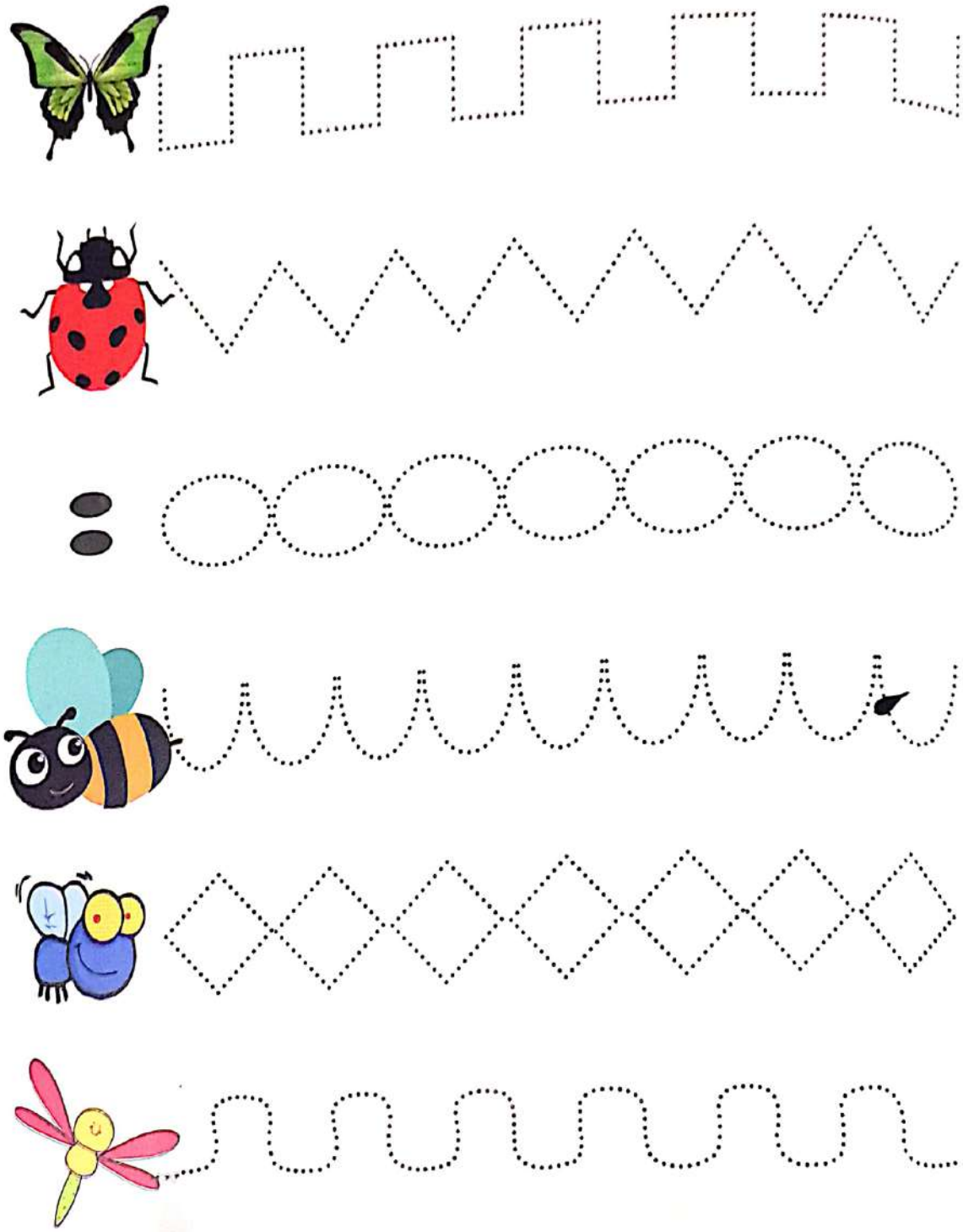

Trace the following dots .

الممسوحة ضوئيا بـ CamScanner

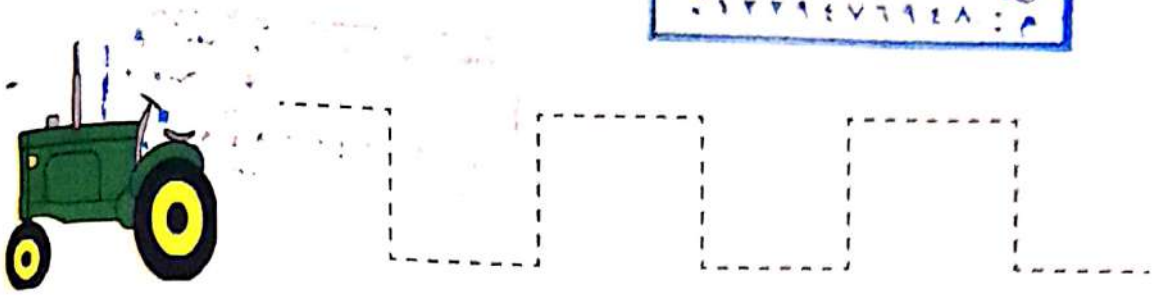

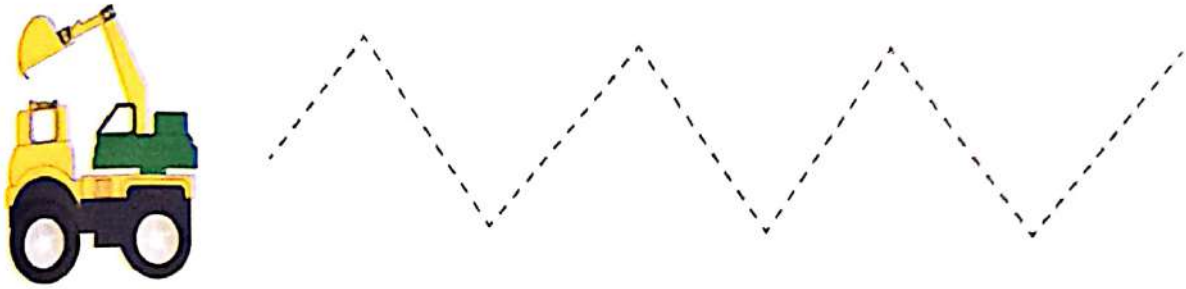

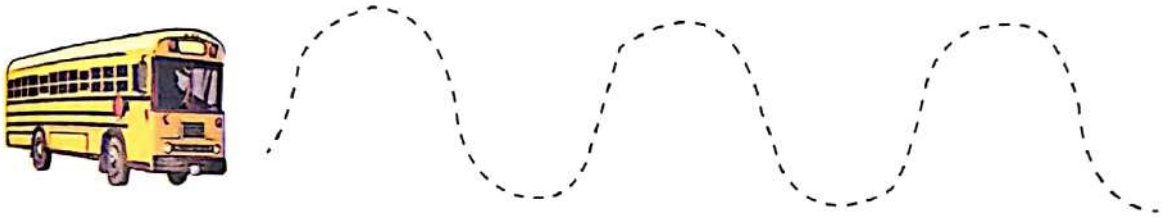

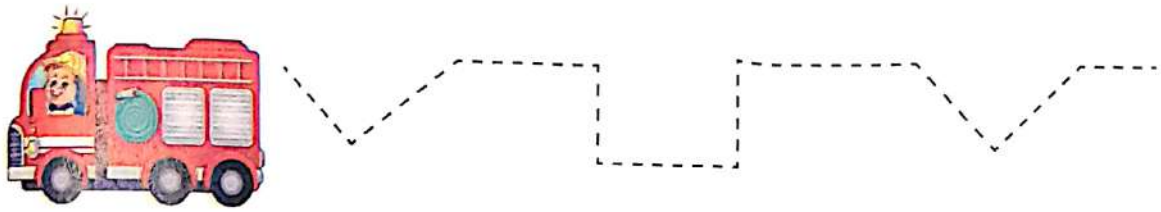

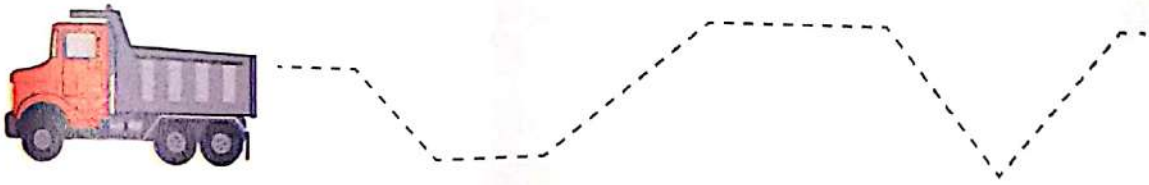

Trace the following dots .

بمقياس بالنجاح والتفوق
مستر وليد المصري
معلم خبير رياضيات
م : ٠١٢٢٩٤٧٦٩٤٨

الممسوحة ضوئيا بـ CamScanner

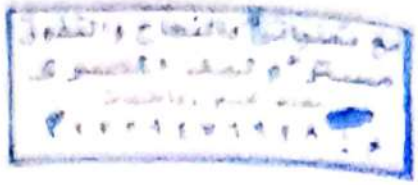

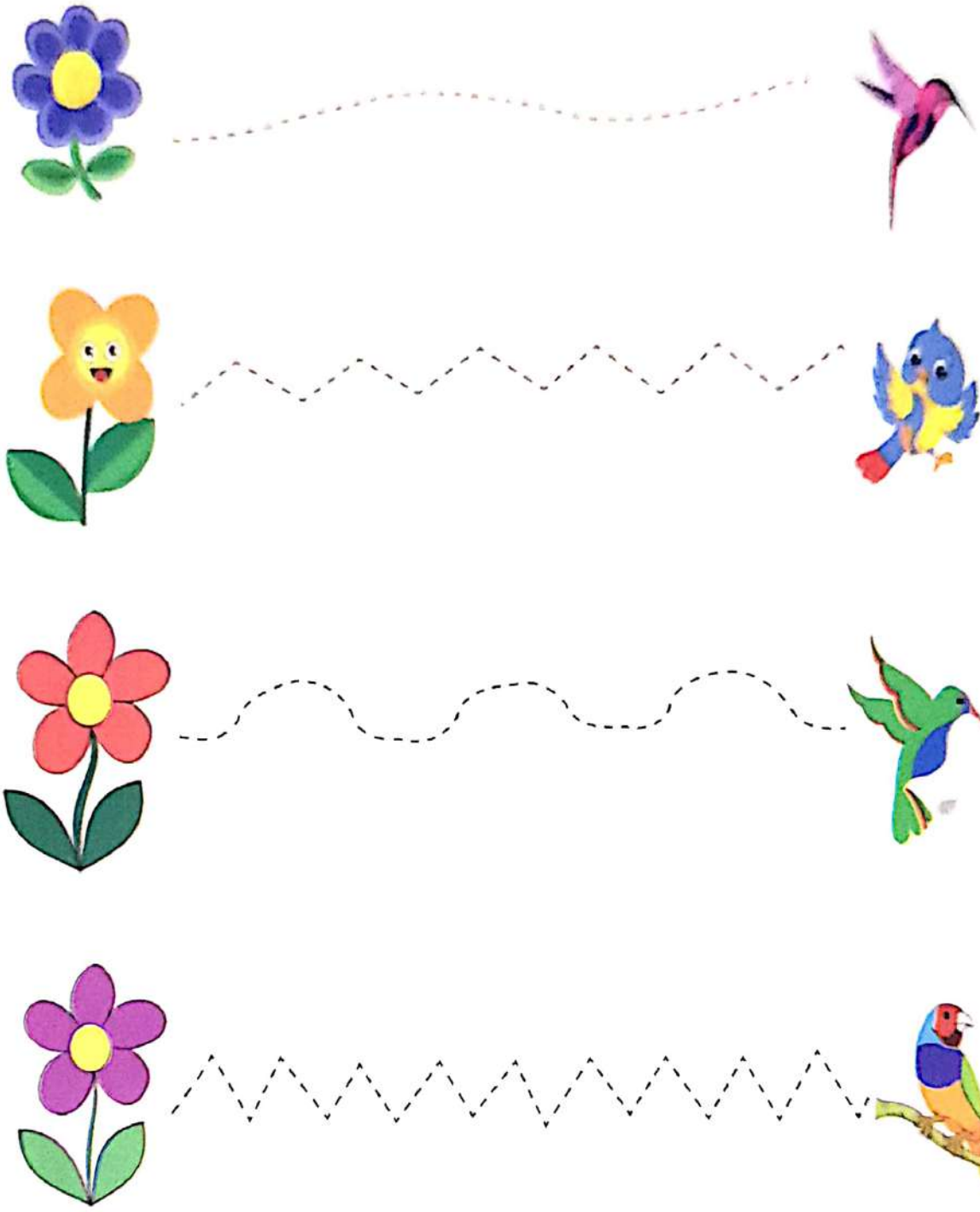

Trace the following dots .

الممسوحة ضوئيا بـ CamScanner

مع تمنياتى بالنجاح والتفوق
مستر وليد المصرى
معلم خبير رياضيات
م: ٠١٢٢٩٤٧٦٩٤٨

Trace and Write number 1 .

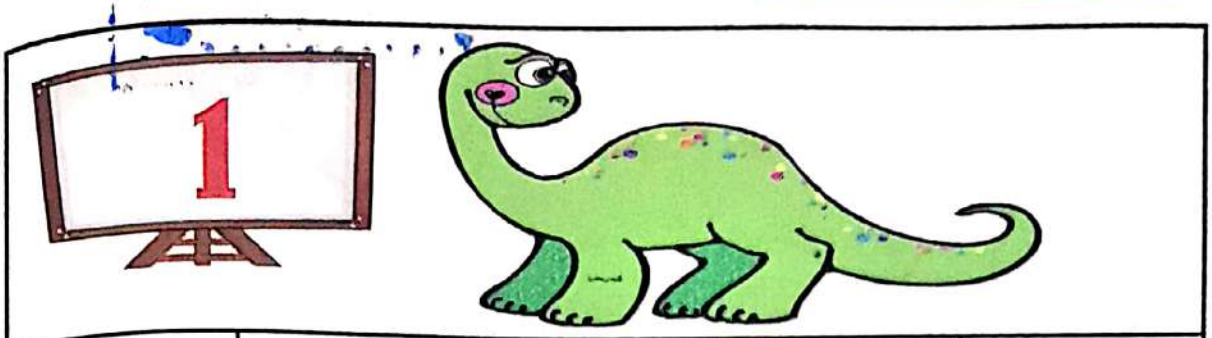

1	1	1	1	1
1	1	1	1	1
1				
1				

Circle the group that has 1 obiect.

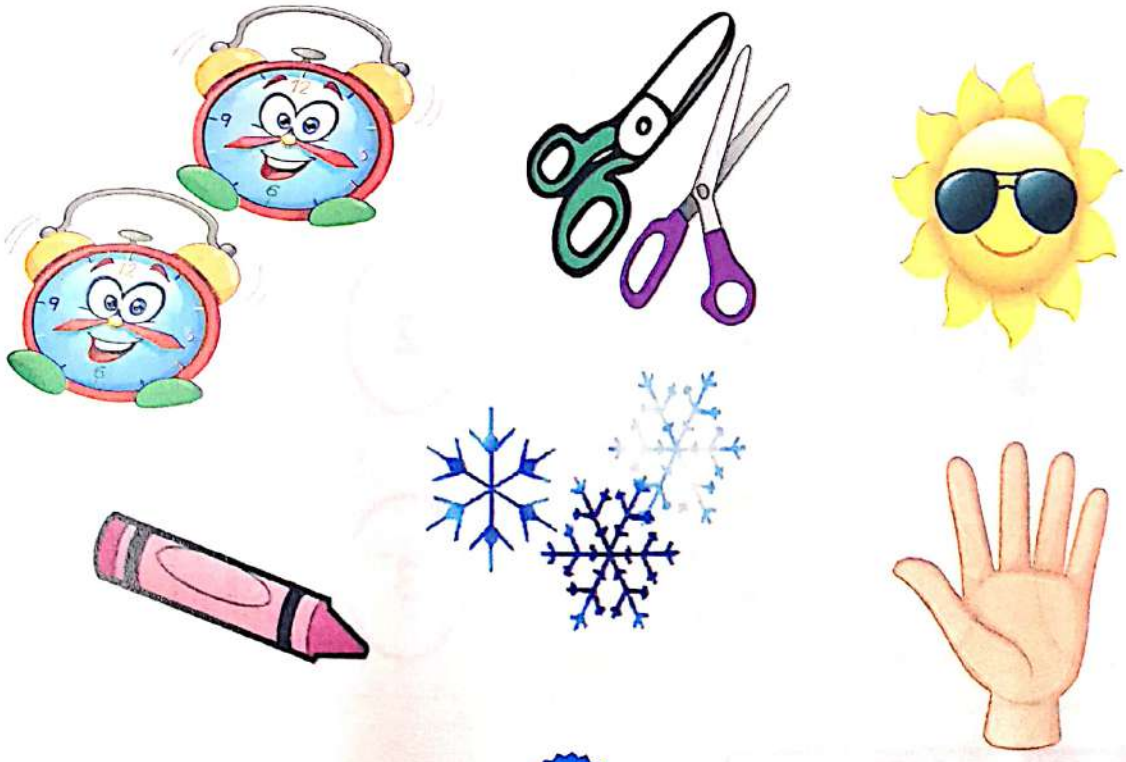

الممسوحة ضوئيا بـ CamScanner

Color the circle that has the number 1 in the maze .

1	2	1	3	2	2	1
3	1	1	2	3	1	3
2	1	1	3	1	3	2
1	3	3	1	2	1	1
1	1	2	2	3	3	2
1	3	3	1	2	1	1
3	1	1	2	3	1	3

مع تمنياتي بالنجاح والتفوق
مستر وليد المصري
معلم خبير رياضيات
م : ٠١٢٢٩٤٧٦٩٤٨

الممسوحة ضوئيا بـ CamScanner

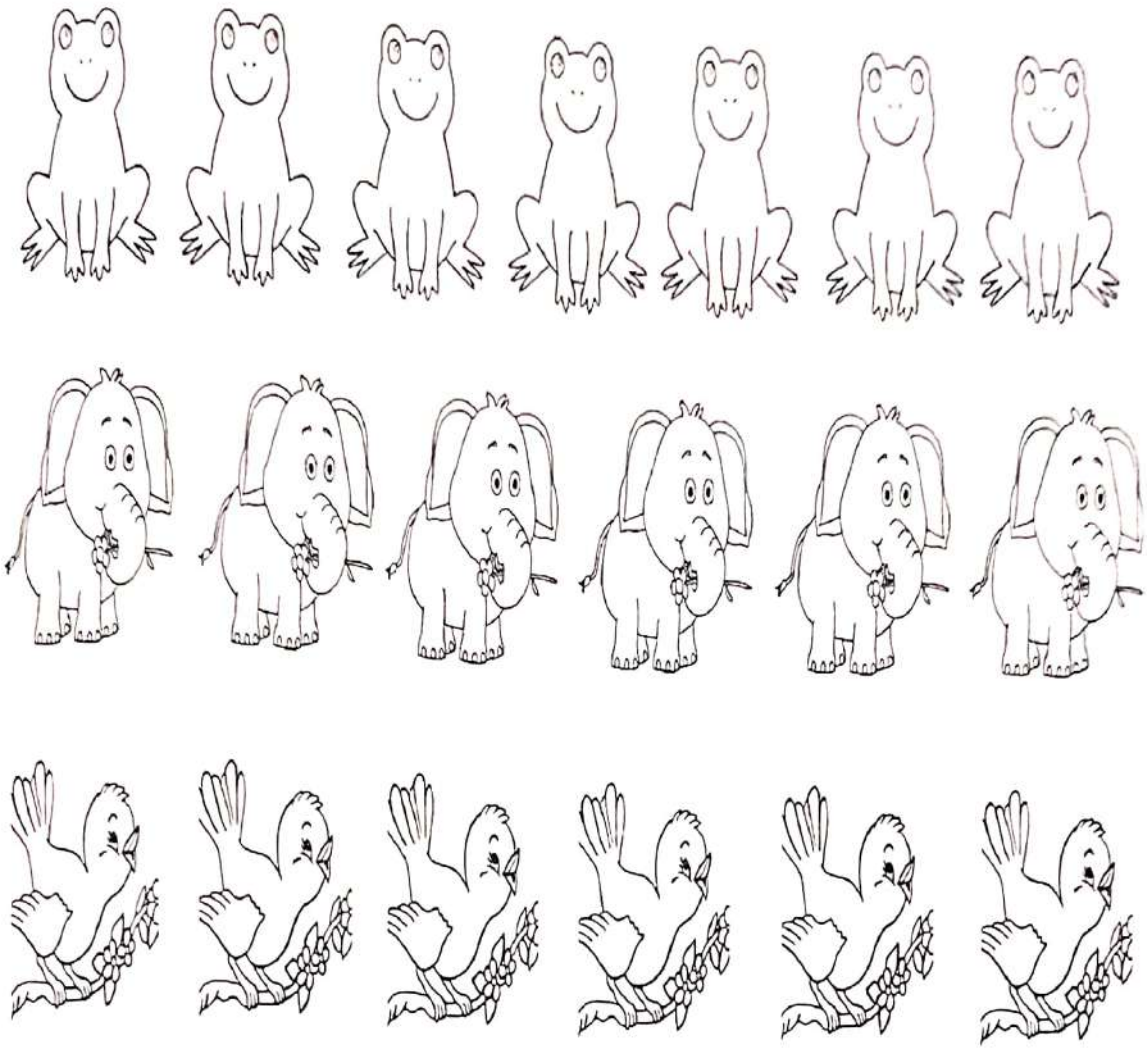

Color 1 in each row.

Complete the following table.

		1		
Colour	1	1	1	1
Trace	1	1	1	1
Write				

مع تمنياتى بالنجاح والتفوق
مستر وليد المصرى
معلم خبير رياضيات
م : ٠١٢٢٩٤٧٦٩٤٨

الممسوحة ضوئيا بـ CamScanner

Trace and Write number 2 .

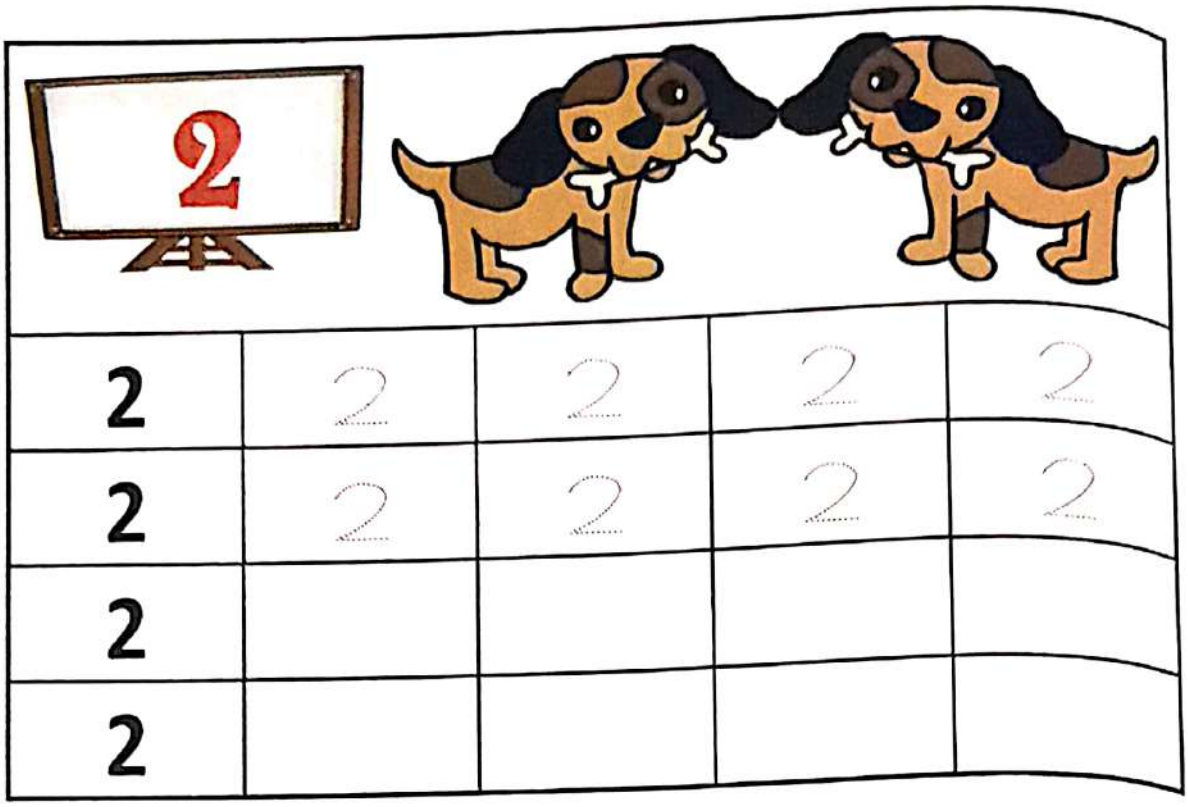

Circle the group that has 2 obiect.

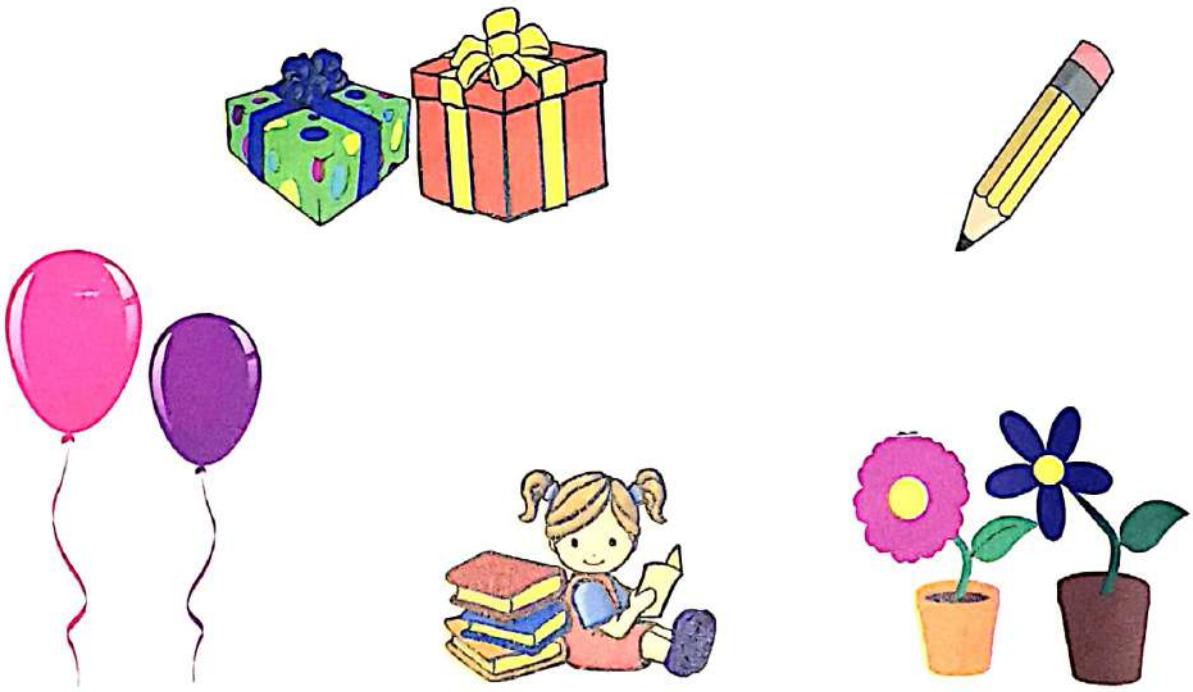

مع تمنياتي بالنجاح والتفوق
مستر وليد المصري
معلم خبير رياضيات
م : ٠١٢٢٩٤٧٦٩٤٨

الممسوحة ضوئيا بـ CamScanner

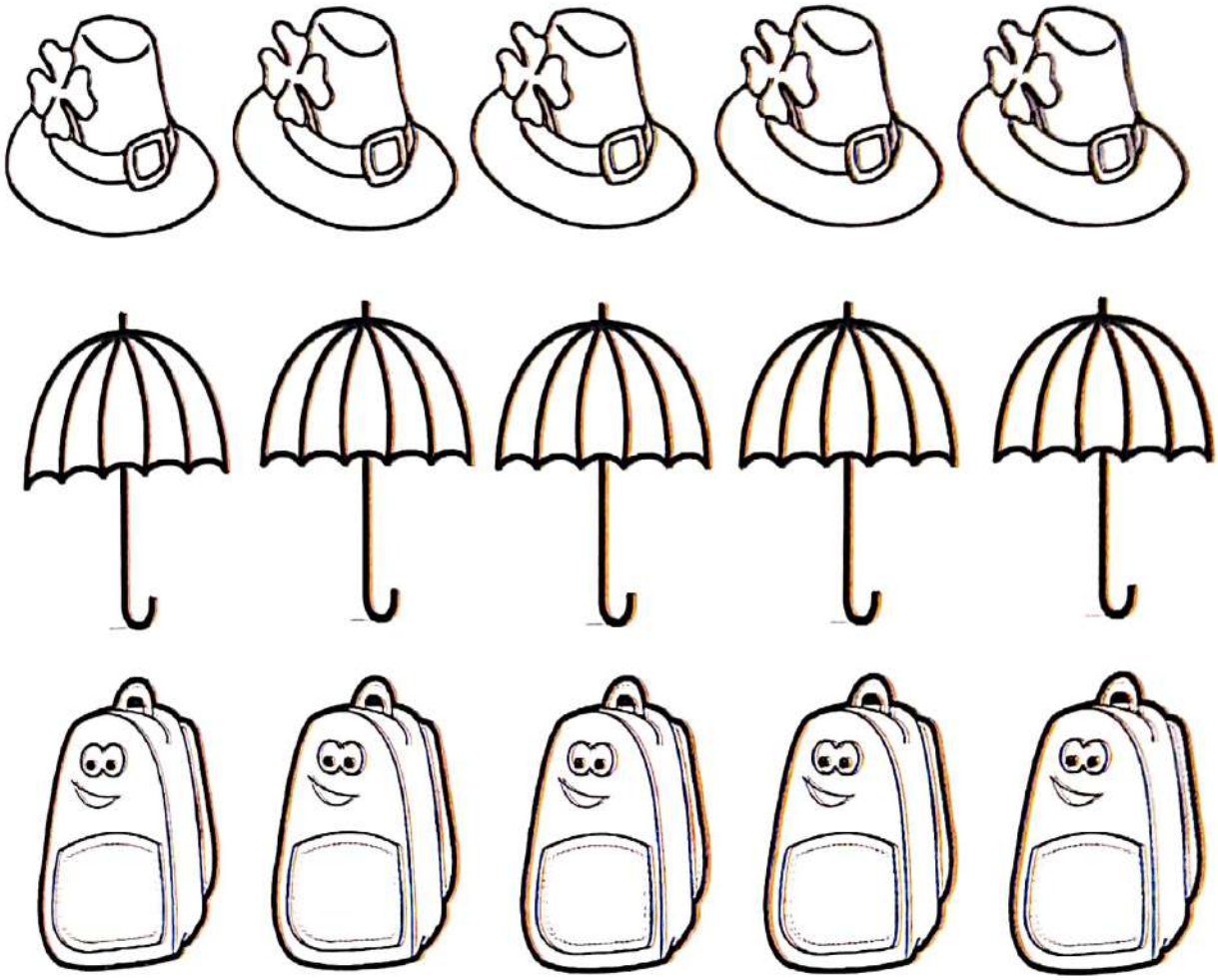

Color 2 in each row.

Complete the following table.

		2		
Colour	2	2	2	2
Trace	2	2	2	2
Write				

مع تمنياتي بالنجاح والتفوق
مستر وليد المصري
معلم خبير رياضيات
م: ٠١٢٢٩٤٧٦٩٤٨

الممسوحة ضوئيا بـ CamScanner

Count and Circle the correct number .

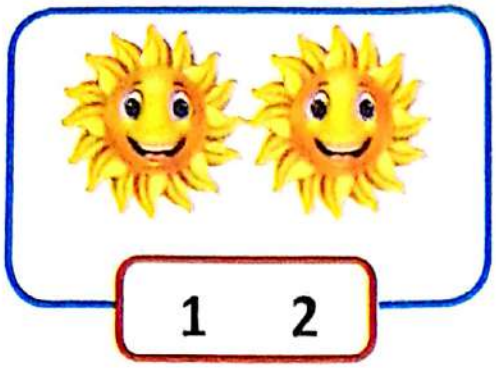

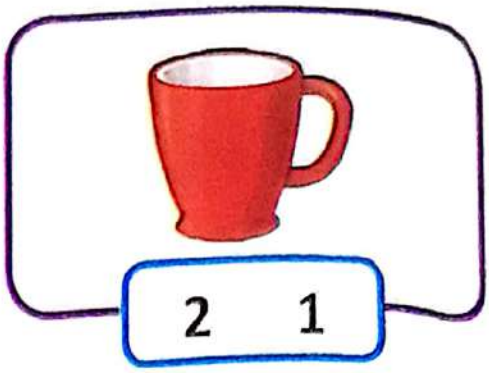

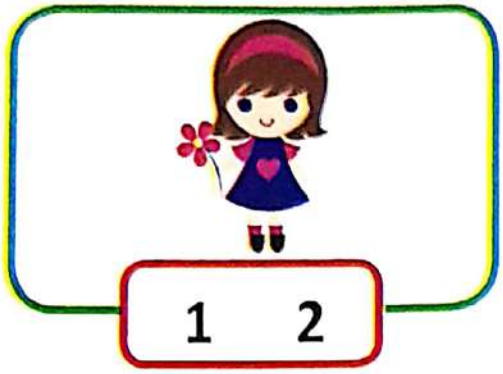

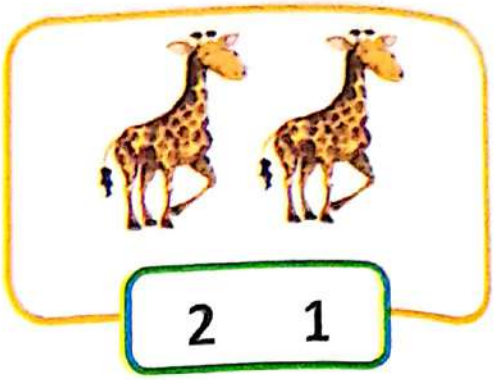

Count and Write the correct number .

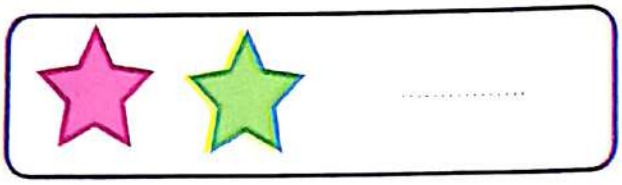

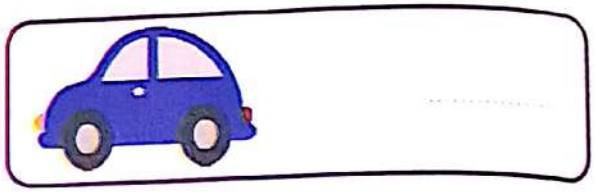

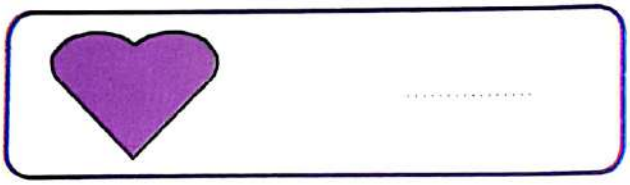

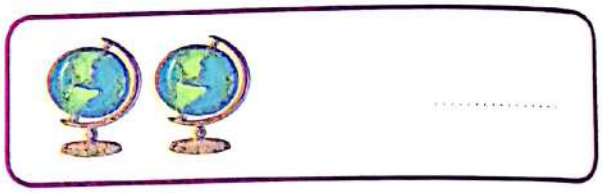

مع تمنياتي بالنجاح والتفوق
مستر وليد المصري
معلم خبير رياضيات
م : ٠١٢٢٩٤٧٦٩٤٨

الممسوحة ضوئيا بـ CamScanner

مع تمنياتي بالنجاح والتفوق
مستر وليد المصري
معلم خبير رياضيات
م: ٠١٢٢٩٤٧٦٩٤٨

Trace and Write number 3 .

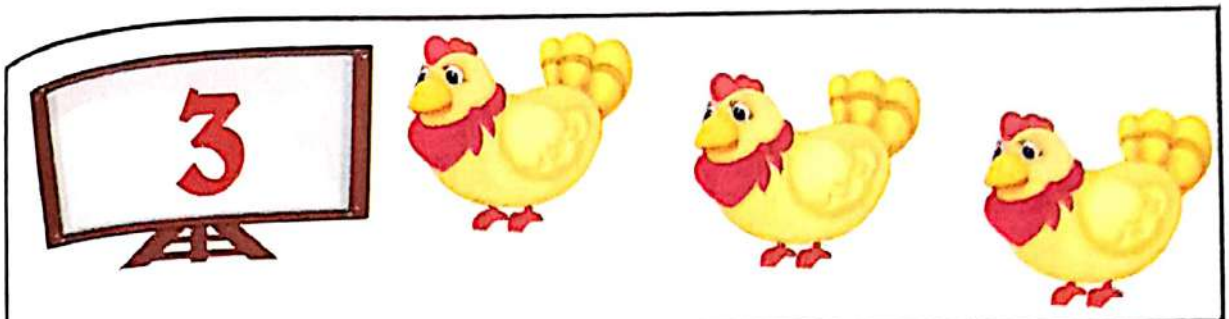

3	3	3	3	3
3	3	3	3	3
3				
3				

Circle the group that has 3 obiect.

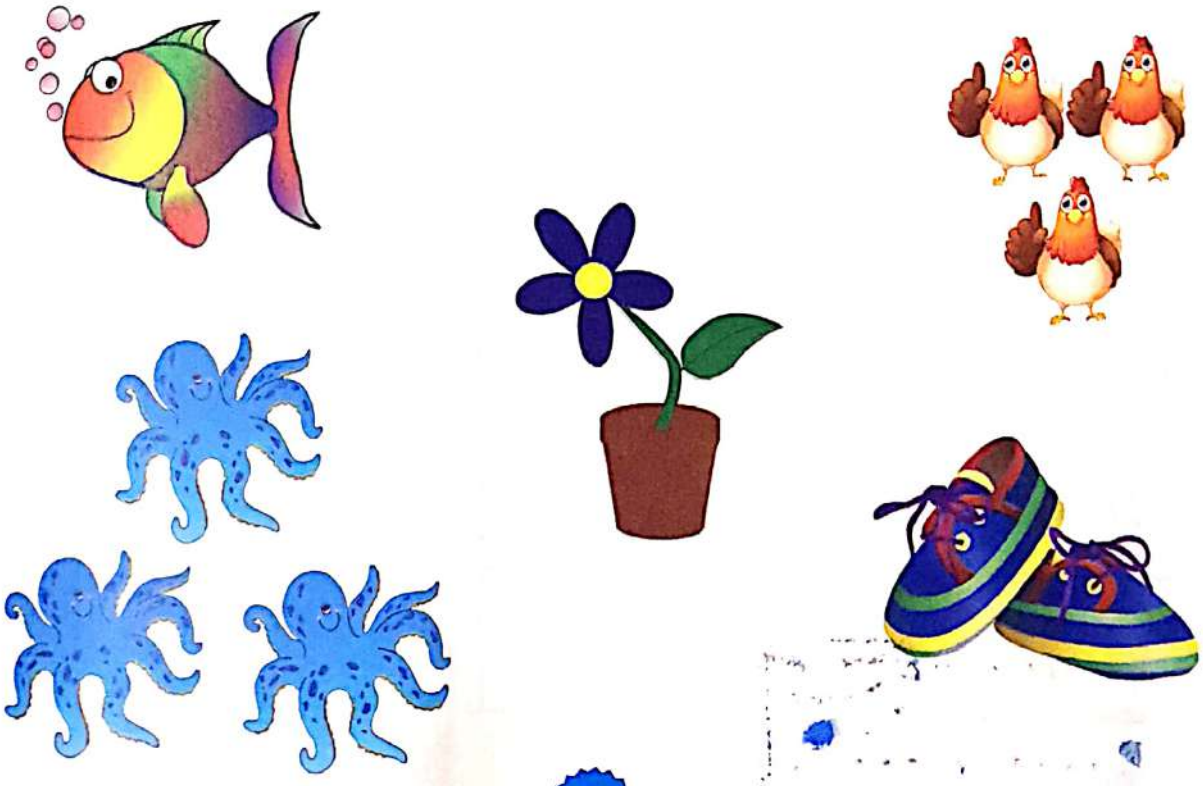

الممسوحة ضوئيا بـ CamScanner

مع تمنياتي بالنجاح والتفوق
مستر وليد المصري
معلم خبير رياضيات
م: ٠١٢٢٩٤٧٦٩٤٨

Color 3 in each row.

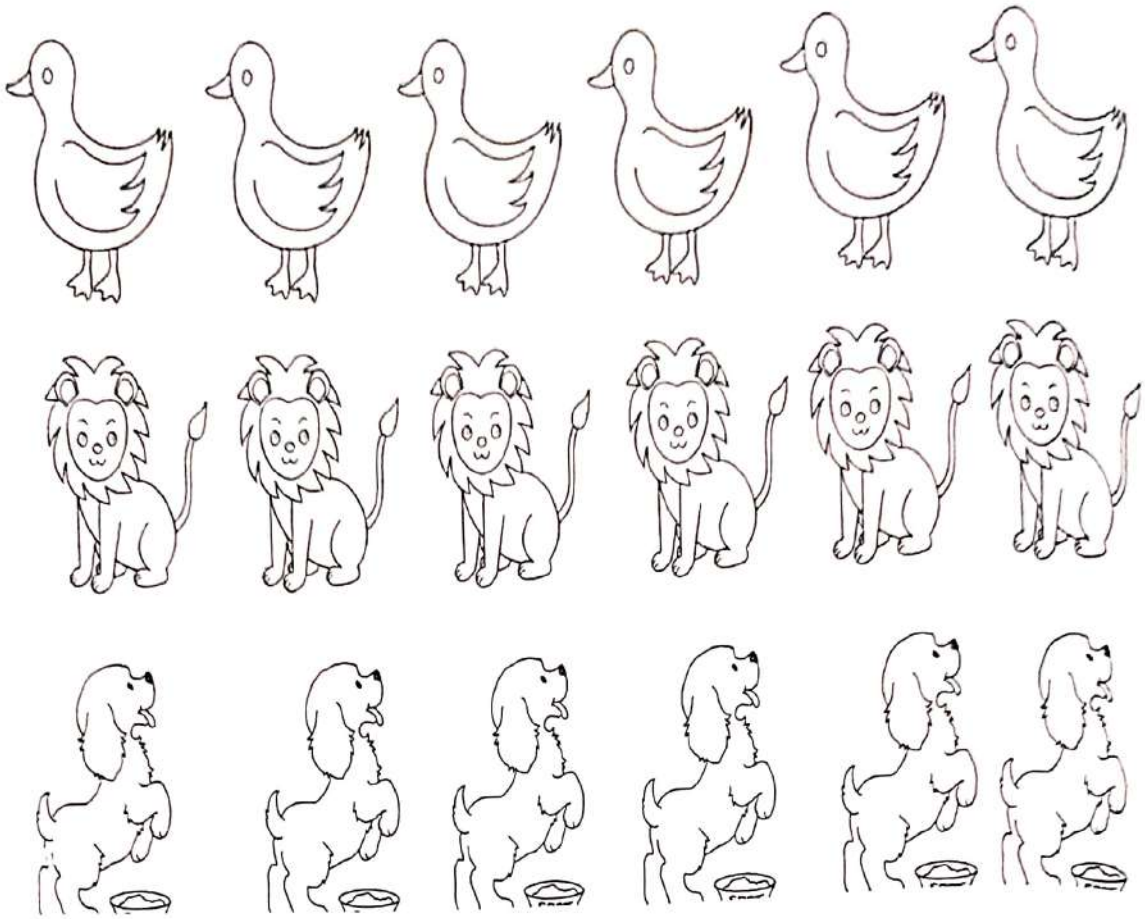

Complete the following table.

		3		
Colour	3	3	3	3
Trace	3	3	3	3
Write				

الممسوحة ضوئيا بـ CamScanner

Count and Circle the correct number .

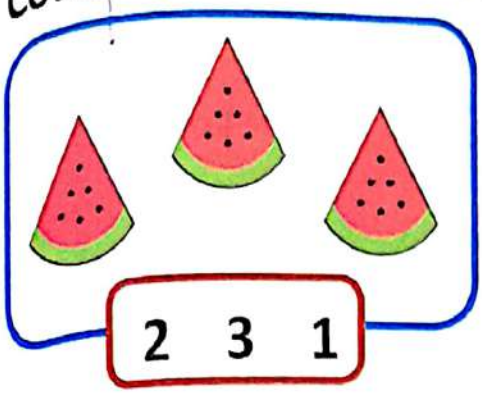

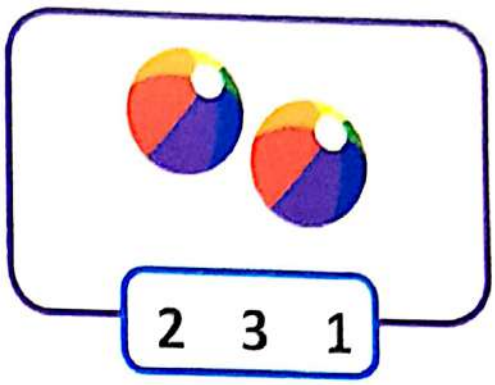

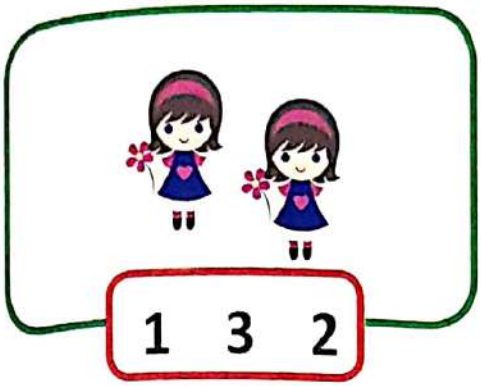

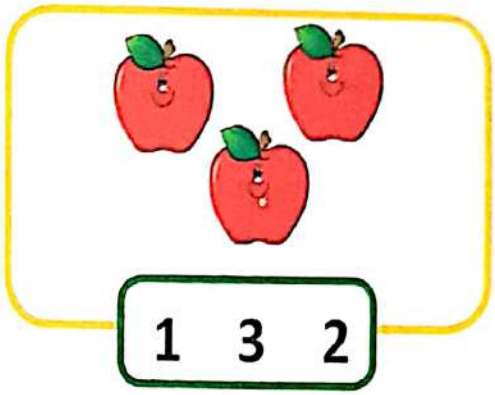

Count and Write the correct number .

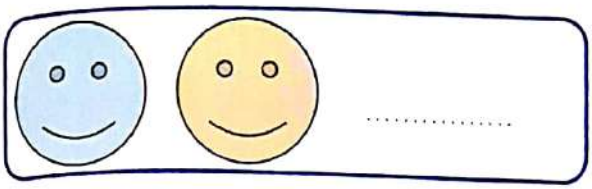

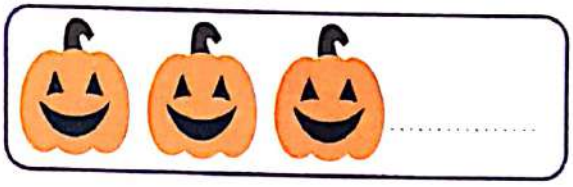

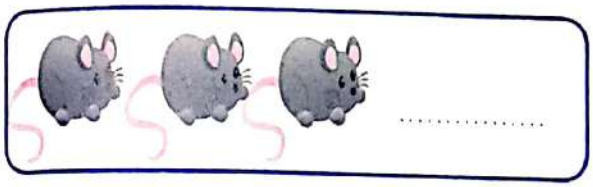

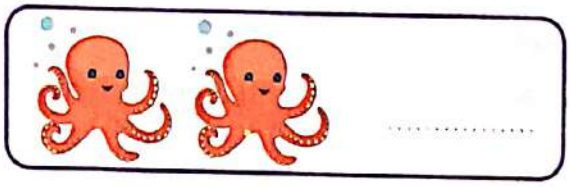

مع تمنياتى بالنجاح والتفوق
مستر وليد المصرى
معلم خبير رياضيات
م : ٠١٢٢٩٤٧٦٩٤٨

الممسوحة ضوئيا بـ CamScanner

Trace and Write number 4 .

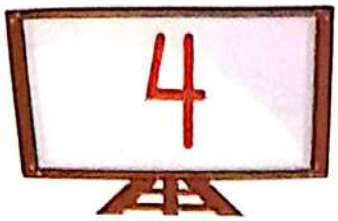

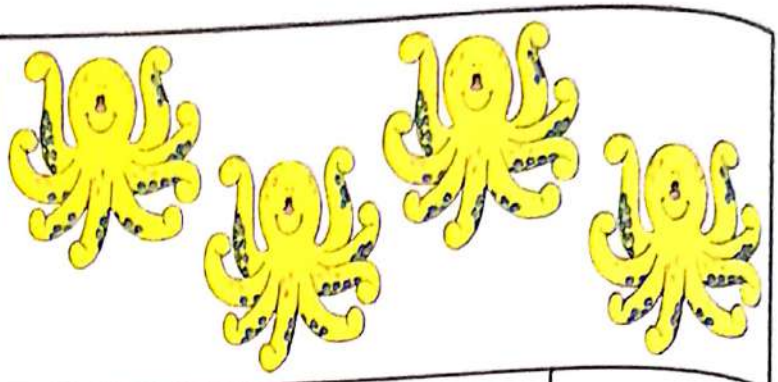

4	4	4	4	4
4	4	4	4	4
4				
4				

Circle the group that has 4 obiect.

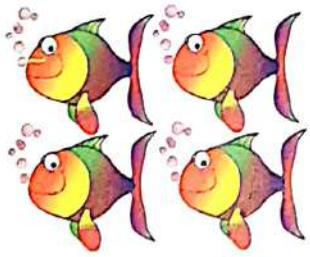

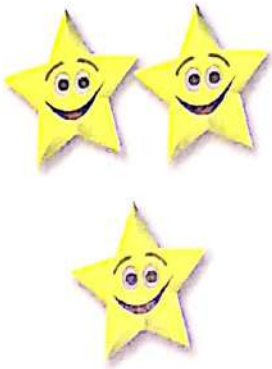

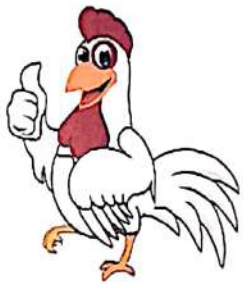

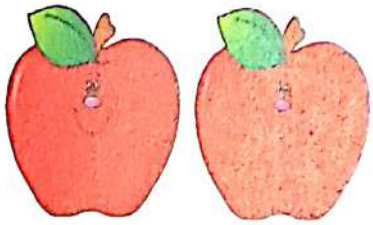

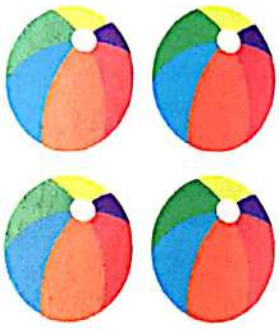

مع تمنياتي بالنجاح والتفوق
مستر وليد المصري
معلم خبير رياضيات
م : ٠١٢٢٩٤٧٦٩٤٨

الممسوحة ضوئيا بـ CamScanner

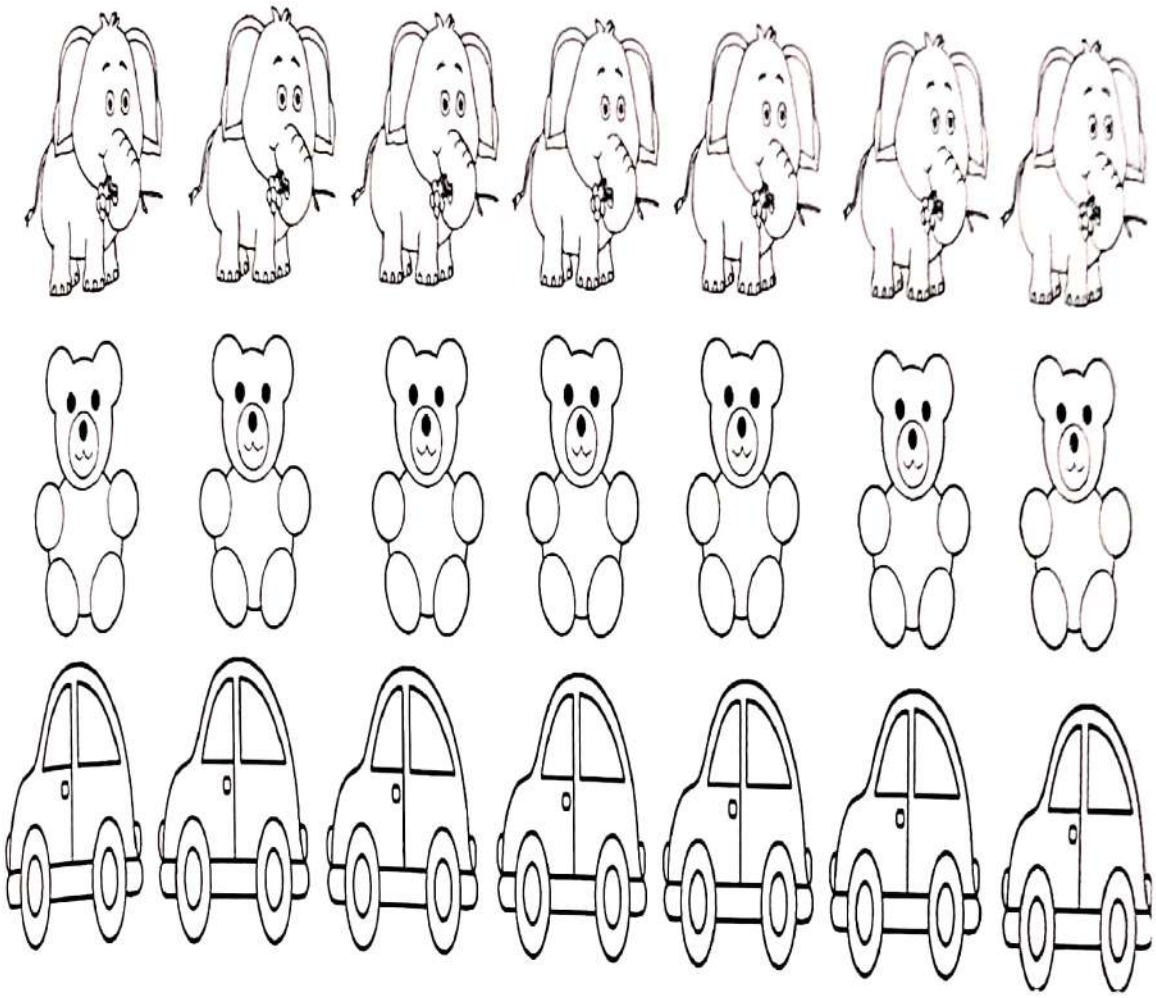

Color 4 in each row.

Complete the following table.

		4		
Colour	4	4	4	4
Trace	4	4	4	4
Write				

مع تمنياتي بالنجاح والتفوق
مستر وليد المصرى
معلم خبير رياضيات
م: ٠١٢٢٩٤٧٦٩٤٨

الممسوحة ضوئيا بـ CamScanner

Count and Circle the correct number .

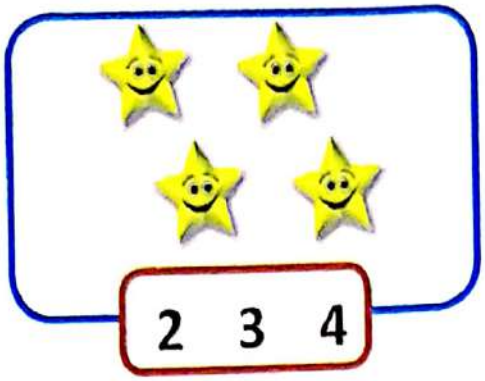

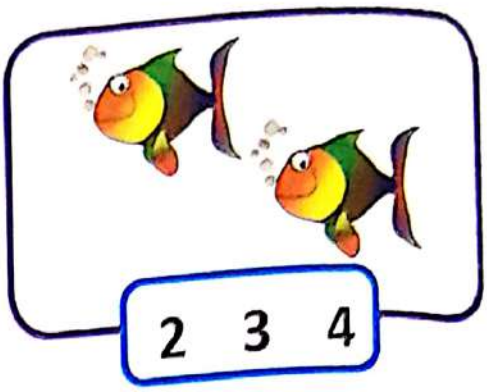

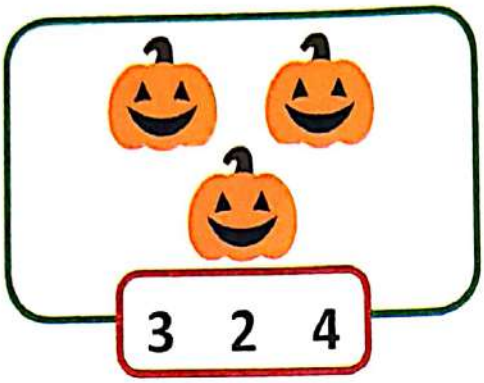

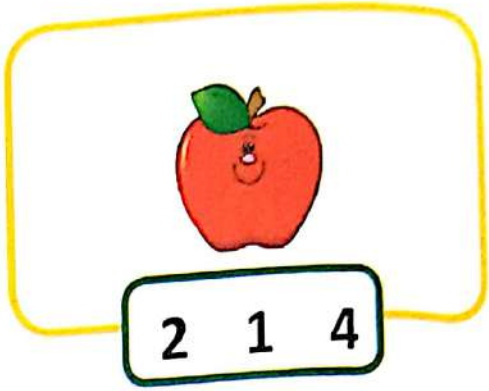

Count and Write the correct number .

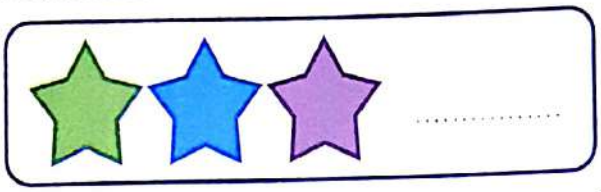

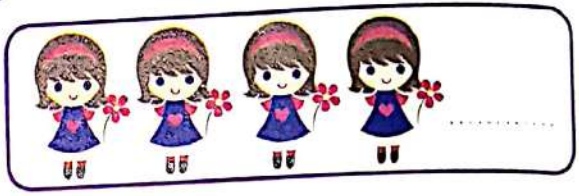

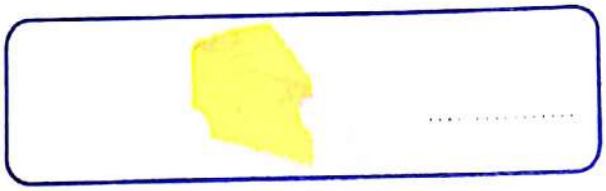

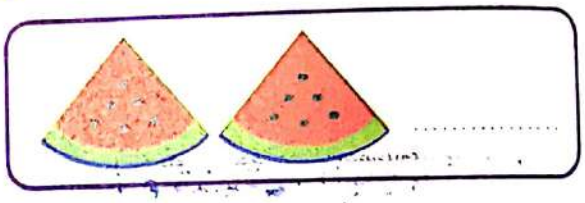

مع تمنياتي بالنجاح والتفوق
مستر وليد المصري
معلم خبير رياضيات
م: ٠١٢٢٩٤٧٦٩٤٨

الممسوحة ضوئيا بـ CamScanner

Trace each shape and say the name out loud.

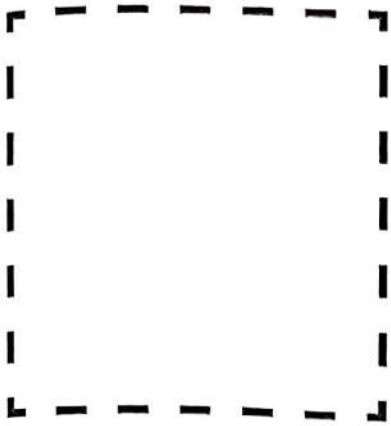

Square

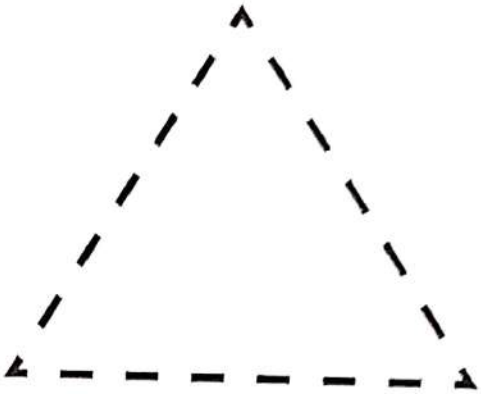

Triangle

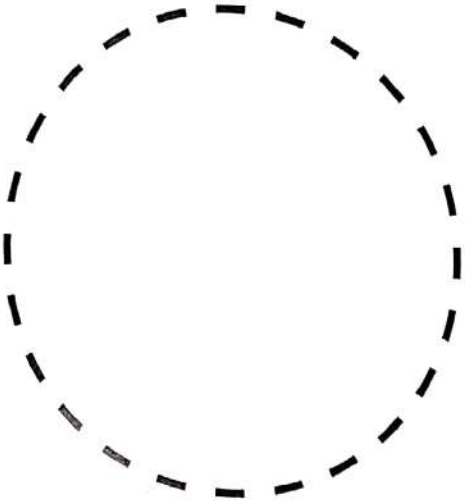

Circle

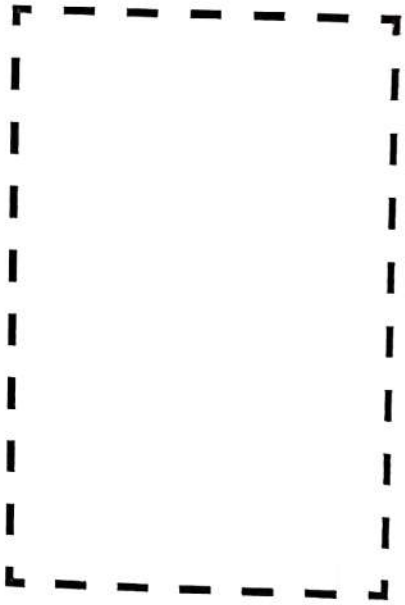

Rectangle

مع تمنياتي بالنجاح والتفوق
مستر وليد المصري
معلم خبير رياضيات
م: ٠١٢٢٩٤٧٦٩٤٨

الممسوحة ضوئيا بـ CamScanner

مع تمنياتي بالنجاح والتفوق
مستر وليد المصري
٠١٢٢٩٤٧٦٩٤٨

Triangle

Trace .

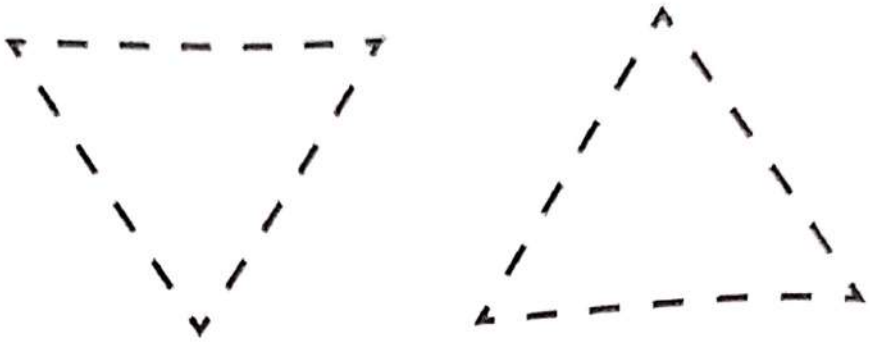

Draw a circle around the objects that look like a triangle .

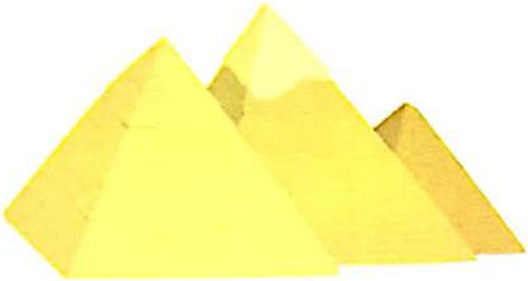

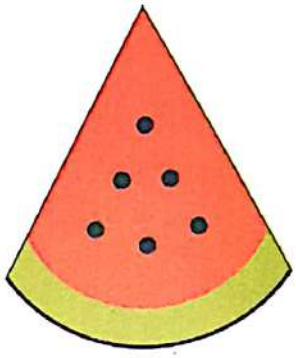

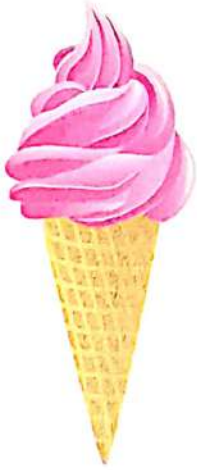

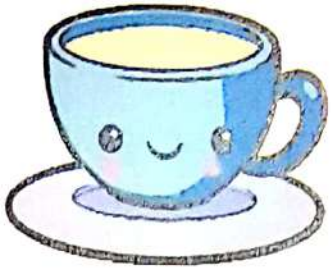

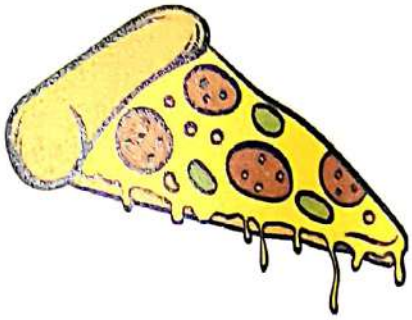

الممسوحة ضوئيا بـ CamScanner

Square

Trace .

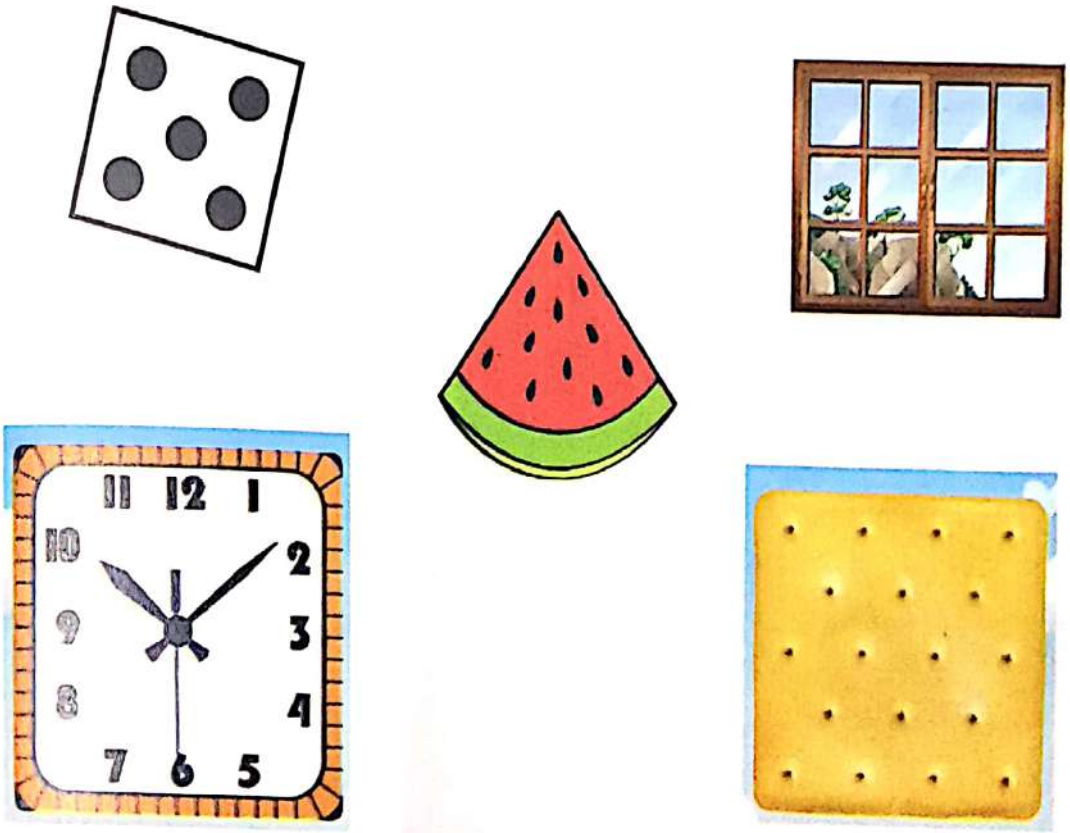

Draw a circle around the objects that look like a square.

الممسوحة ضوئيا بـ CamScanner

Rectangle

Trace .

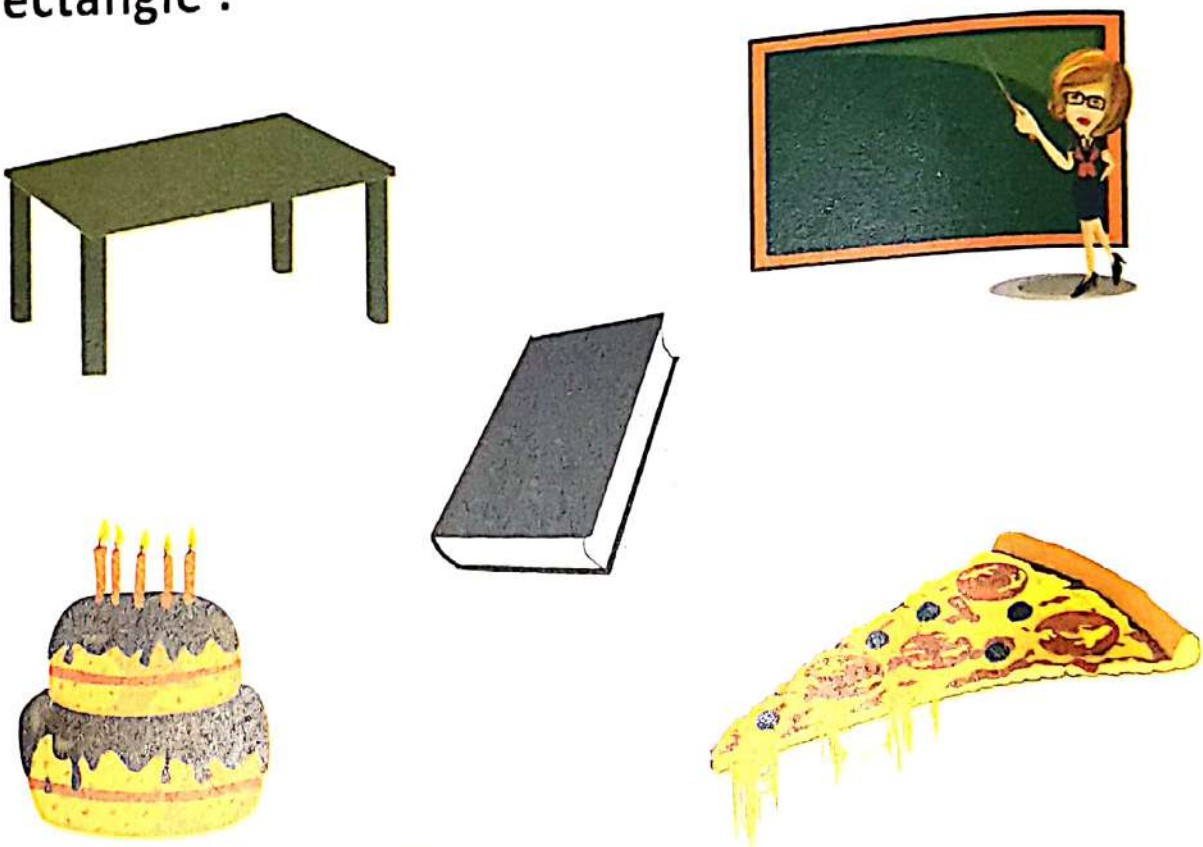

Draw a circle around the objects that look like a rectangle .

مع تمنياتي بالنجاح والتفوق
مستر وليد المصري
معلم خبير رياضيات
م : ٠١٢٢٩٤٧٦٩٤٨

الممسوحة ضوئيا بـ CamScanner

Circle

Trace .

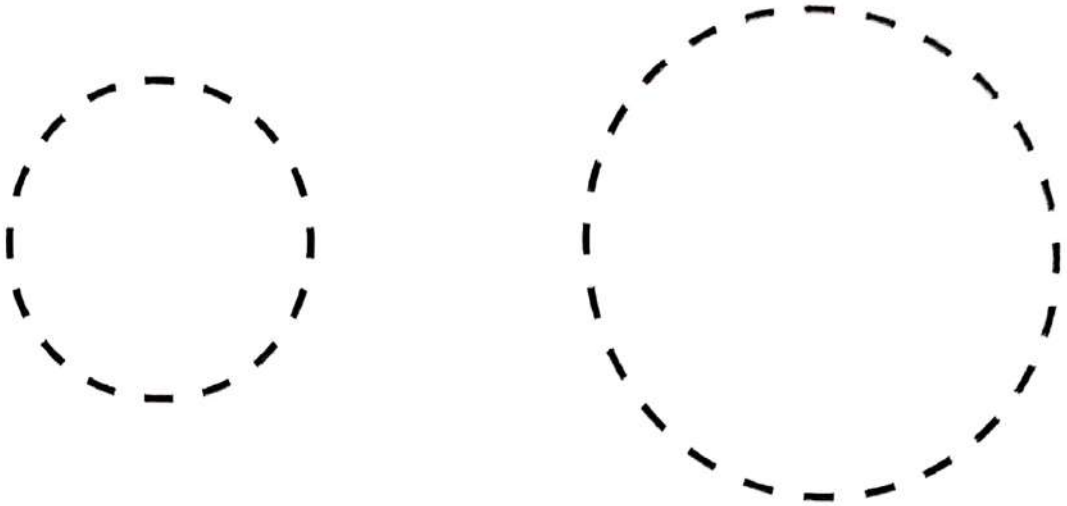

Draw a circle around the objects that look like a circle.

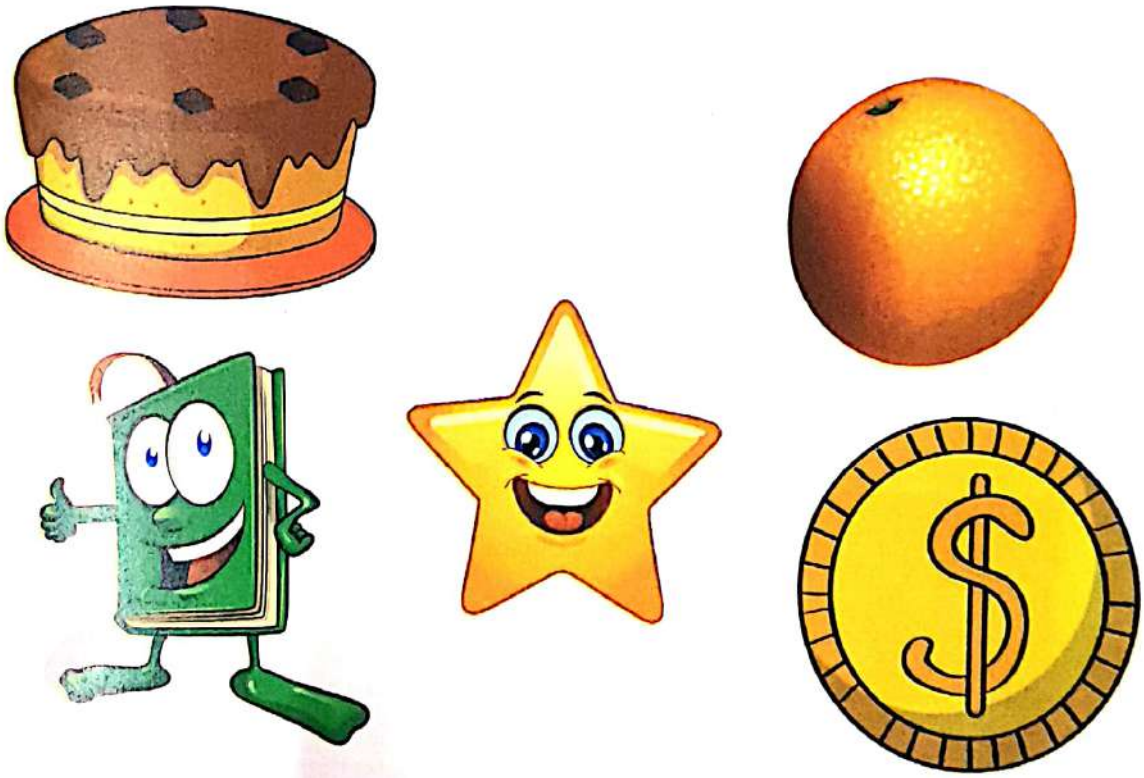

مع تمنياتى بالنجاح والتفوق
مستر وليد المصرى
معلم خبير رياضيات
م: ٠١٢٢٩٤٧٦٩٤٨

الممسوحة ضوئيا بـ CamScanner

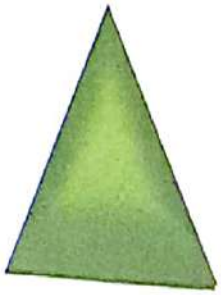

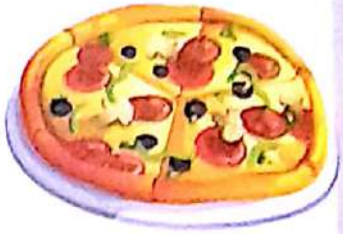

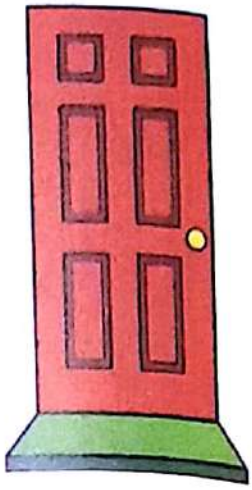

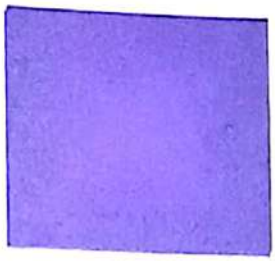

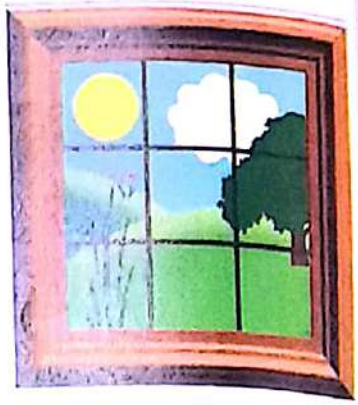

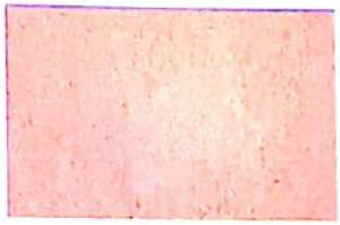

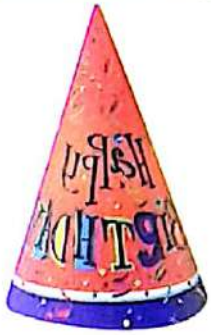

Join each shape with the correct object.

مع تمنياتي بالنجاح والتفوق
مستر وليد المصري
معلم خبير رياضيات
م. ٠١٢٢٩٤٧٦٩٤٨

الممسوحة ضوئيا بـ CamScanner

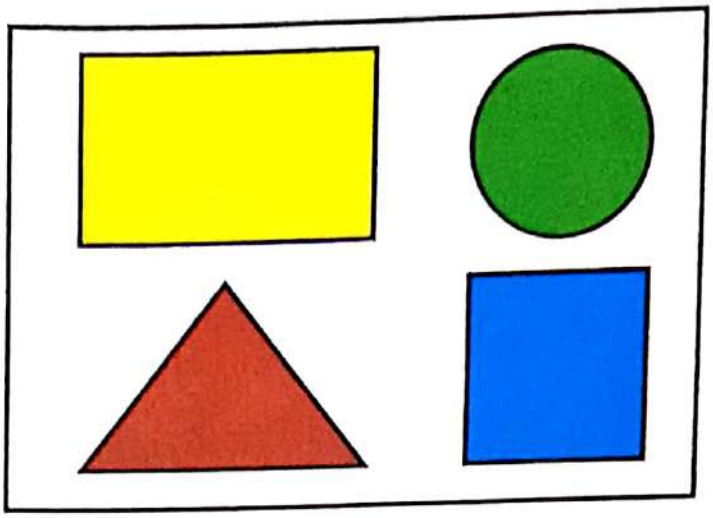

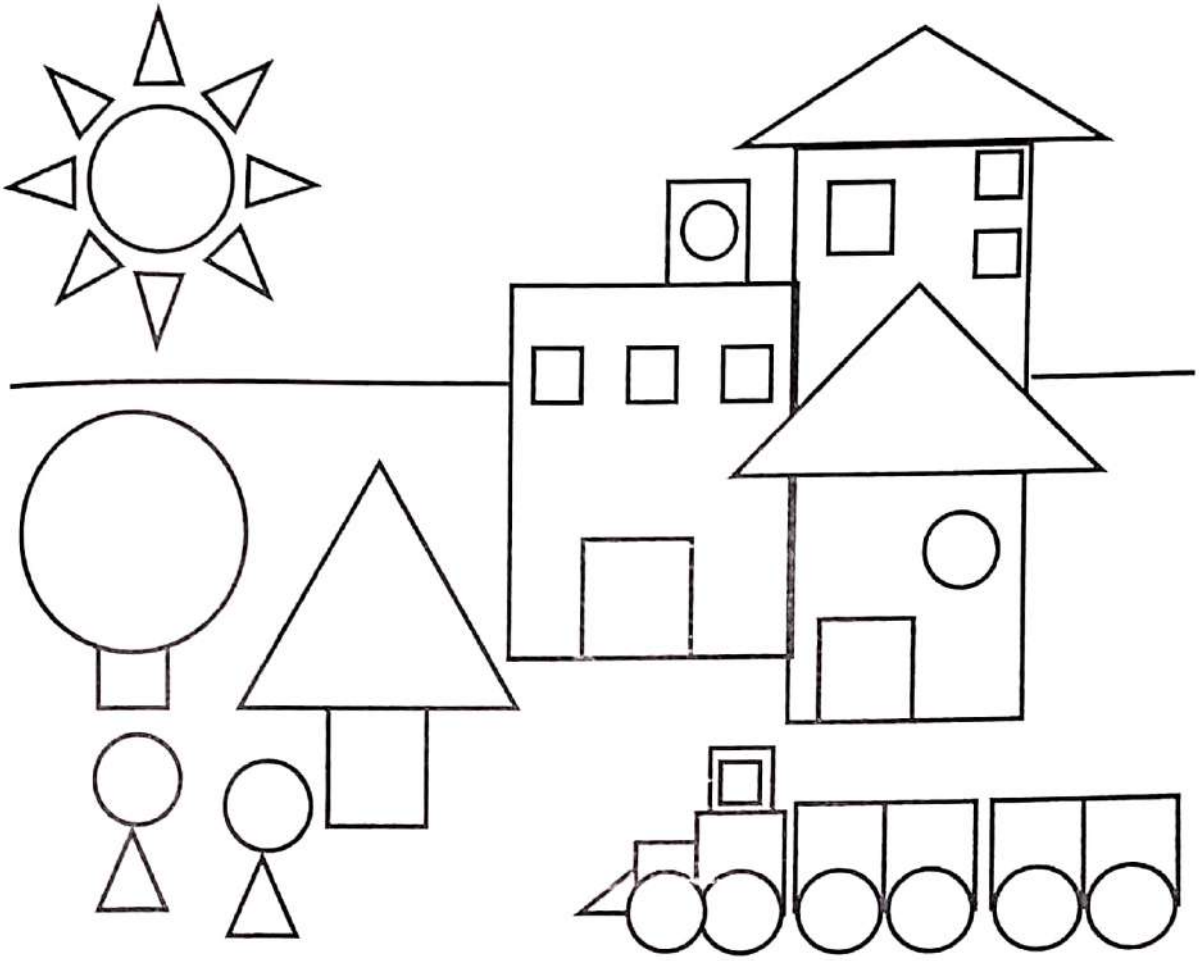

Color the following picture according to the color key .

مع تمنياتى بالنجاح والتفوق
مستر وليد المصرى
معلم خبير رياضيات
م : ٠١٢٢٩٤٧٦٩٤٨

الممسوحة ضوئيا بـ CamScanner

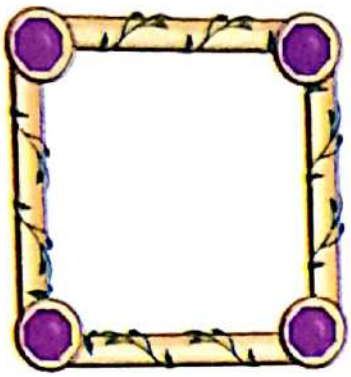

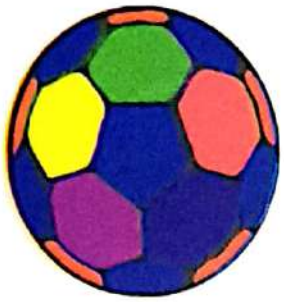

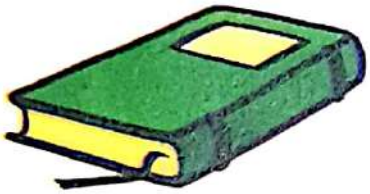

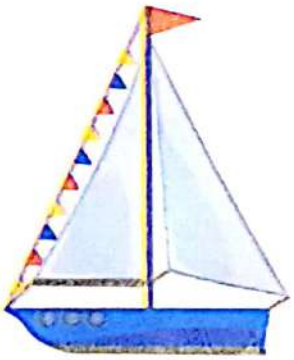

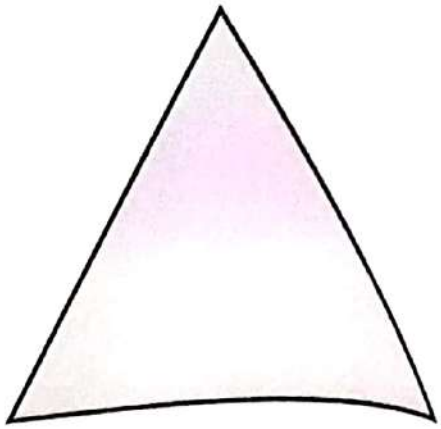

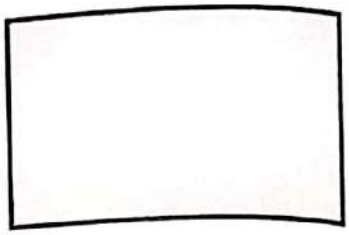

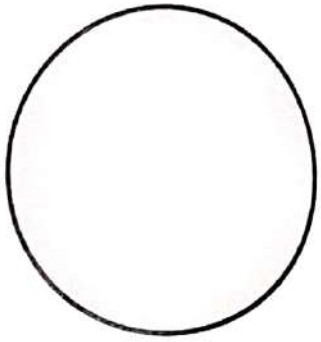

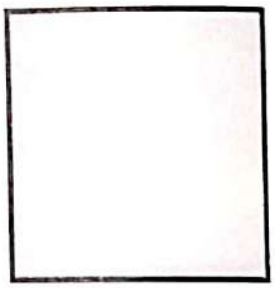

Join each shaps with the correct shadow.

مع تمنياتى بالنجاح والتفوق
مستر وليد المصرى
معلم خبير رياضيات
م: ٠١٢٢٣٩٤٧٦٩٤٨

الممسوحة ضوئيا بـ CamScanner

Chapter 2

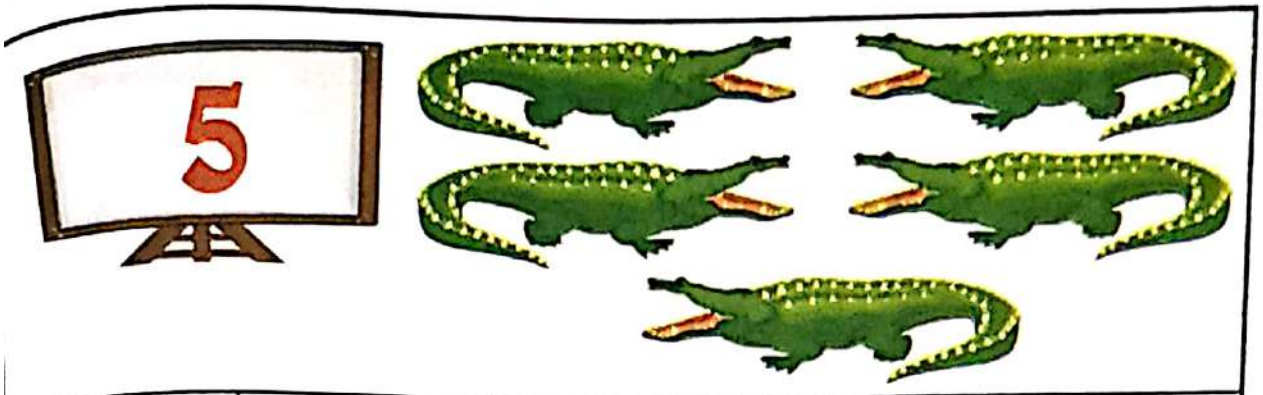

Trace and Write number 5 .

5	5	5	5	5
5	5	5	5	5
5				
5				

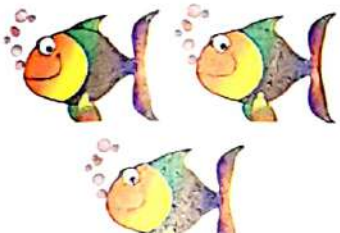

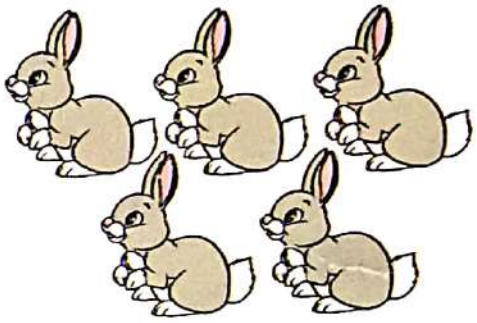

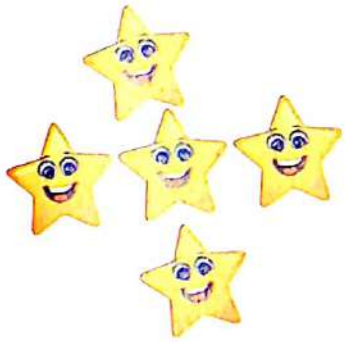

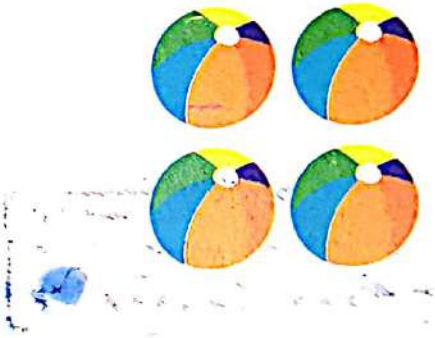

Circle the group that has 5 obiect.

مع تمنياتي بالنجاح والتفوق
مستر وليد المصري
معلم خبير رياضيات
م: ٠١٢٢٩٤٧٩٤٨

الممسوحة ضوئيا بـ CamScanner

مع تمنياتي بالنجاح والتفوق
مستر وليد الحسري
معلم خبير رياضيات
م : ٠١٢٢٦٤٧٦٩٤٨

Color 5 in each row.

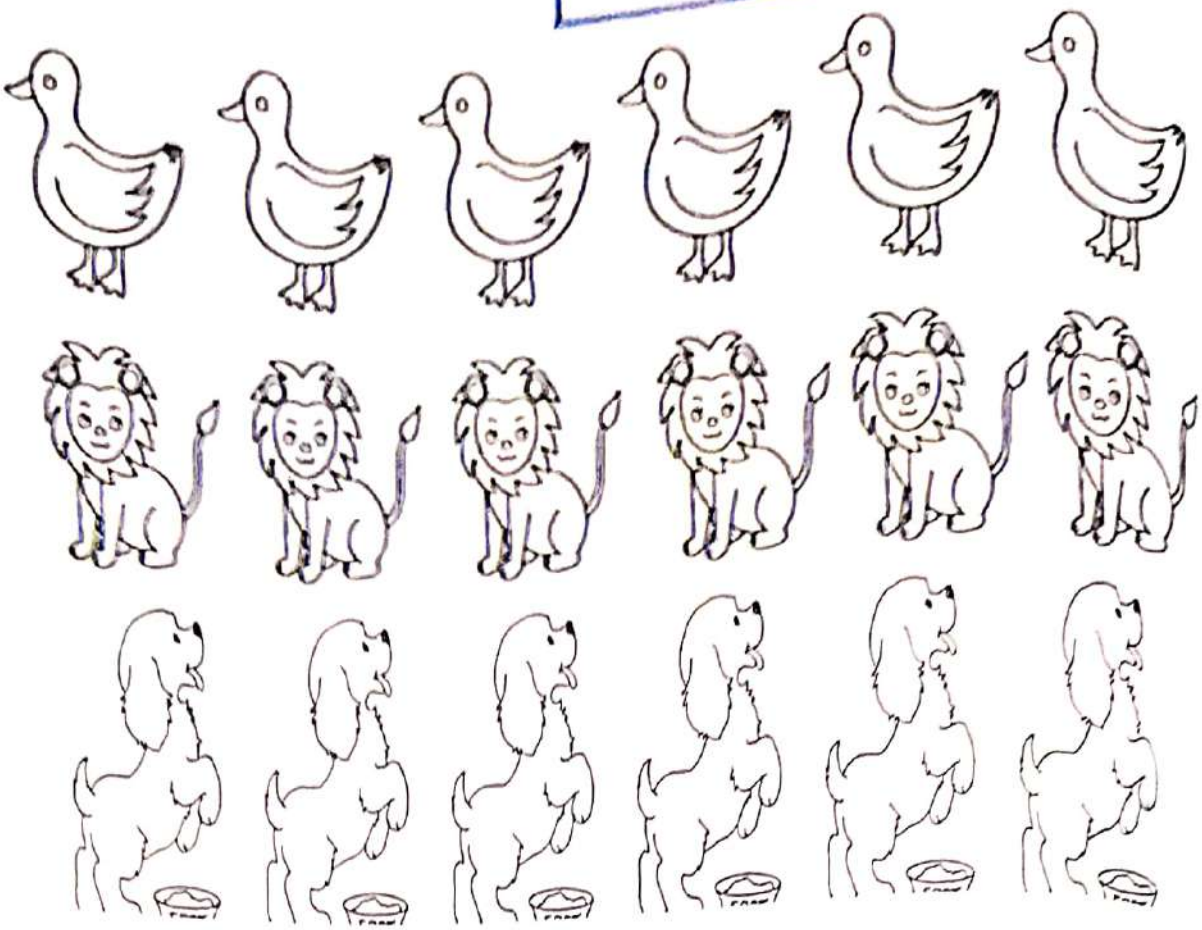

Complete the following table.

		5		
Colour	5	5	5	5
Trace	5	5	5	5
Write				

الممسوحة ضوئيا بـ CamScanner

Count and Circle the correct number .

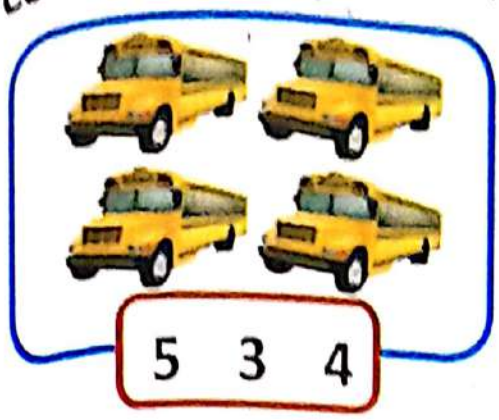

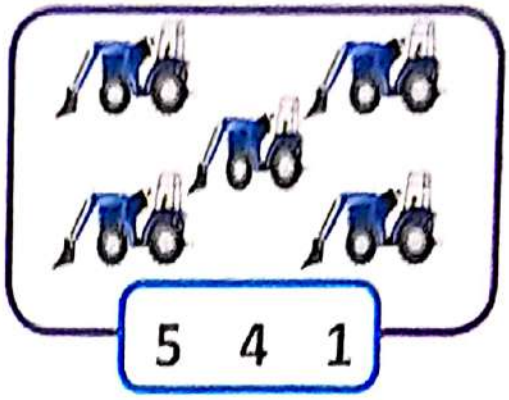

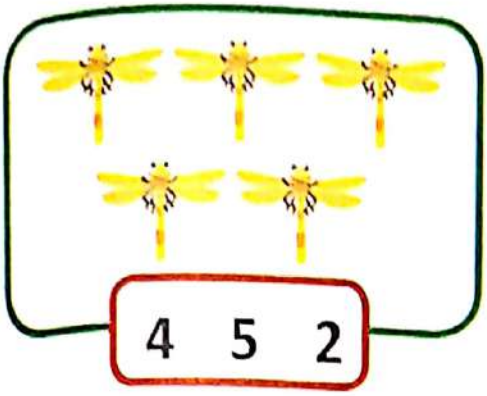

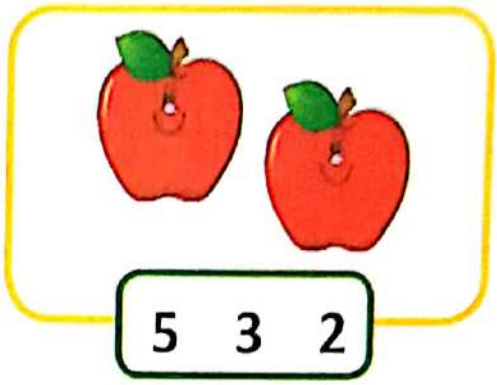

Count and Write the correct number .

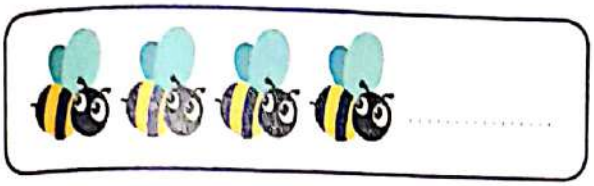

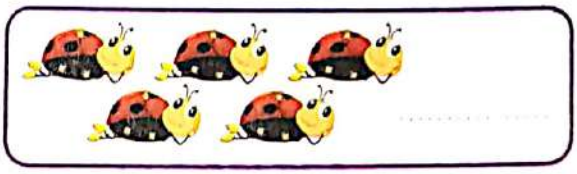

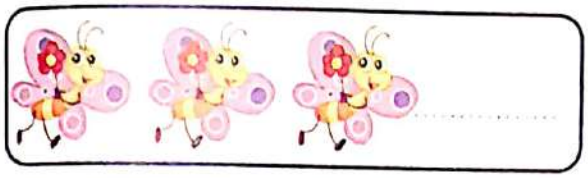

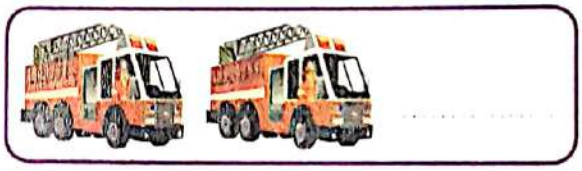

مع تمنياتى بالنجاح والتفوق
مستر وليد المصرى
معلم خبير رياضيات
م : ٠١٢٢٩٤٧٦٩٤٨

الممسوحة ضوئيا بـ CamScanner

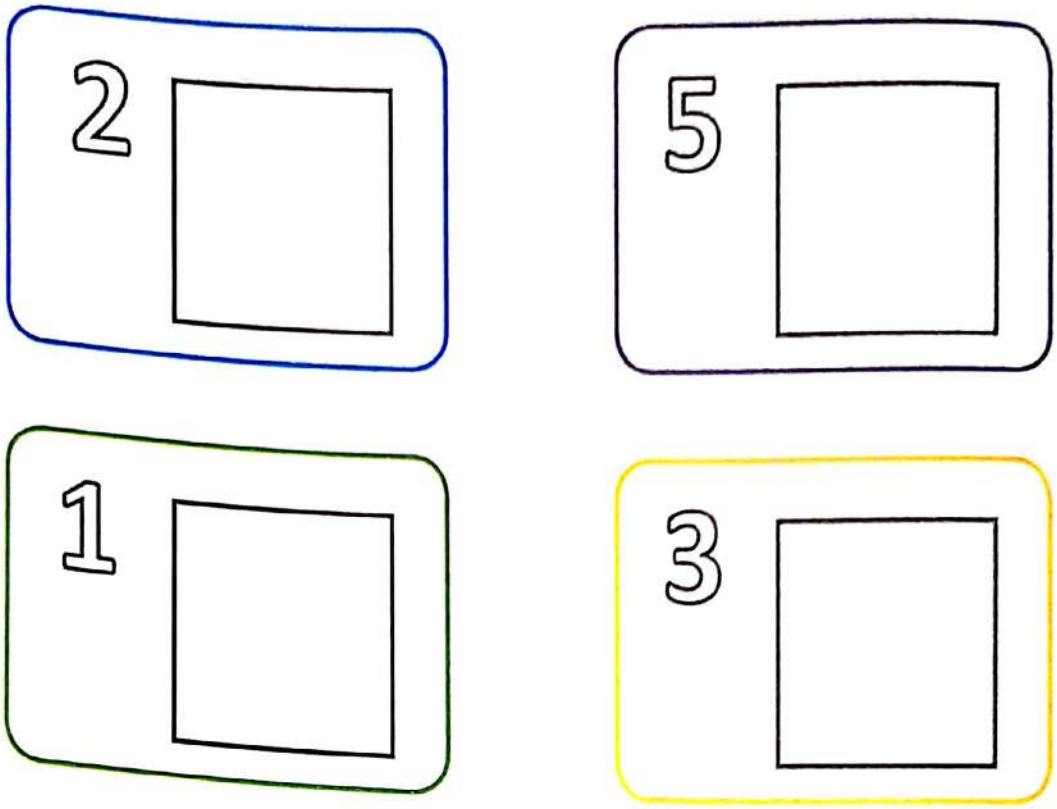

Put dots inside the small square according to the number in each box .

Write the number just before in each of the following

..... ← 2

..... ← 3

..... ← 5

..... ← 4

Write the number just after in each of the following

2 → .....

3 → .....

1 → .....

4 → .....

مع تمنياتى بالنجاح والتفوق
مستر وليد المصرى
معلم خبير رياضيات
م: ٠١٢٢٩٤٧٦٩٤٨

الممسوحة ضوئيا بـ CamScanner

Trace and Write number 6 .

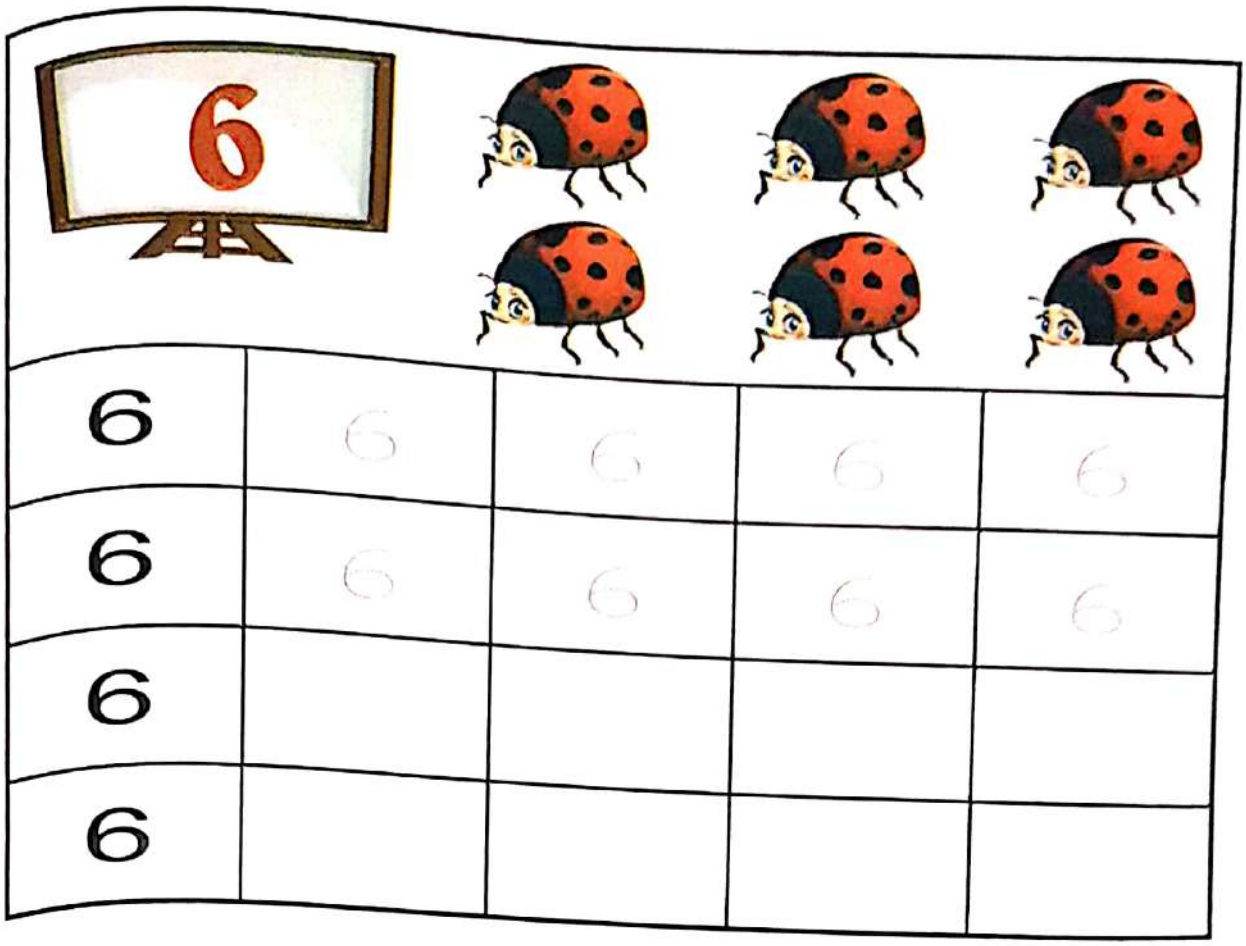

Circle the group that has 6 obiect.

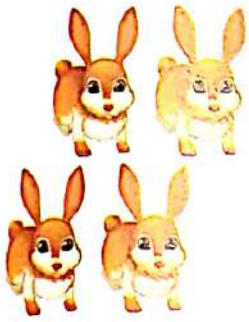

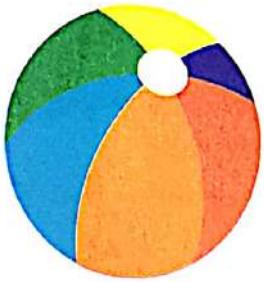

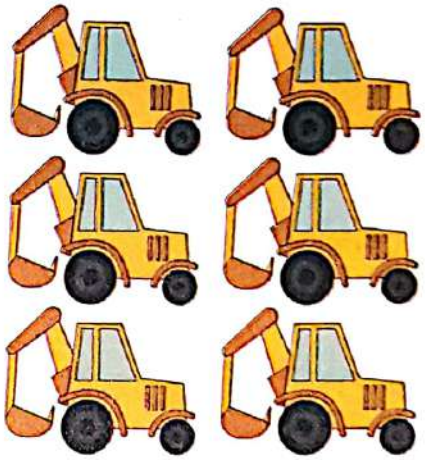

مع تمنياتى بالنجاح والتفوق
مستر وليد المصرى
معلم خبير رياضيات
م: ٠١٢٢٩٤٧٦٩٤٨

الممسوحة ضوئيا بـ CamScanner

Color 6 in each row.

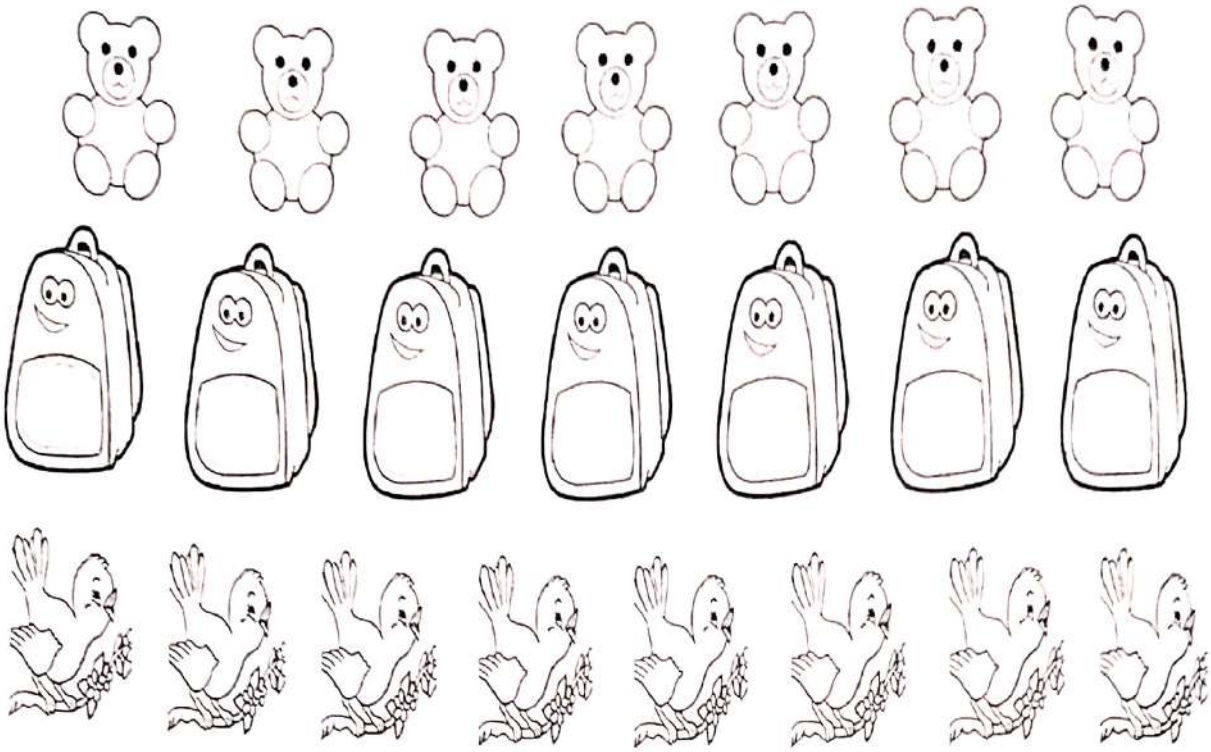

Complete the following table.

		6		
Colour	6	6	6	6
Trace	6	6	6	6
Write				

مع تمنياتي بالنجاح والتفوق
مستر وليد المصري
معلم خبير رياضيات
م: ٠١٢٢٩٤٧٩٩٤٨

الممسوحة ضوئيا بـ CamScanner

Count and Circle the correct number .

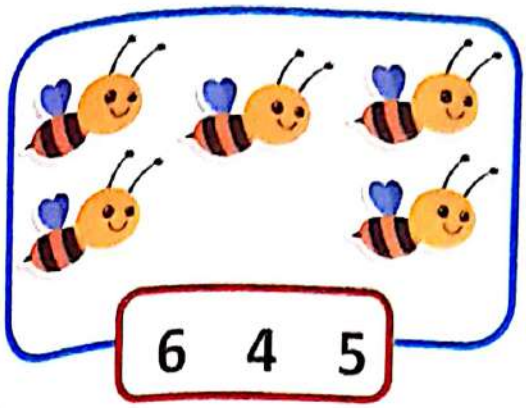

6 4 5

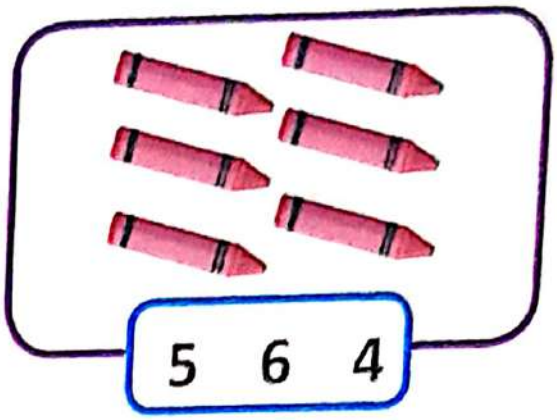

5 6 4

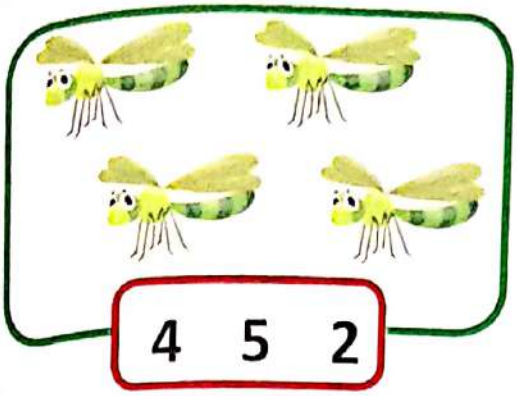

4 5 2

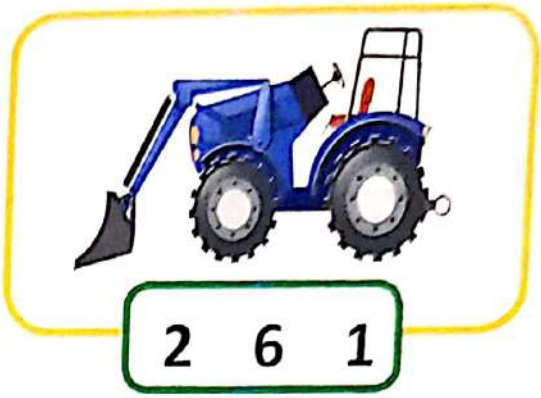

2 6 1

Count and Write the correct number .

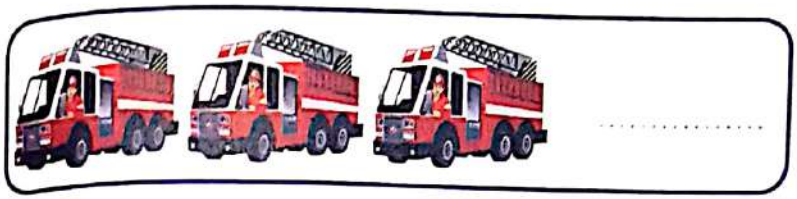

.....

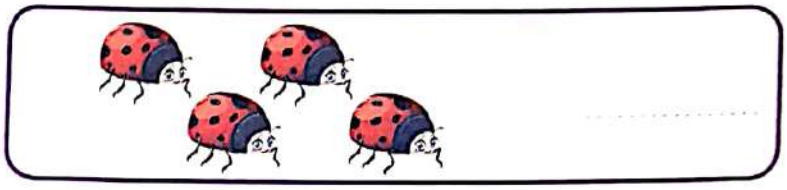

.....

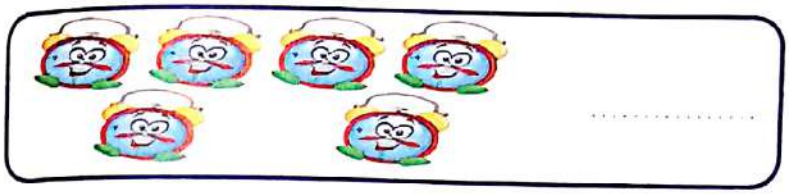

.....

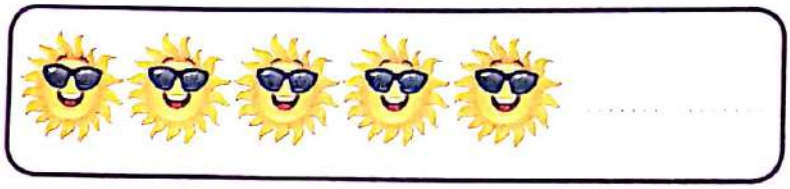

.....

مع تمنياتى بالنجاح والتفوق
مستر وليد المصرى
معلم خبير رياضيات
م: ٠١٢٢٩٤٧٦٩٤٨

الممسوحة ضوئيا بـ CamScanner

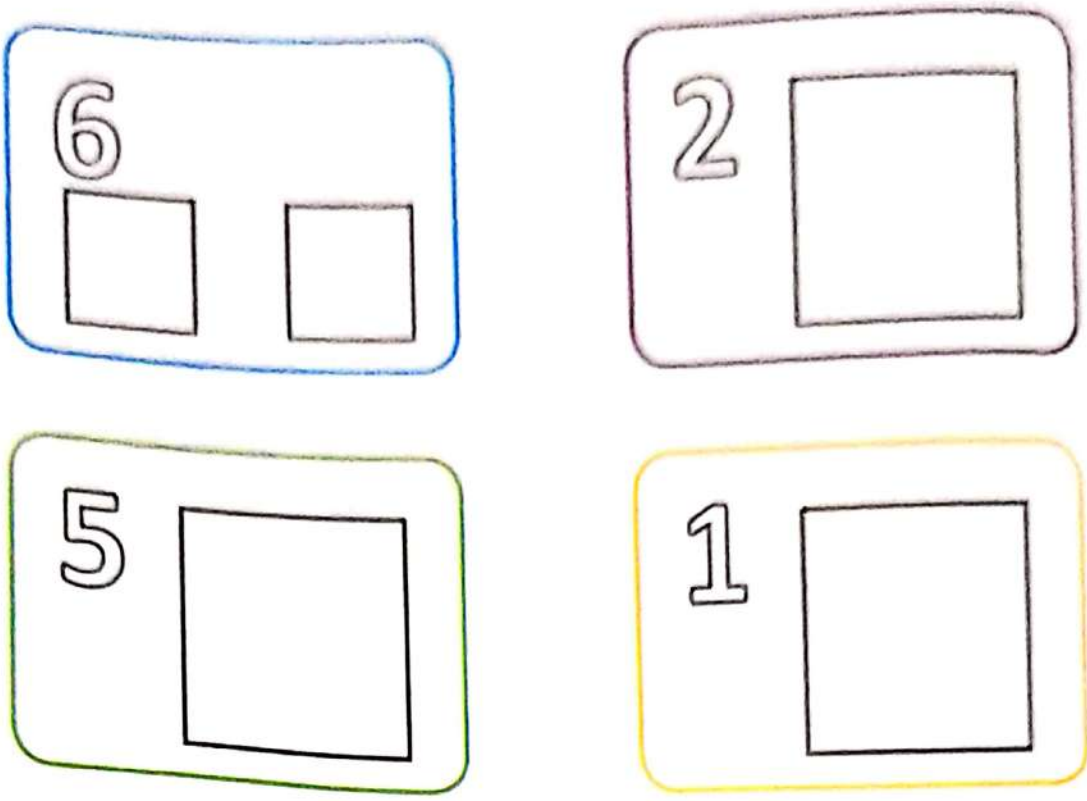

Put dots inside the small square according to the number in each box but make sure that each small square holds maximum 5 dots .

Write the number just before in each of the following

..... ← 4

..... ← 2

← 6

← 5

Write the number just after in each of the following

5 → .....

3 → .....

4 →

2 →

مع تمنياتي بالنجاح والتفوق
مستر وليد المصرى
معلم خبير رياضيات
م : ٠١٢٢٩٤٧٦٩٤٨

الممسوحة ضوئيا بـ CamScanner

Trace and Write number 7 .

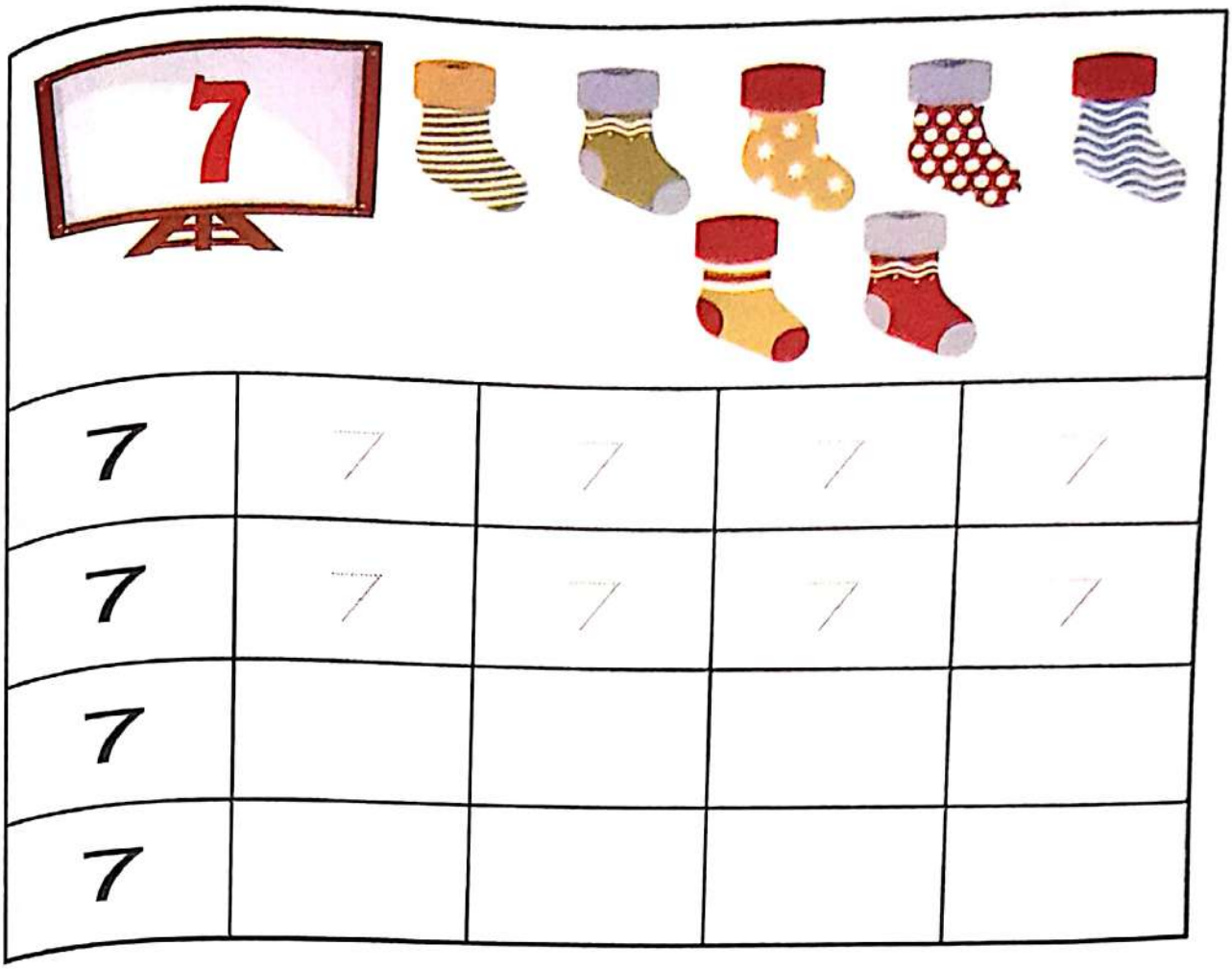

Circle the group that has 7 obiect.

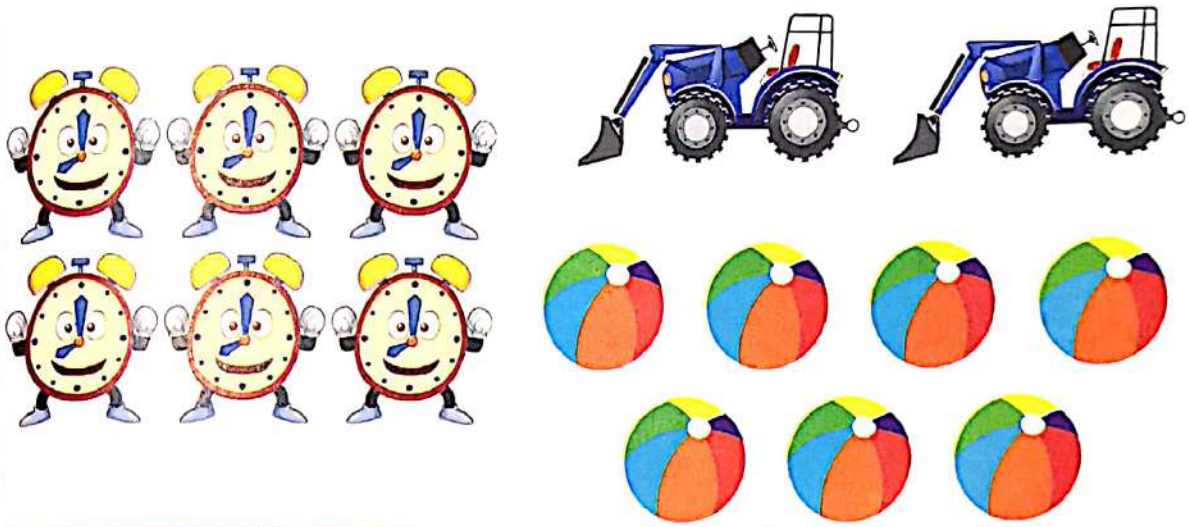

مع تمنياتي بالنجاح والتفوق
مستر وليد المصرى
معلم خبير رياضيات
م: ٠١٢٢٩٤٧٦٩٤٨

الممسوحة ضوئيا بـ CamScanner

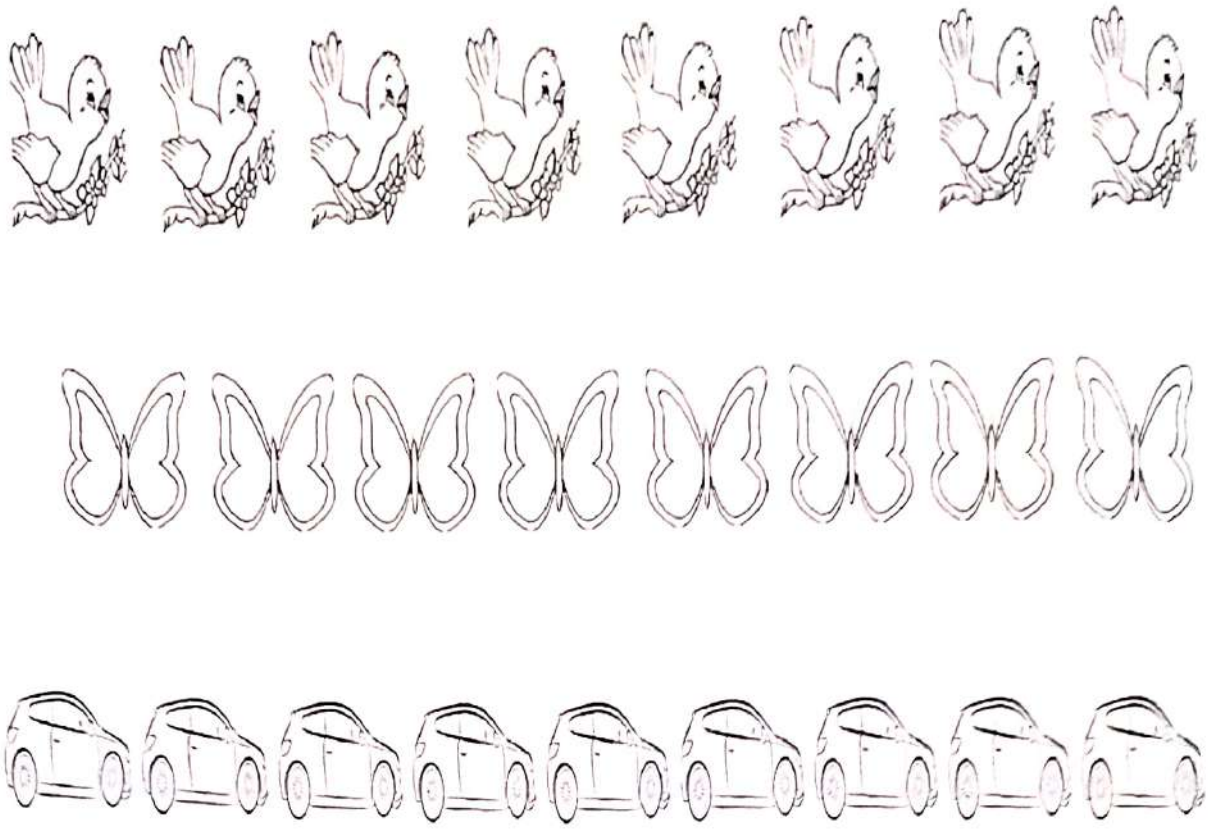

Color 7 in each row.

Complete the following table.

		7		
Colour	7	7	7	7
Trace	7	7	7	7
Write				

مع تمنياتي بالنجاح والتفوق
مستر وليد المصري
معلم خبير رياضيات
م: ٠١٢٢٩٤٧٦٩٤٨

الممسوحة ضوئيا بـ CamScanner

مع تمنياتى بالنجاح والتفوق
مستر وليد المصرى
معه خير رياضيات
م : ٠١٢٢٩٤٧٦٩٤٨

Count and Circle the correct number .

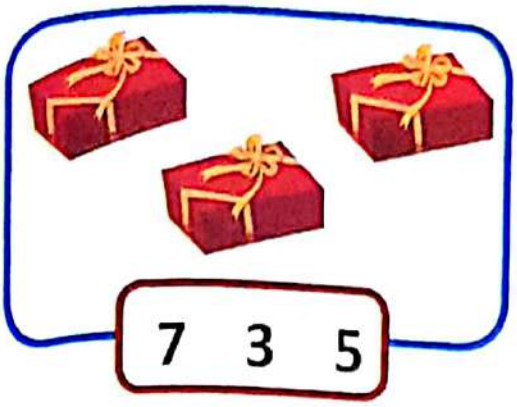

7 3 5

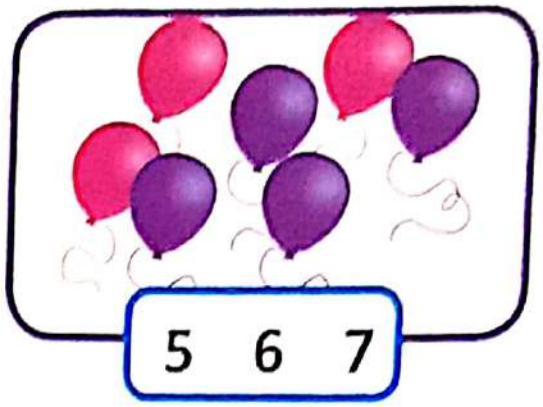

5 6 7

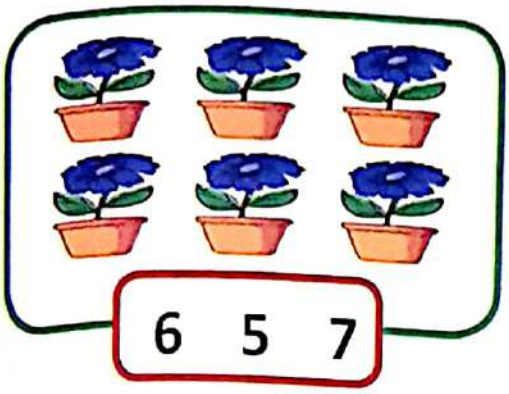

6 5 7

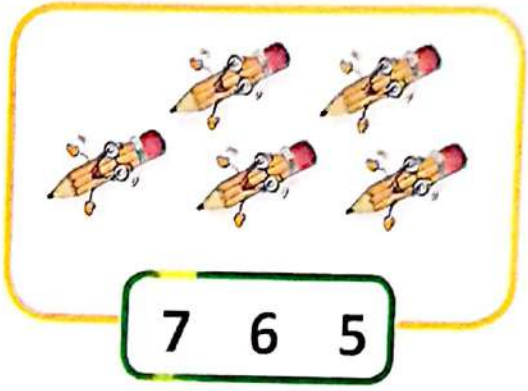

7 6 5

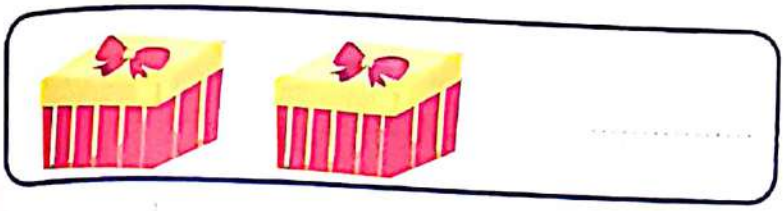

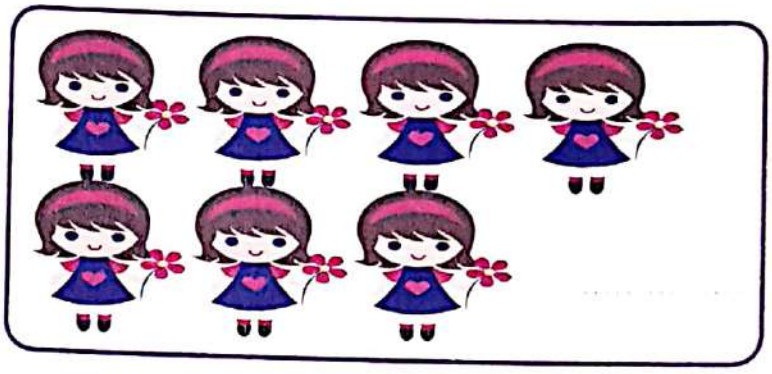

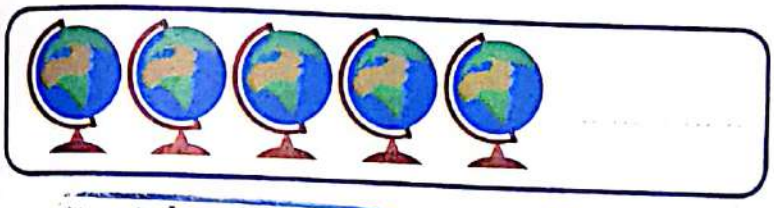

Count and Write the correct number .

مع تمنياتى بالنجاح والت
مستر وليد المصر
معه خير رياضيات
م : ٠١٢٢٩٤٧٦٩٤٨

الممسوحة ضوئيا بـ CamScanner

Put dots inside the small square according to the number in each box but make sure that each small square holds maximum 5 dots .

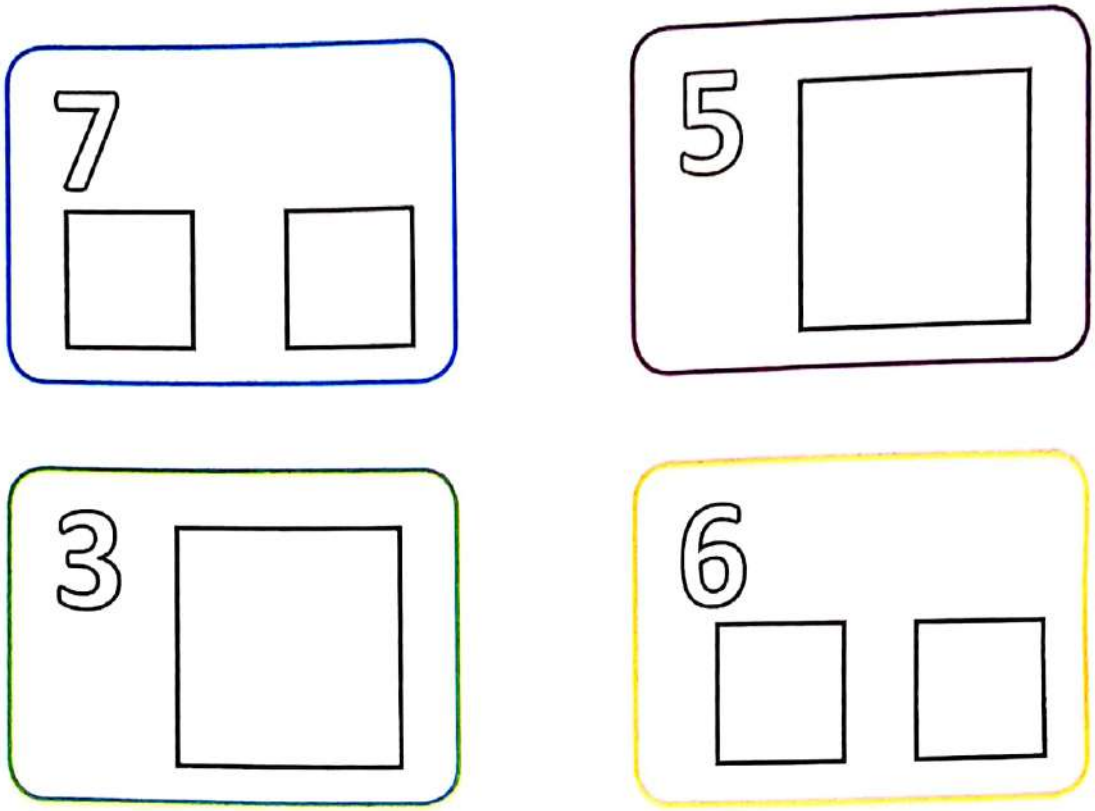

Put dots inside each stick . Each stick holds maximum 5 circles .

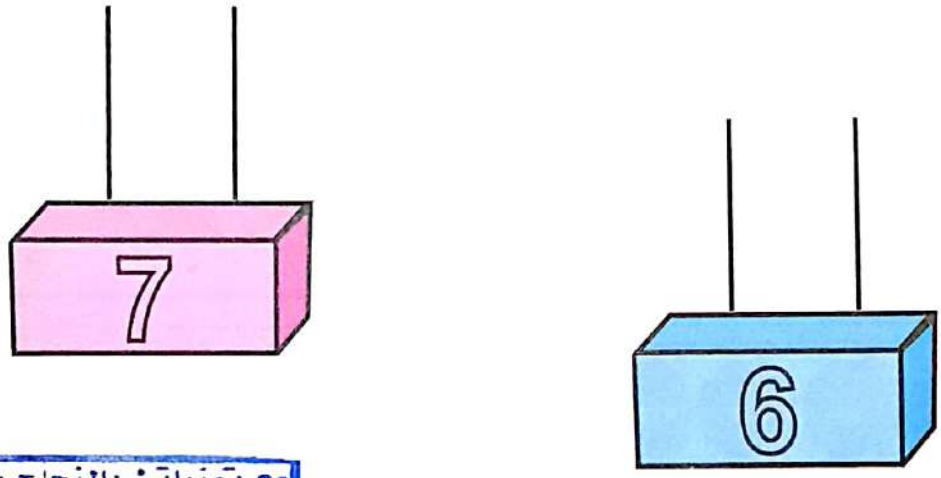

مع تمنياتى بالنجاح والتفوق
مستر وليد المصرى
معلم خبير رياضيات
م : ٠١٢٢٩٤٧٦٩٤٨

الممسوحة ضوئيا بـ CamScanner

Write the number just before in each of the following

3 ⇦ 7 ⇦

6 ⇦ 2 ⇦

Write the number just after in each of the following

6 ⇨ 1 ⇨

4 ⇨ 5 ⇨

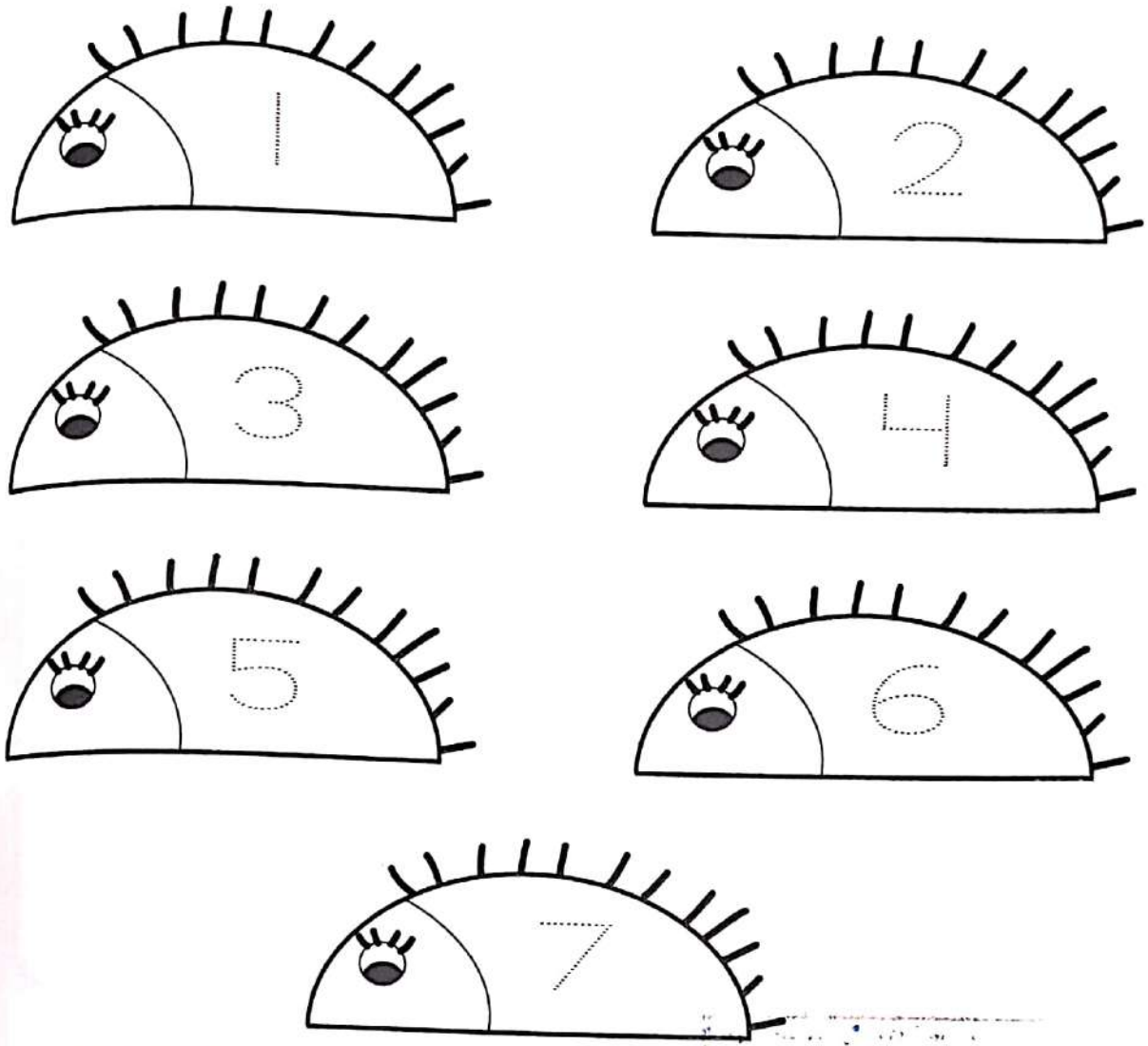

Trace each number and color.

مع تمنياتى بالنجاح والتفوق
مستر وليد المصرى
معلم خبير رياضيات
م : ٠١٢٢٩٤٧٦٩٤٨

الممسوحة ضوئيا بـ CamScanner

Circle the tallest.

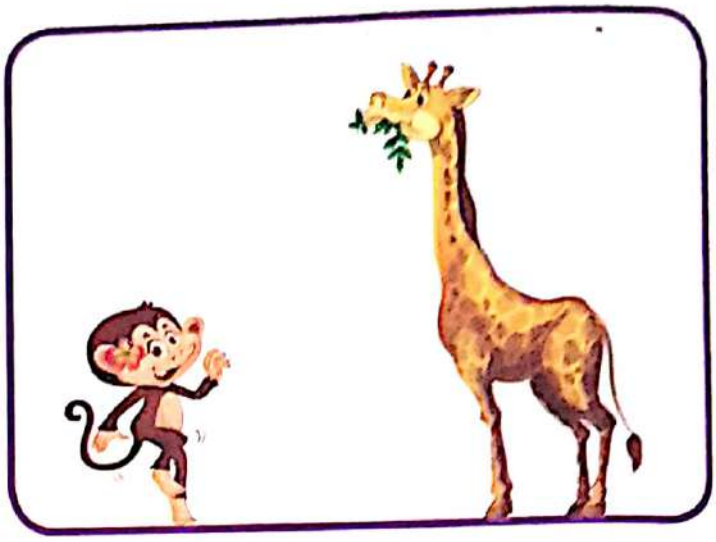

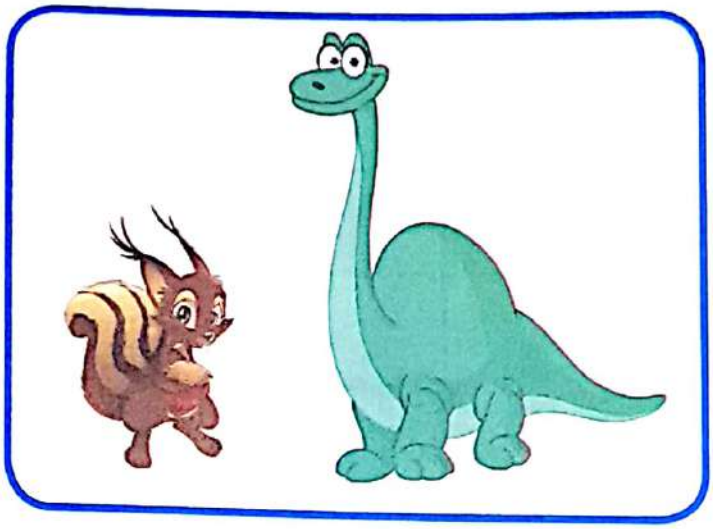

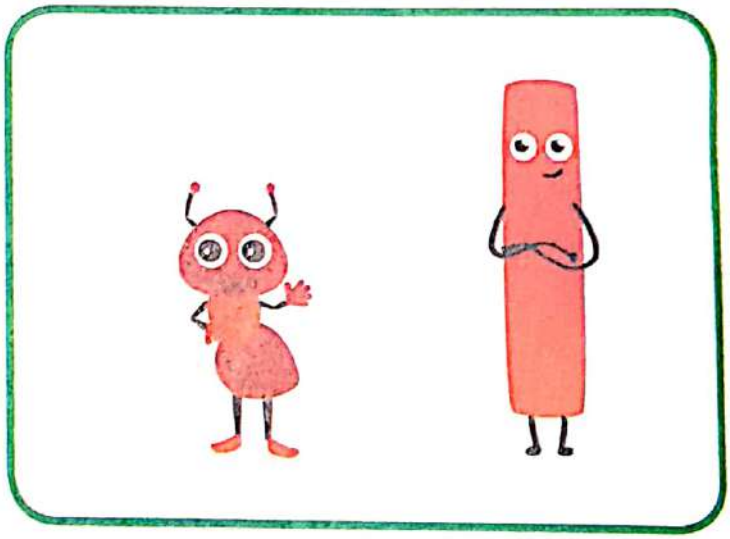

مع تمنياتى بالنجاح والتفوق
مستر وليد المصرى
معلم خبير رياضيات
م: ٠١٢٢٩٤٧٦٩٤٨

الممسوحة ضوئيا بـ CamScanner

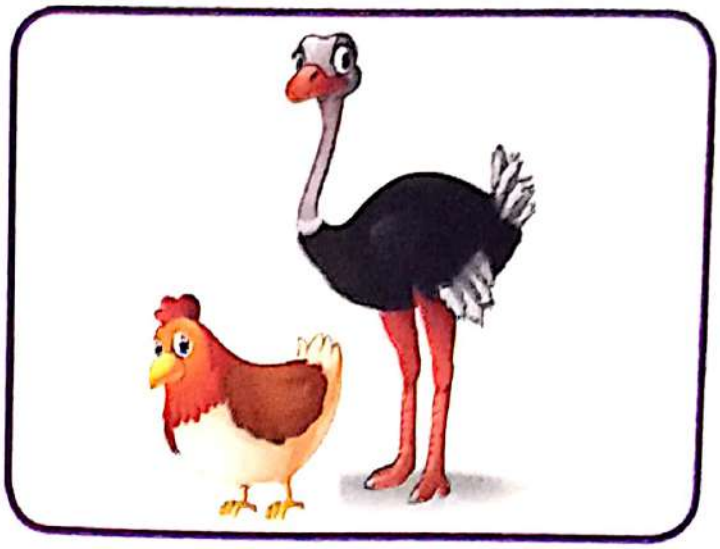

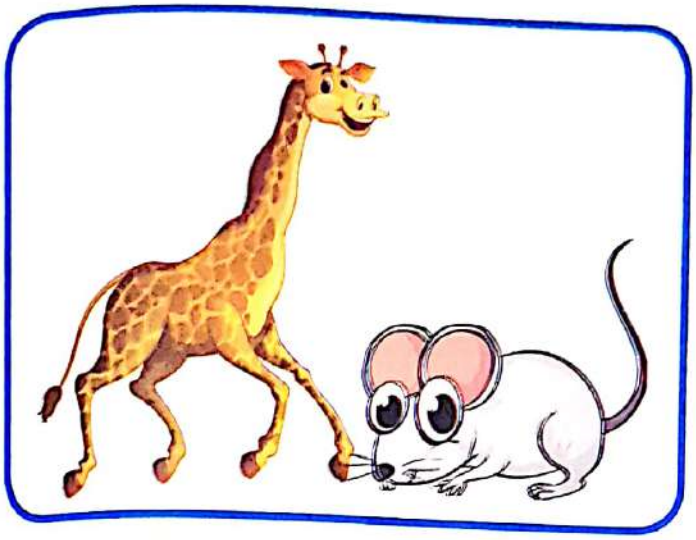

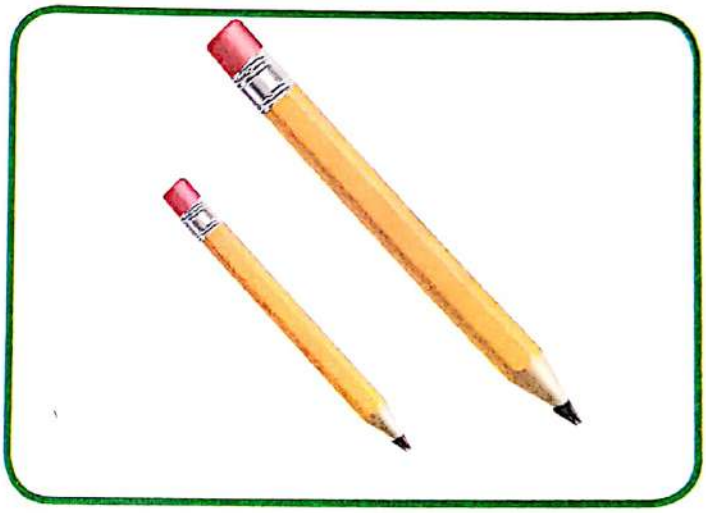

put (✓) beside the shortest.

مع تمنياتى بالنجاح والتفوق
مستر وليد المصرى
معلم خبير رياضيات
م: ٠١٢٢٩٤٧٦٩٤٨

الممسوحة ضوئيا بـ CamScanner

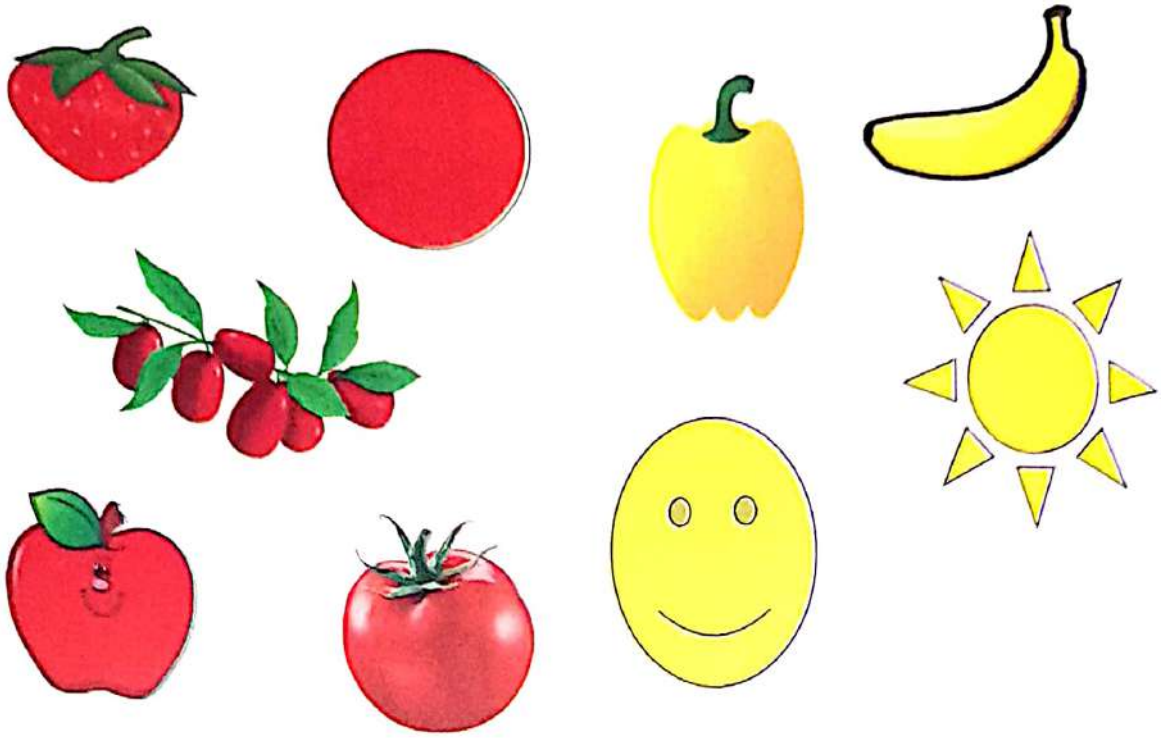

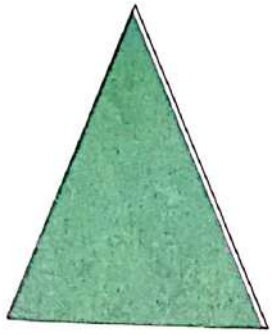

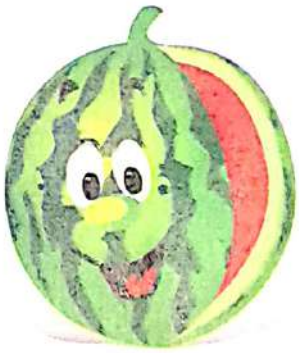

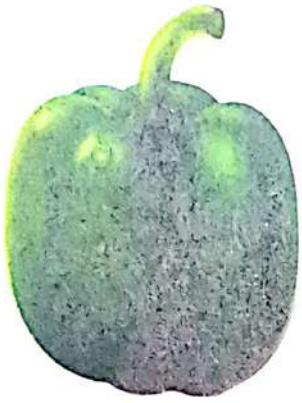

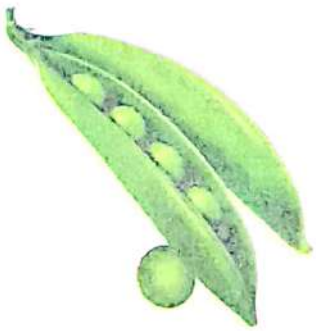

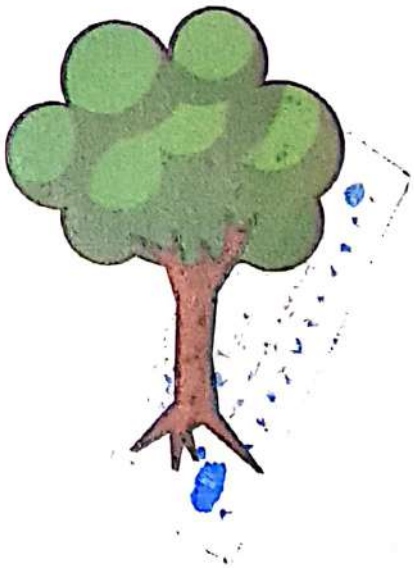

Form groups according to the color.

مع تمنياتي بالنجاح والتفوق
مستر وليد الصبري
معلم خبير رياضيات
م: ٠١٧٢٩٤٧٦٩٤٨

الممسوحة ضوئيا بـ CamScanner

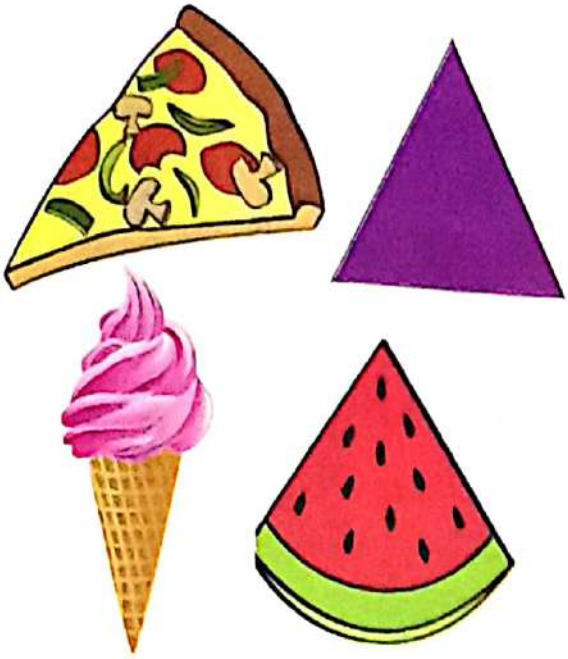

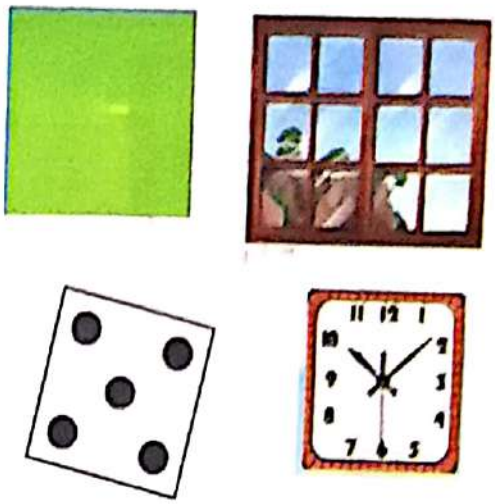

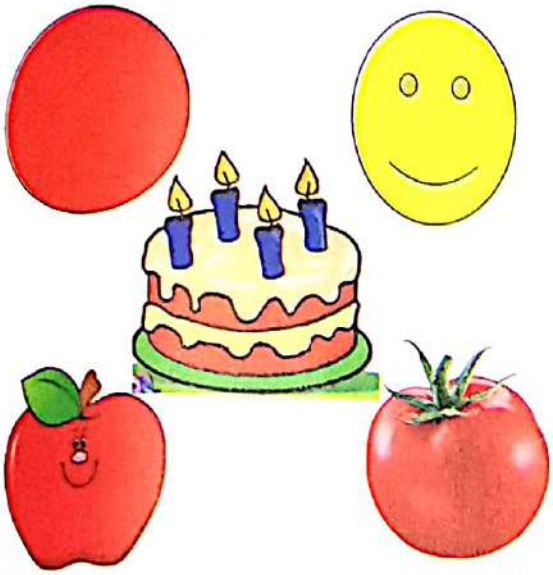

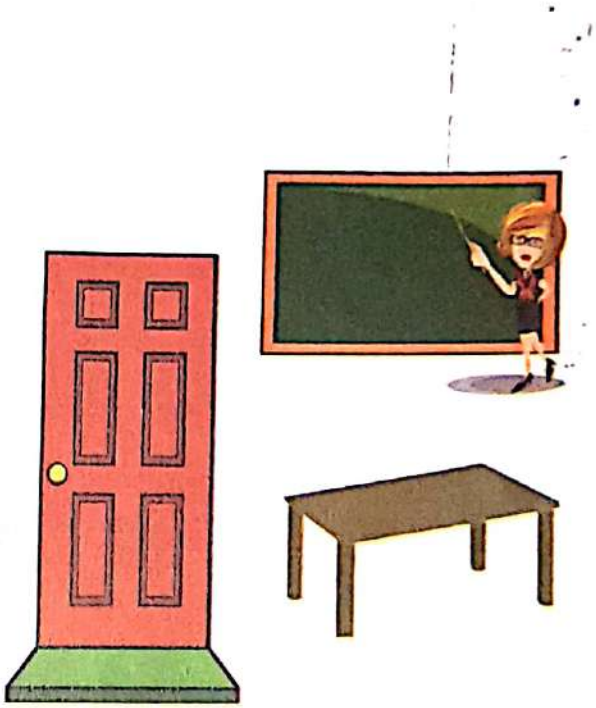

Form groups according to the shape.

مستودع وليد الطيان للقرطاسية والتغليف
م. التجاري بالجملة والمفرق
٠٩٣٢٩٤٧٦٩٤٨

الممسوحة ضوئيا بـ CamScanner

Chapter 3

Trace and Write number 8 .

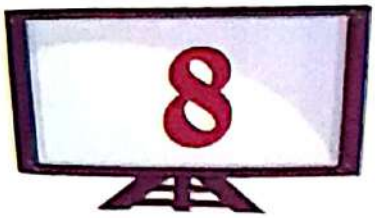

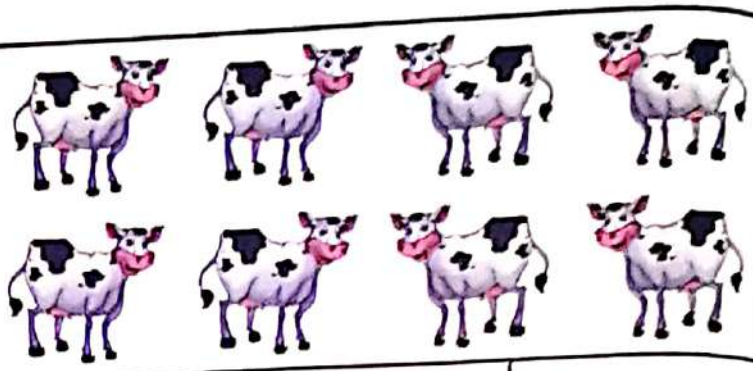

8	8	8	8	8
8	8	8	8	8
8				
8				

Circle the group that has 8 obiect.

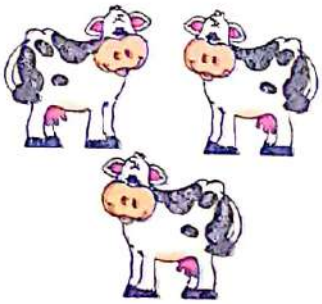

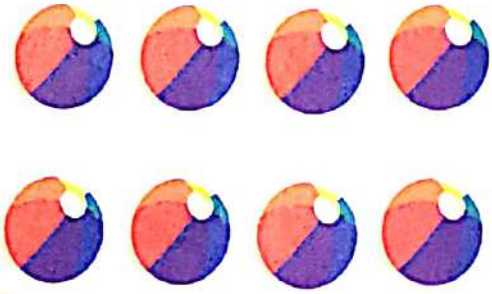

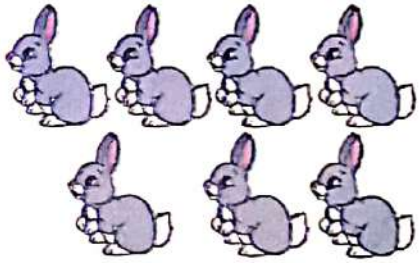

مع تمنياتي بالنجاح والتفوق
مستر وليد المصري
معلم خبير رياضيات
م: ٠١٢٢٩٤٧٦٩٤٨

الممسوحة ضوئيا بـ CamScanner

Color 8 in each row.

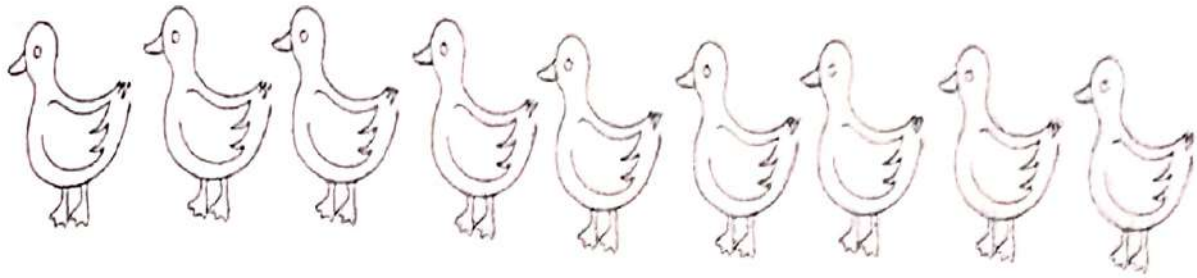

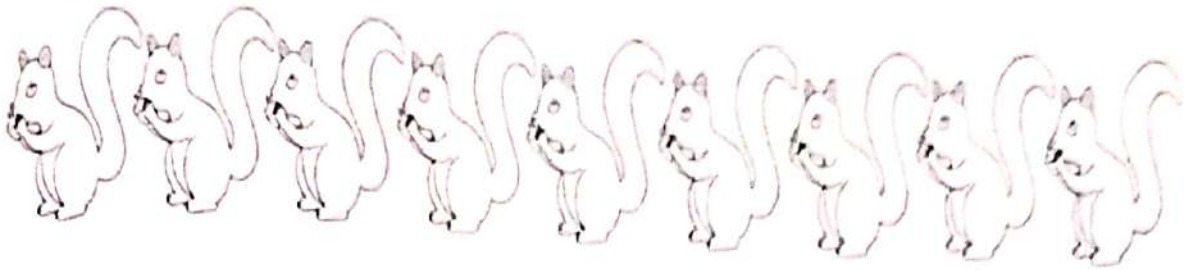

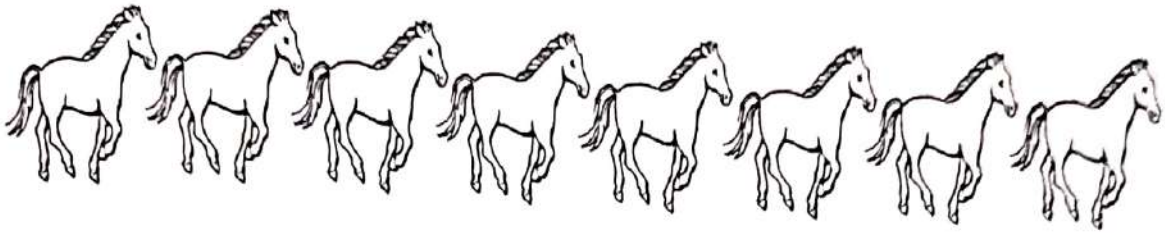

Complete the following table.

		8		
Colour	8	8	8	8
Trace	8	8	8	8
Write				

مع تمنياتى بالنجاح والتفوق
مستر وليد المصرى
معلم خبير رياضيات
م: ٠١٢٢٩٤٧٦٩٤٨

مع تمنياتى بالنجاح والتفوق
مستر وليد المصرى
معلم خبير رياضيات
م: ٠١٢٢٩٤٧٦٩٤٨

الممسوحة ضوئيا بـ CamScanner

Count and Circle the correct number .

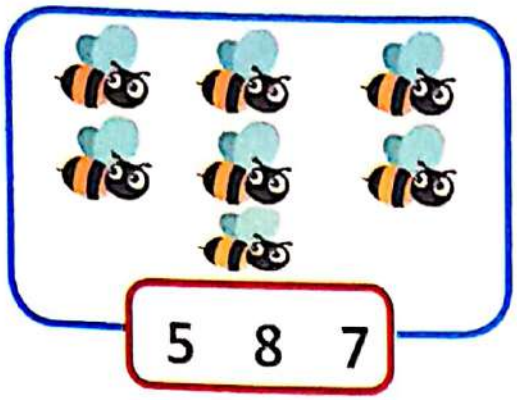

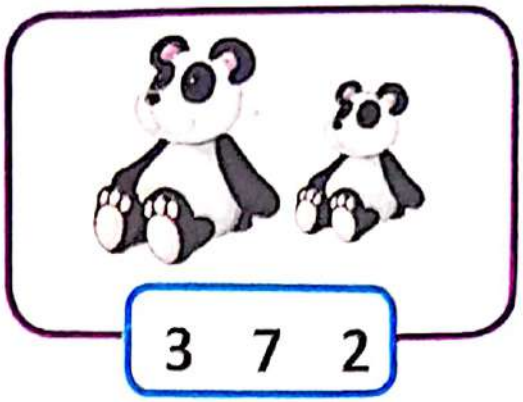

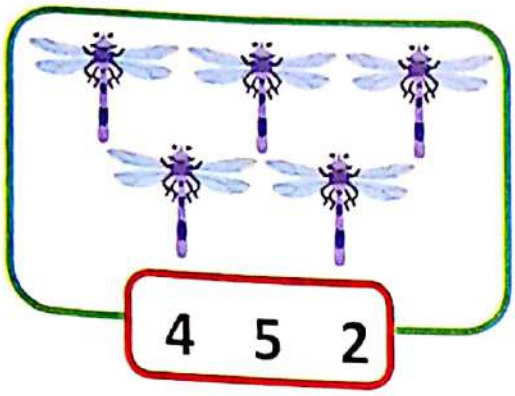

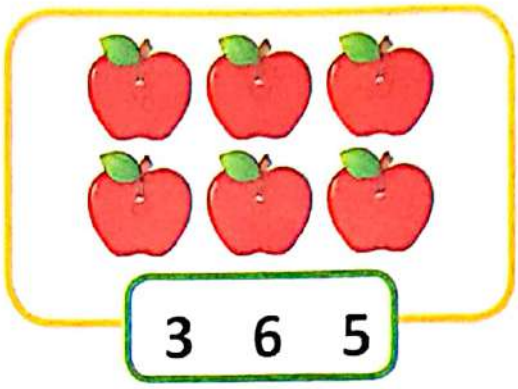

Count and Write the correct number .

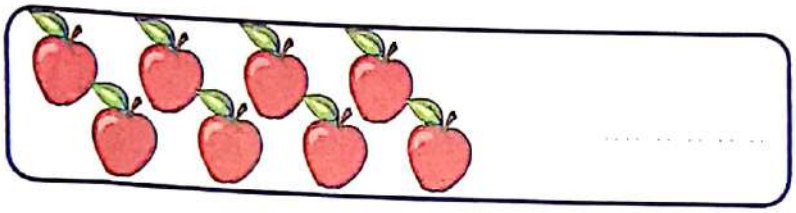

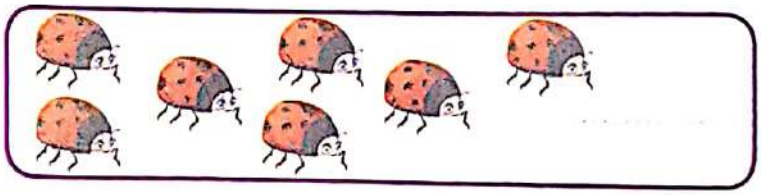

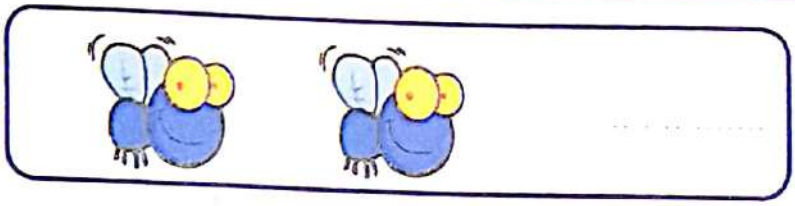

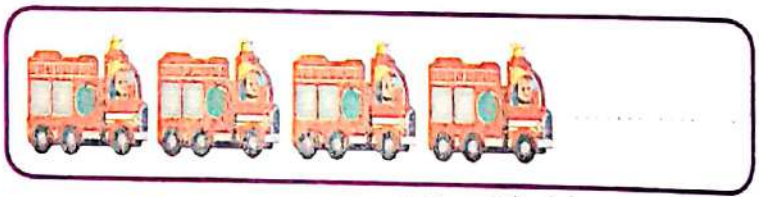

مع تمنياتي بالنجاح والتفوق
مستر وليد المصري
معلم خبير رياضيات
م : ٠١٢٢٩٤٧٦٩٤٨

الممسوحة ضوئيا بـ CamScanner

put dots inside the small square according to the number in each box but make sure that each small square holds maximum 5 dots .

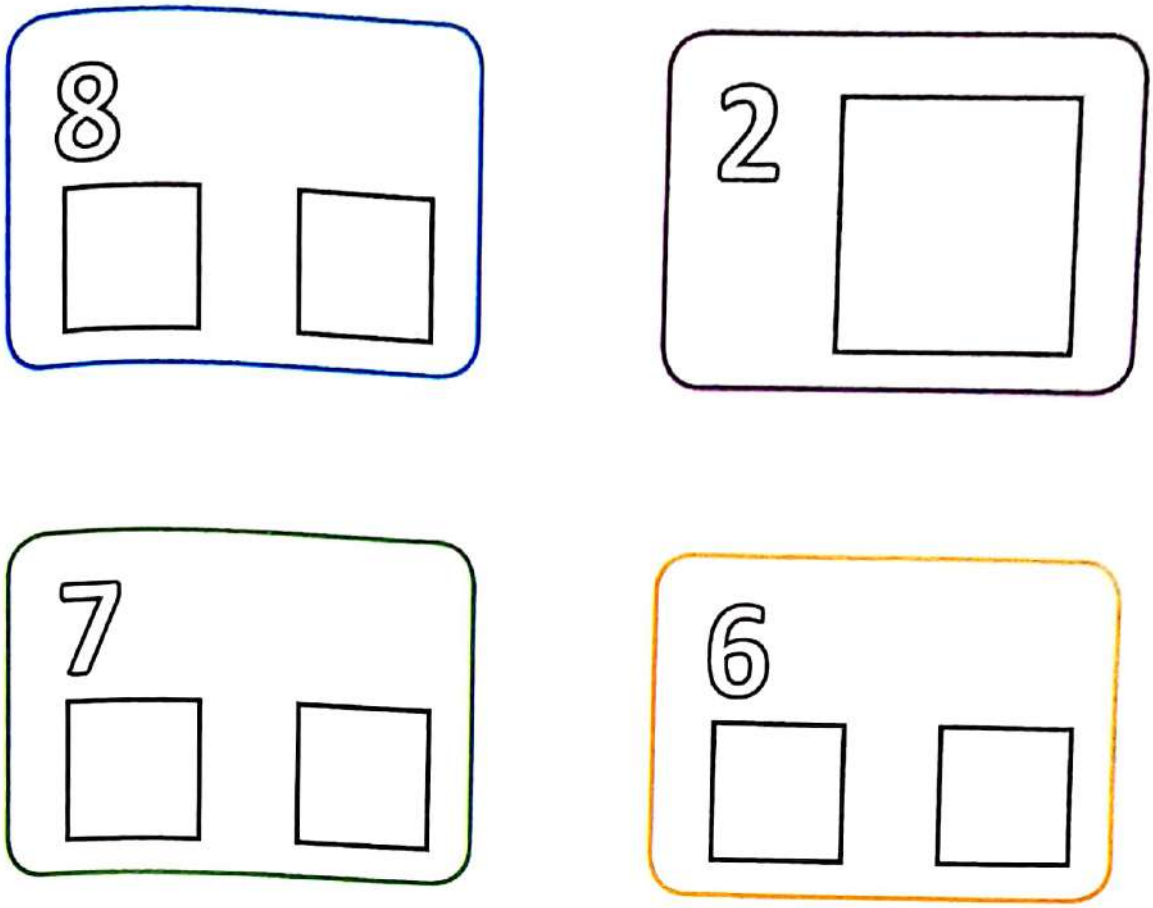

Fill in the tens frame with the correct number of dots . As shown in the example .

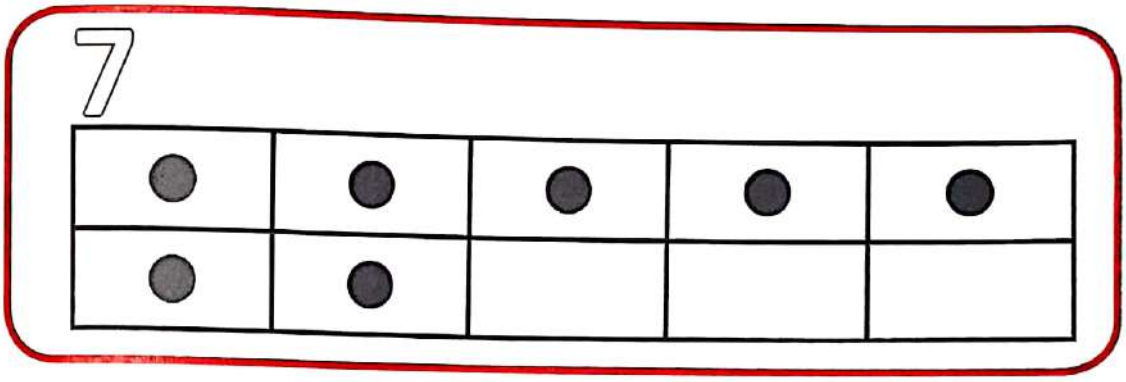

مع تمنياتى بالنجاح والتفوق
مستر وليد المصرى
معلم خبير رياضيات
م: ٠١٢٢٩٤٧٦٩٤٨

الممسوحة ضوئيا بـ CamScanner

8

Write the number just before in each of the following

← 7

← 4

← 2

← 8

Write the number just after in each of the following

6 → .....

1 → .....

7 → .....

3 → .....

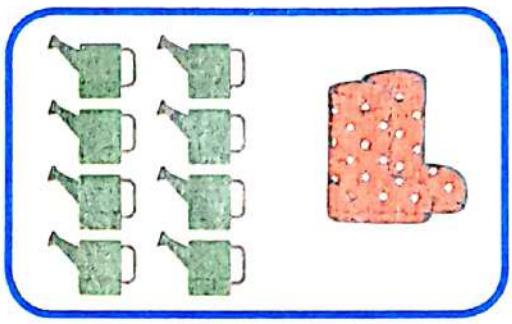

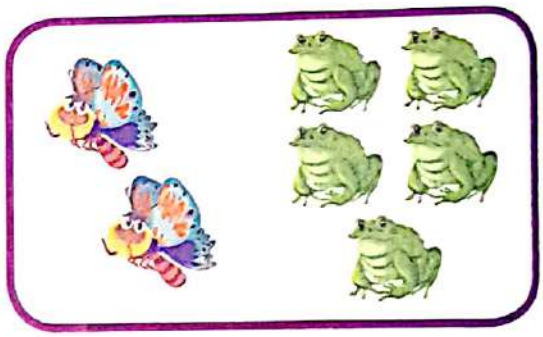

Circle thr smaller group in each of the following.

مع تمنياتي بالنجاح والتفوق
مستر وليد المصري
معلم خبير رياضيات
م: ٠١٢٢٩٤٧٦٩٤٨

الممسوحة ضوئيا بـ CamScanner

Trace and Write number 9 .

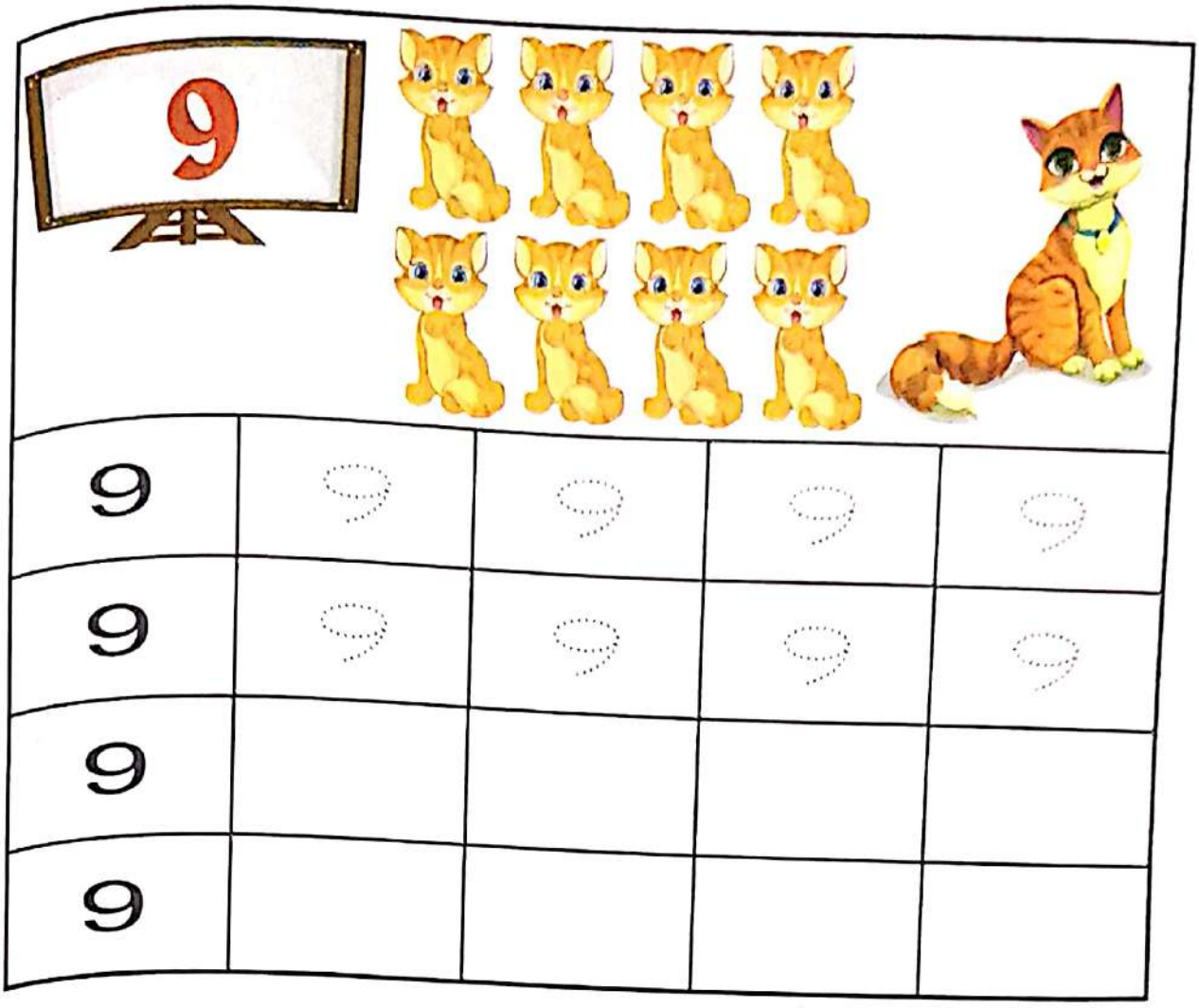

Circle the group that has 9 obiect.

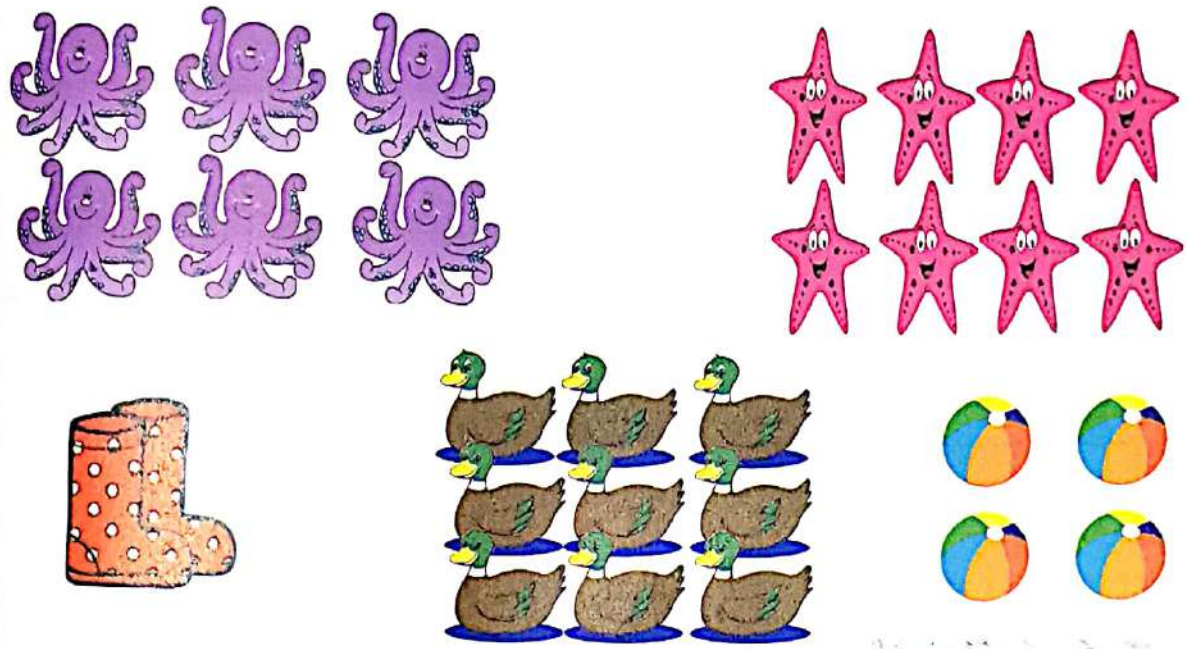

مع تمنياتى بالنجاح والتفوق
مستر وليد المصرى
معلم خبير رياضيات
م : ٠١٢٢٩٤٧٦٩٤٨

الممسوحة ضوئيا بـ CamScanner

Color 9 in each row.

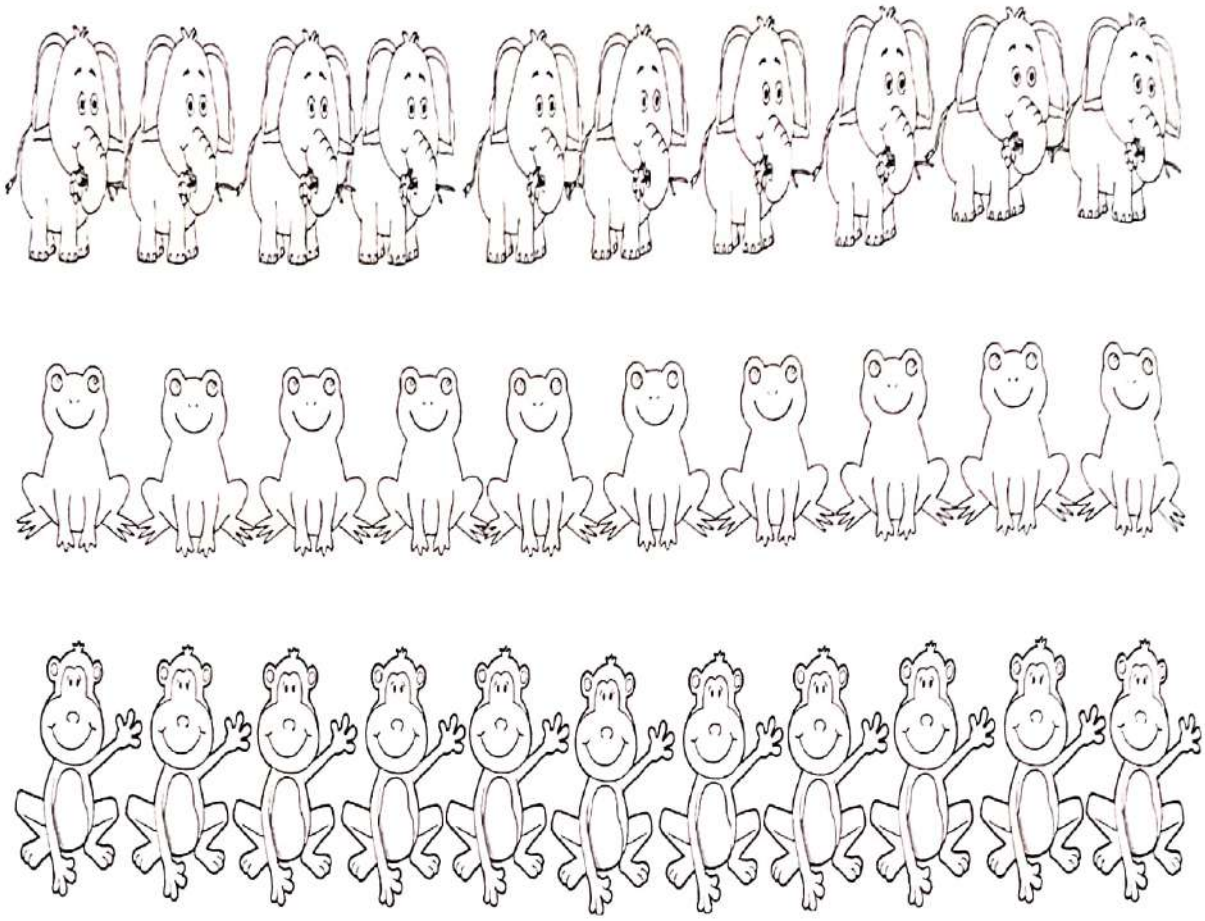

Complete the following table.

		9		
Colour	9	9	9	9
Trace	9	9	9	9
Write				

مع تمنياتى بالنجاح والتفوق
مستر وليد المصرى
معلم خبير رياضيات
م : ٠١٢٢٩٤٧٦٩٤٨

الممسوحة ضوئيا بـ CamScanner

Count and Circle the correct number .

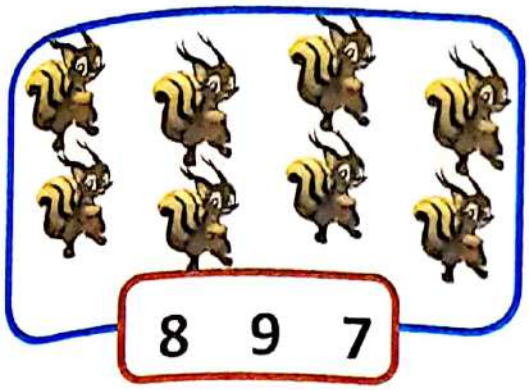

8 9 7

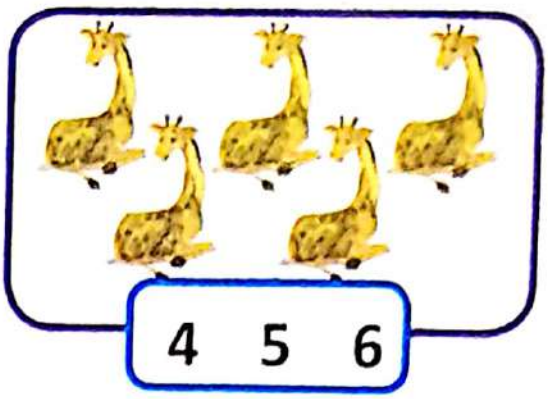

4 5 6

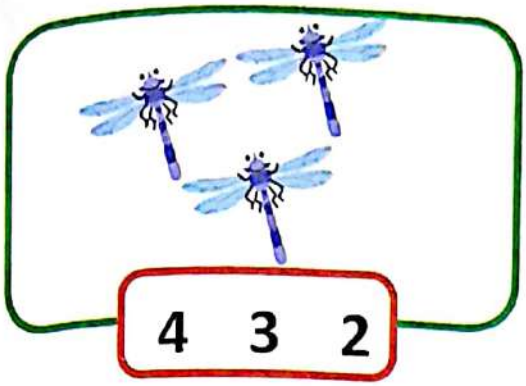

4 3 2

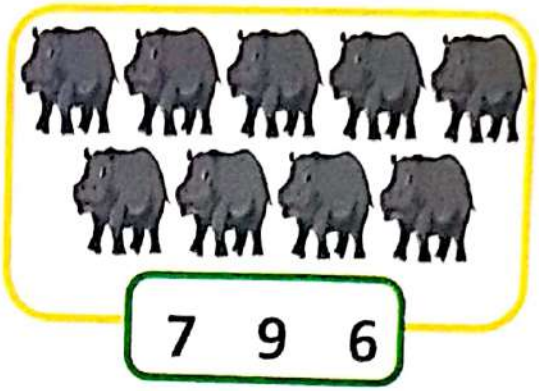

7 9 6

Count and Write the correct number .

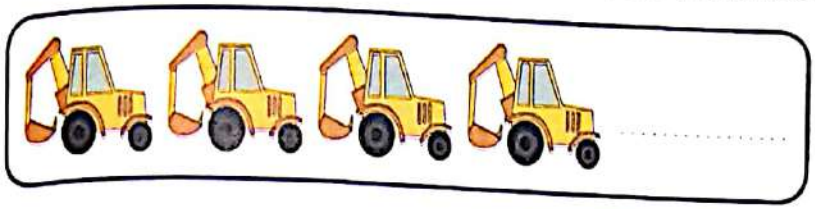

.....

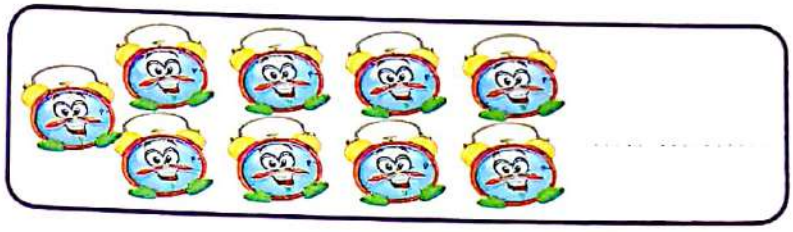

.....

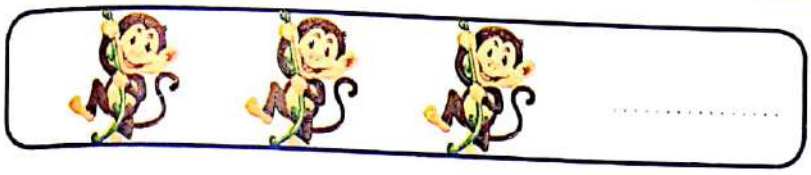

.....

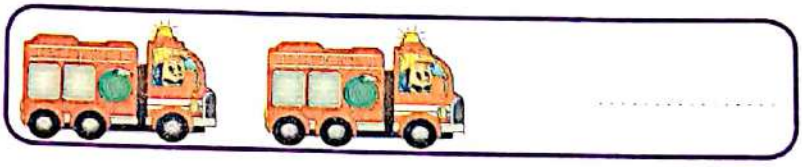

.....

مع تمنياتى بالنجاح والتفوق
مستر وليد المصرى
معلم خبير رياضيات
م: ٠١٢٢٩٤٧٦٩٤٨

الممسوحة ضوئيا بـ CamScanner

Put dots inside the small square according to the number in each box but make sure that each small square holds maximum 5 dots .

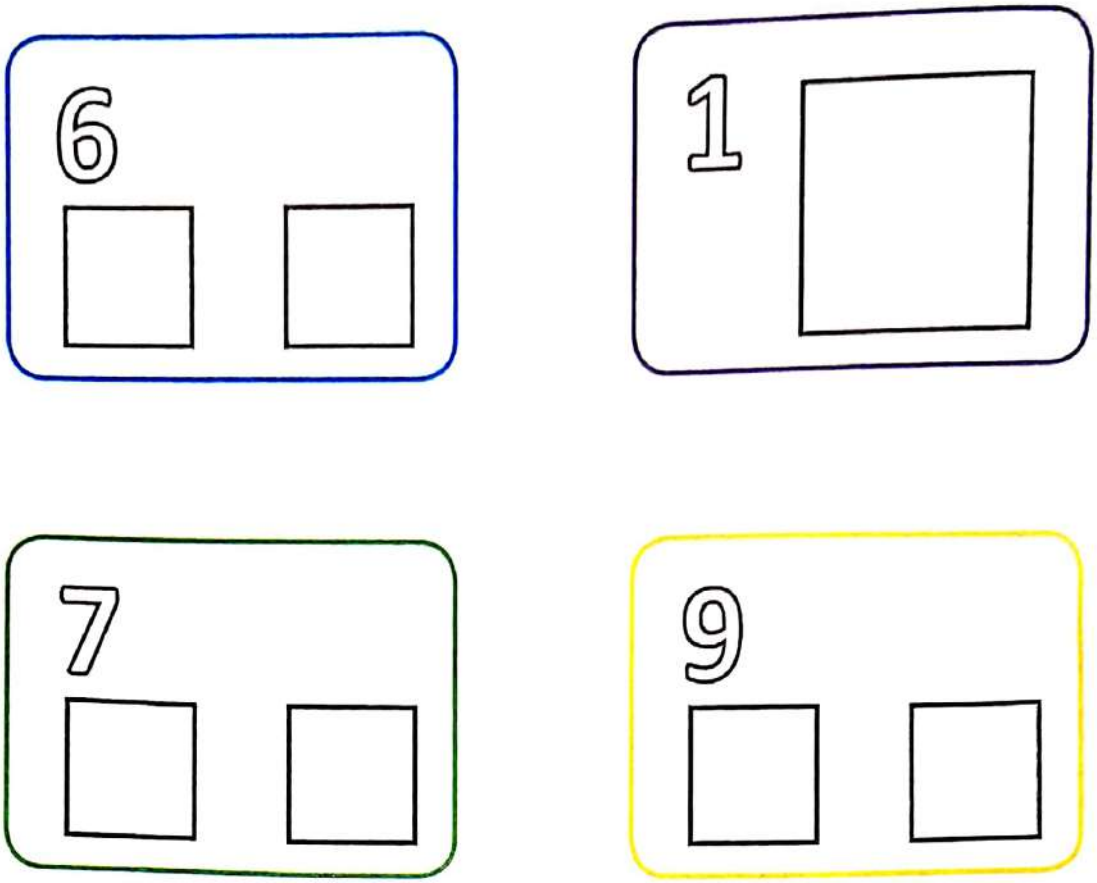

Fill in the tens frame with the correct number of dots .

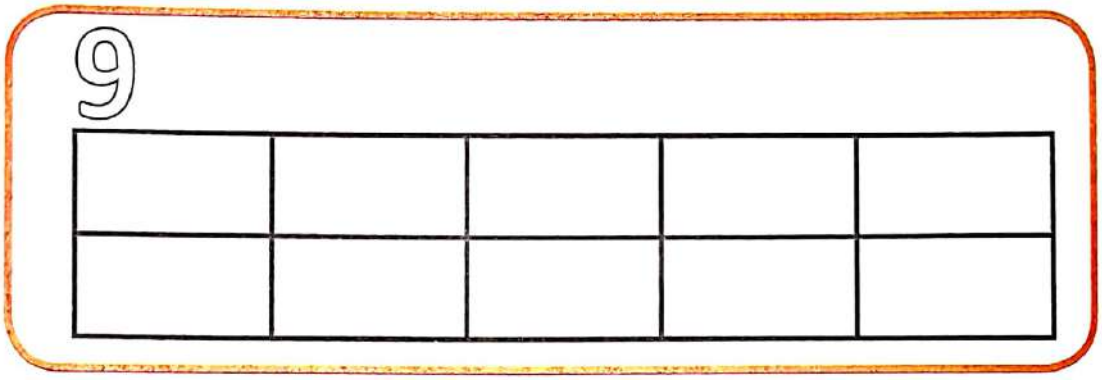

مع تمنياتى بالنجاح والتفوق
مستر وليد المصرى
معلم خبير رياضيات
م : ٠٠٩٢٢٩٤٧٦٩٤٨

الممسوحة ضوئيا بـ CamScanner

7

Write the number just before in each of the following.

9 ⬅ .....

6 ⬅ .....

2 ⬅ .....

3 ⬅ .....

Write the number just after in each of the following.

8 ➡ .....

2 ➡ .....

5 ➡ .....

7 ➡ .....

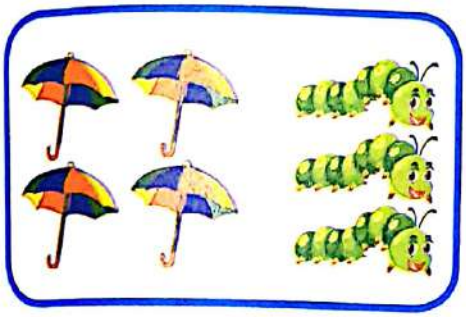

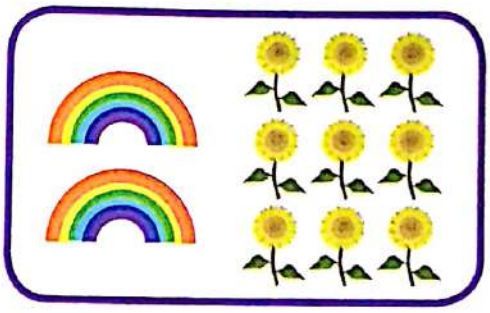

Circle the smaller group in each of the following.

مع تمنياتى بالنجاح والتفوق
مستر وليد المصرى
معلم خبير رياضيات
م: ٠١٢٢٩٤٧٦٩٤٨

الممسوحة ضوئيا بـ CamScanner

Trace and Write number 10 .

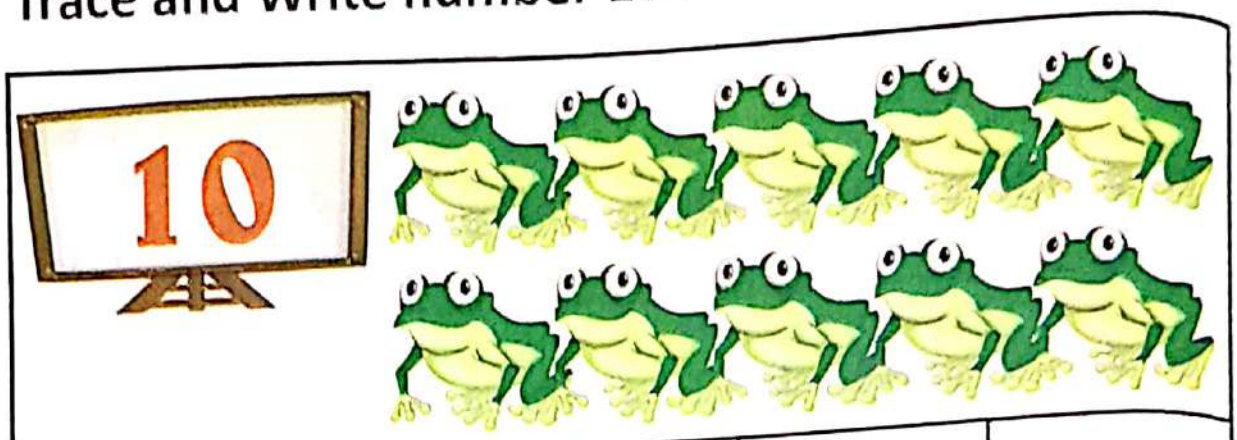

10	10	10	10	10
10	10	10	10	10
10				
10				

Circle the group that has 10 obiect.

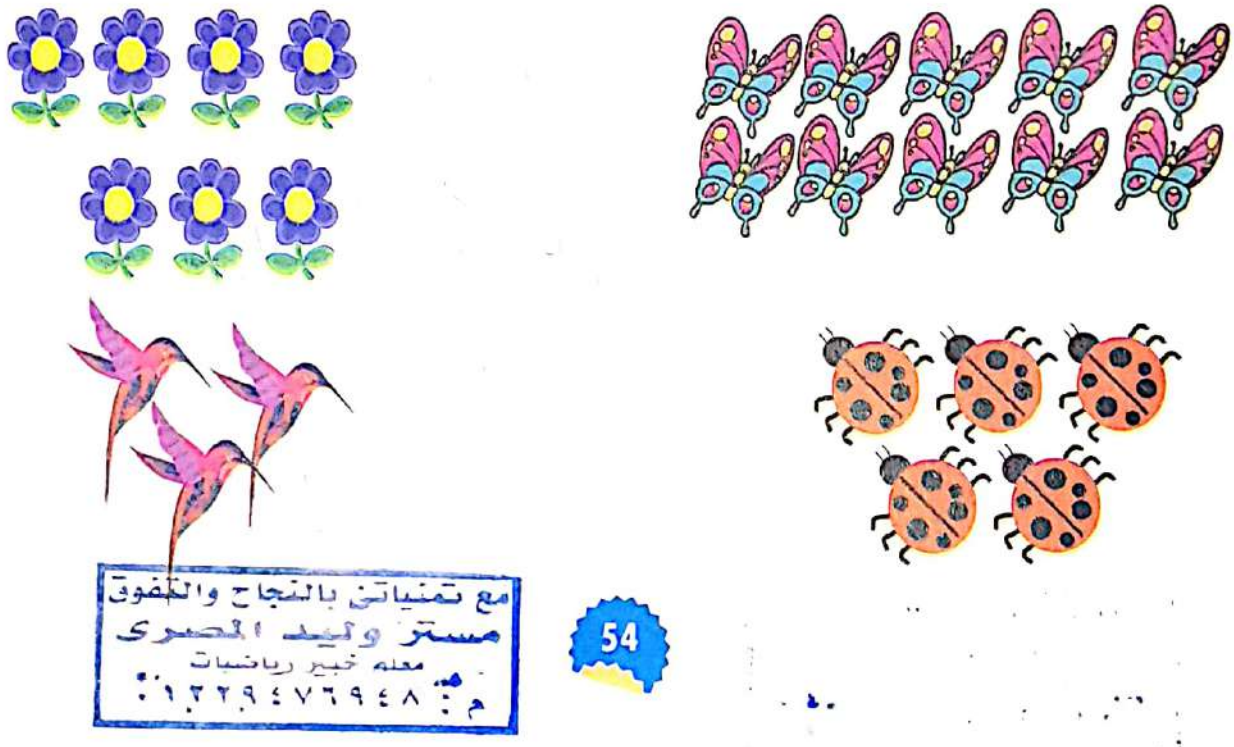

مع تمنياتي بالنجاح والتفوق
مستر وليد المصري
معلم خبير رياضيات
م: ٠١٢٢٩٤٧٦٩٤٨

الممسوحة ضوئيا بـ CamScanner

Color 10 in each row.

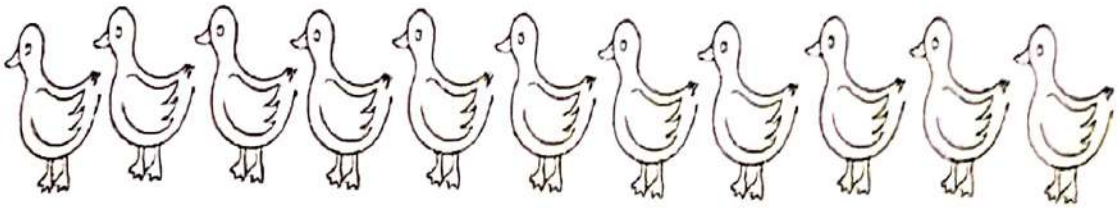

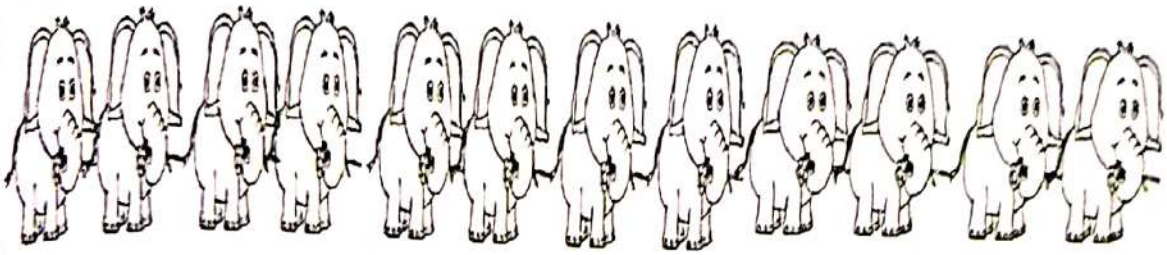

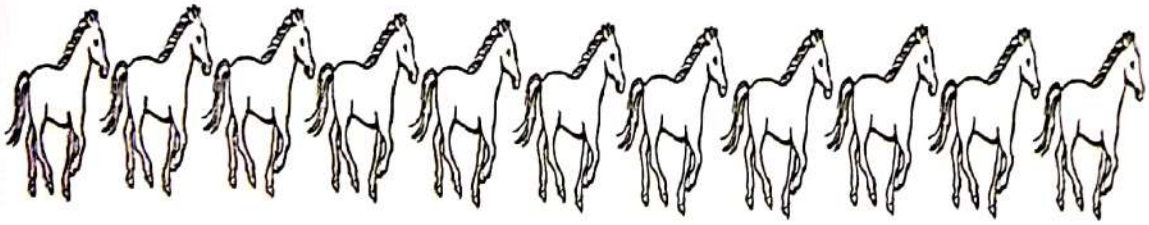

Complete the following table.

		10		
Colour	10	10	10	10
Trace	10	10	10	10
Write				

مع تمنياتي بالنجاح والتفوق
مستر وليد المصري
معلم خبير رياضيات
ت: م: ٠١٢٢٩٤٧٦٩٤٨

الممسوحة ضوئيا بـ CamScanner

Count and Circle the correct number .

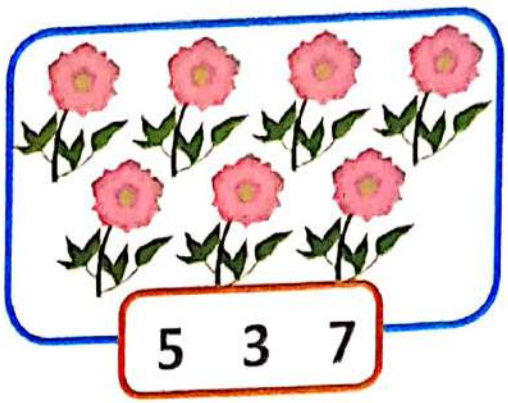

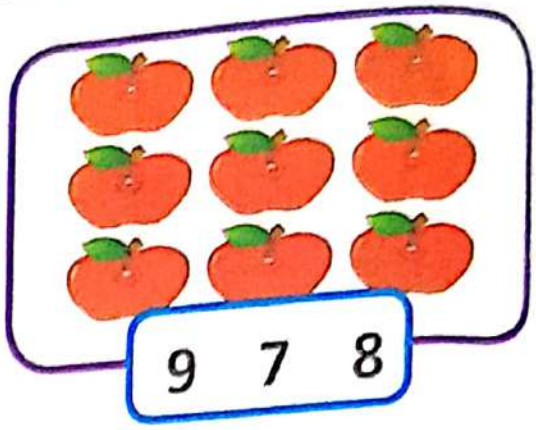

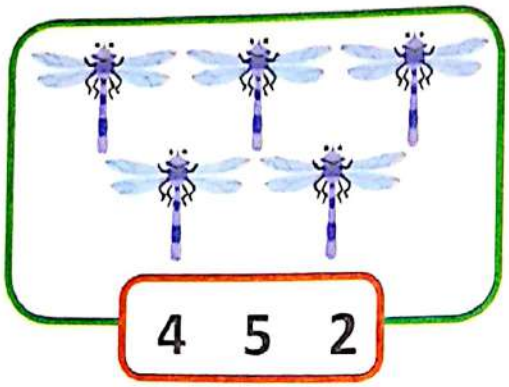

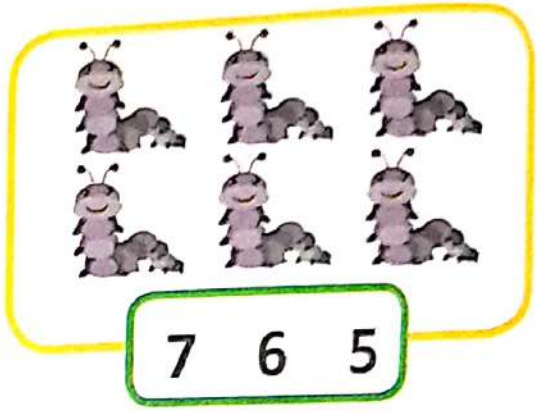

Count and Write the correct number .

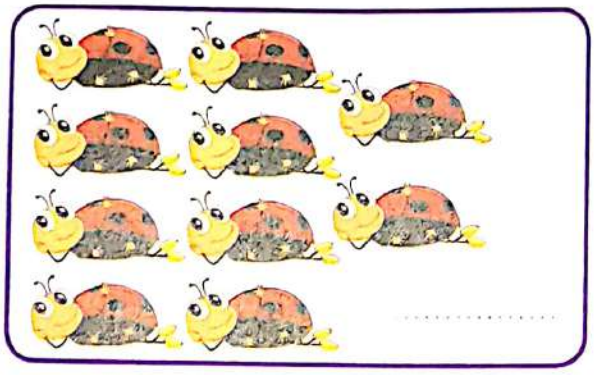

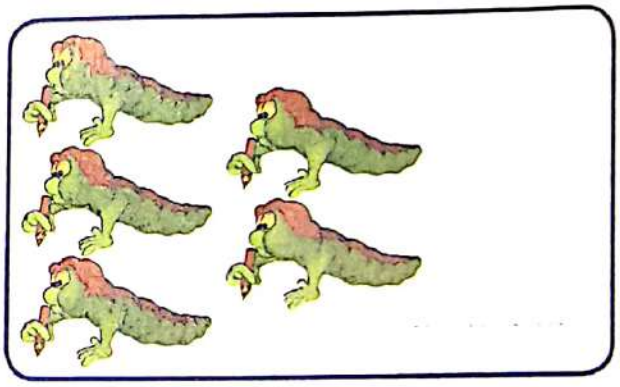

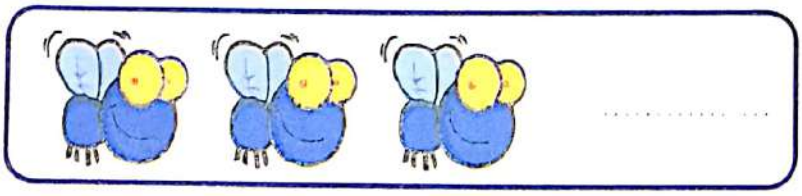

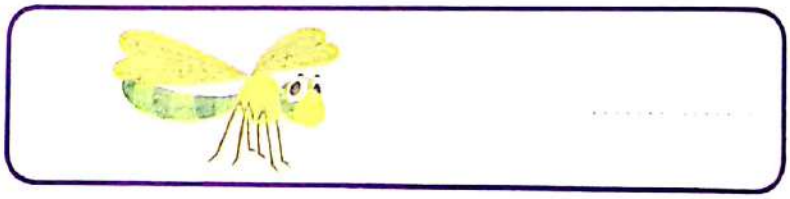

مع تمنياتي بالنجاح والتفوق
مستر وليد المصري
معلم خبير رياضيات
م : ٠١٢٢٩٤٧٦٩٤٨

الممسوحة ضوئيا بـ CamScanner

Put dots inside the small square according to the number in each box but make sure that each small square holds maximum 5 dots .

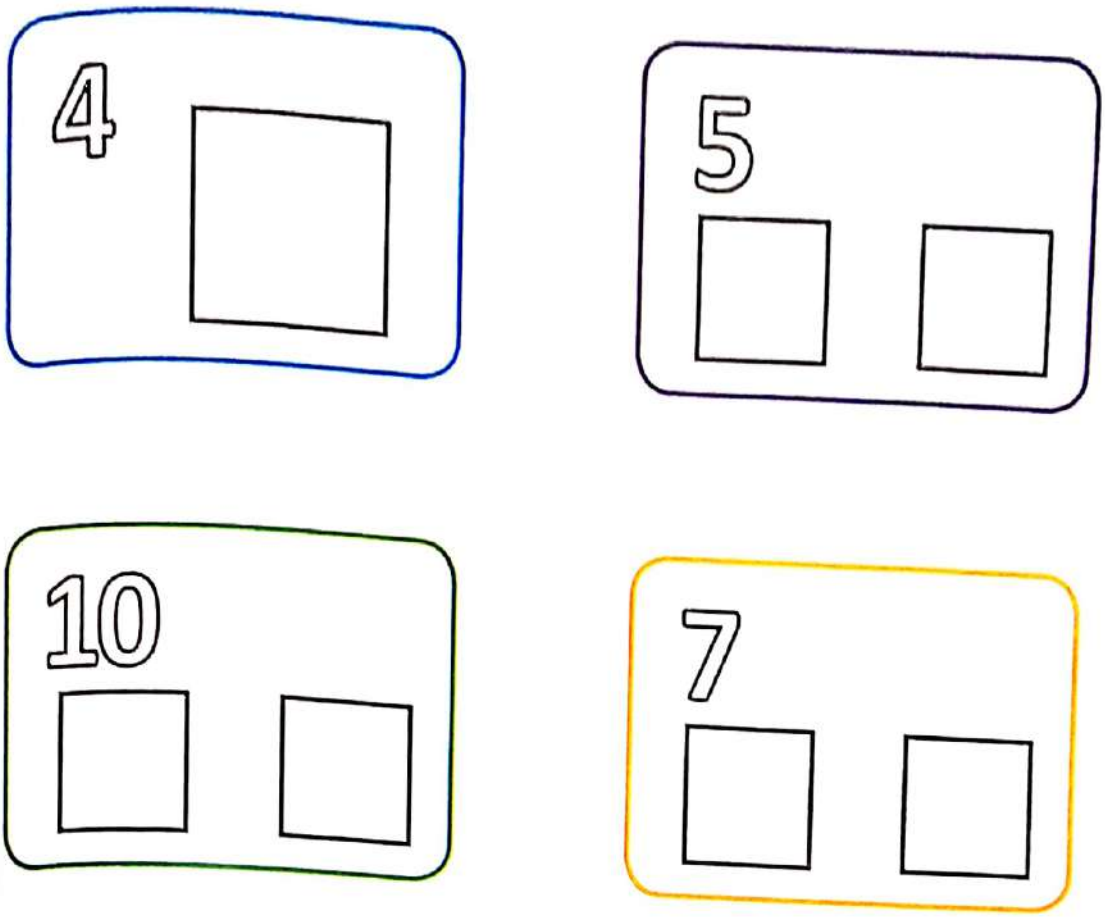

Fill in the tens frame with the correct number of dots .

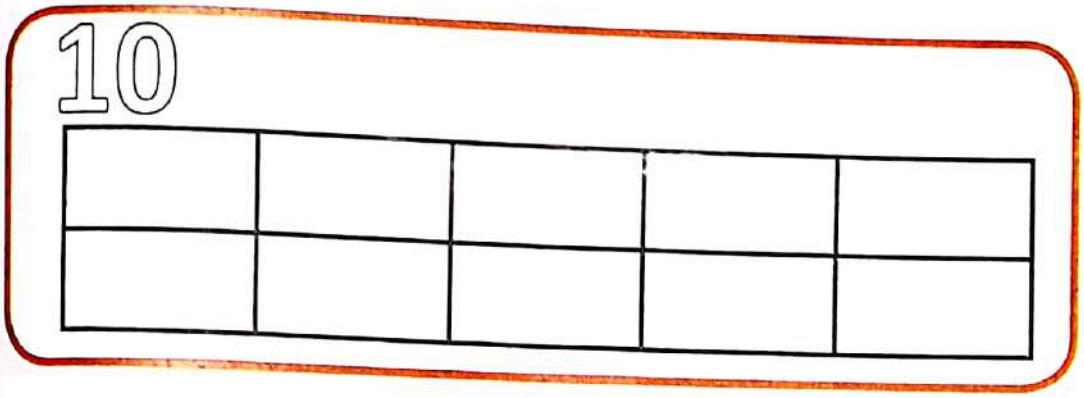

مع تمنياتى بالنجاح والتفوق
مستر وليد المصرى
معلم خبير رياضيات
م : ٠١٢٢٩٤٧٦٩٤٨

الممسوحة ضوئيا بـ CamScanner

3

Write the number just before in each of the following

..... ⇦ 8

..... ⇦ 2

..... ⇦ 6

..... ⇦ 10

Write the number just after in each of the following

5 ⇨ .....

7 ⇨ .....

3 ⇨ .....

4 ⇨ .....

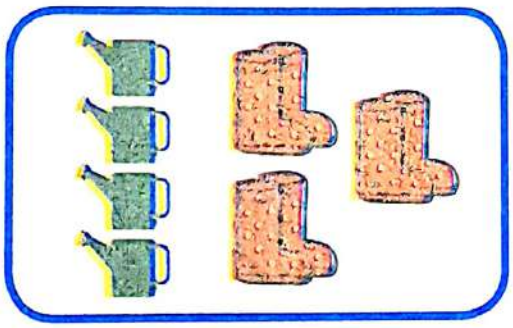

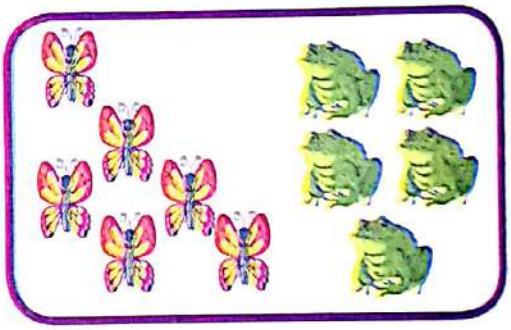

Circle thr smaller group in each of the following.

مع تمنياتي بالنجاح والتفوق
مستر وليد المصري
معلم خبير رياضيات
م : ٠١٢٢٩٤٧٦٩٤٨

الممسوحة ضوئيا بـ CamScanner

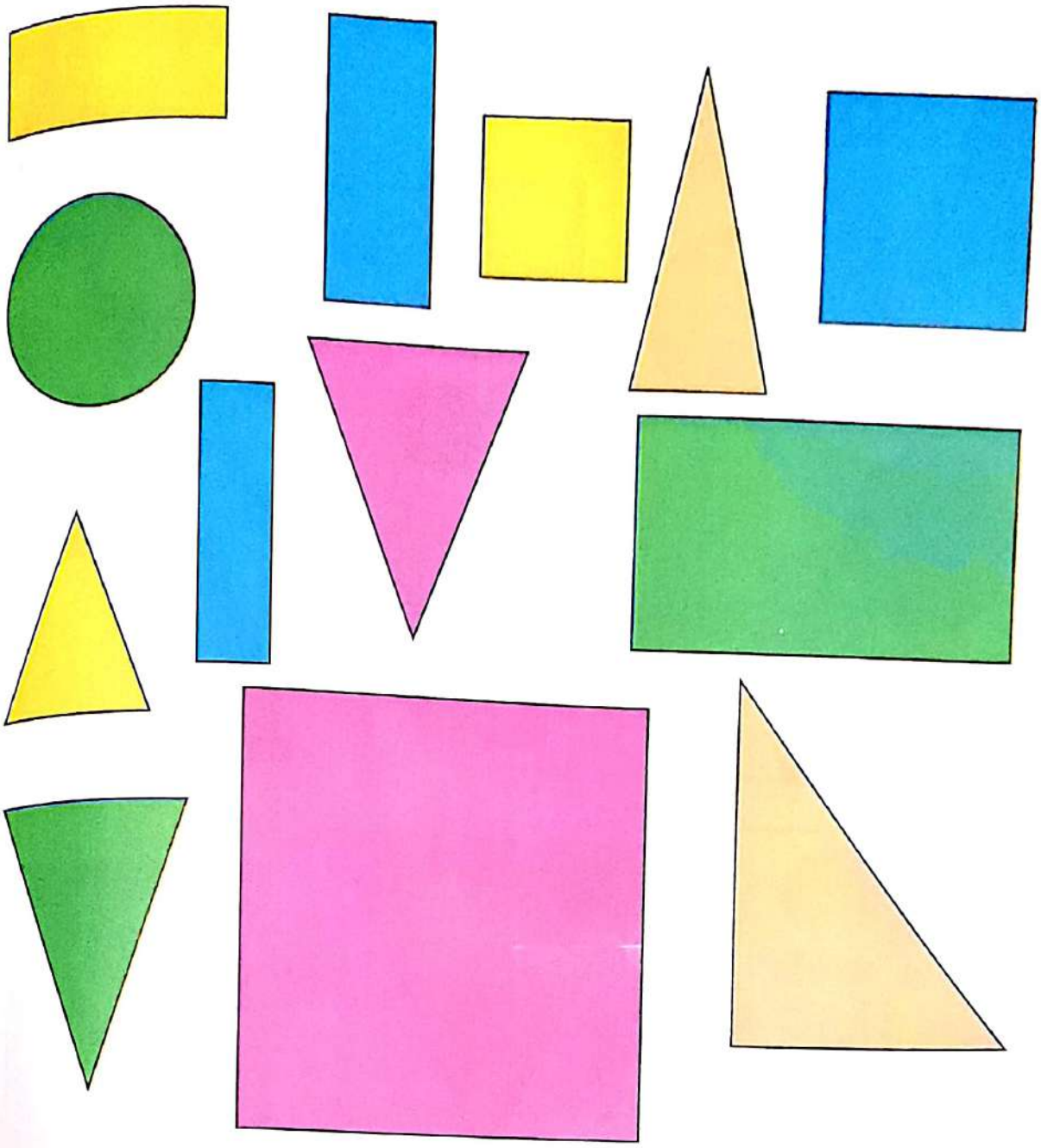

Fill in the following table according to the shape .

Shape	□	▭	△	○
Number				

مع تمنياتي بالنجاح والتفوق
مستر وليد المصري
معلم خبير رياضيات
م: ٠١٢٢٩٤٧٦٩٤٨

الممسوحة ضوئيا بـ CamScanner

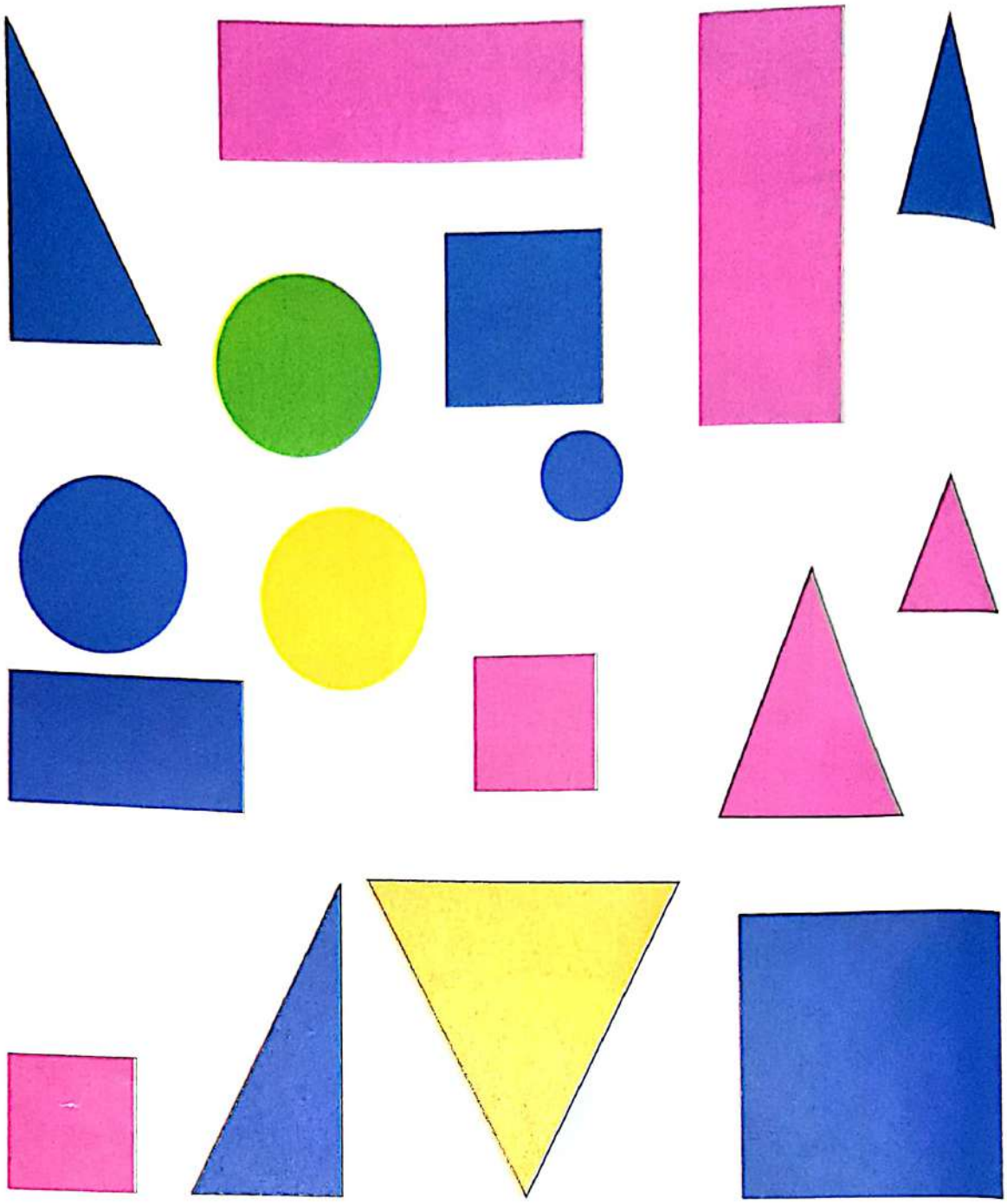

Fill in the following table according to the color .

Color			
Number			

مع تمنياتى بالنجاح والتفوق
مستر وليد المصرى
معلم خبير رياضيات
م: ٠١٢٢٩٤٧٦٩٤٨

الممسوحة ضوئيا بـ CamScanner

Heavier \ Lighter object

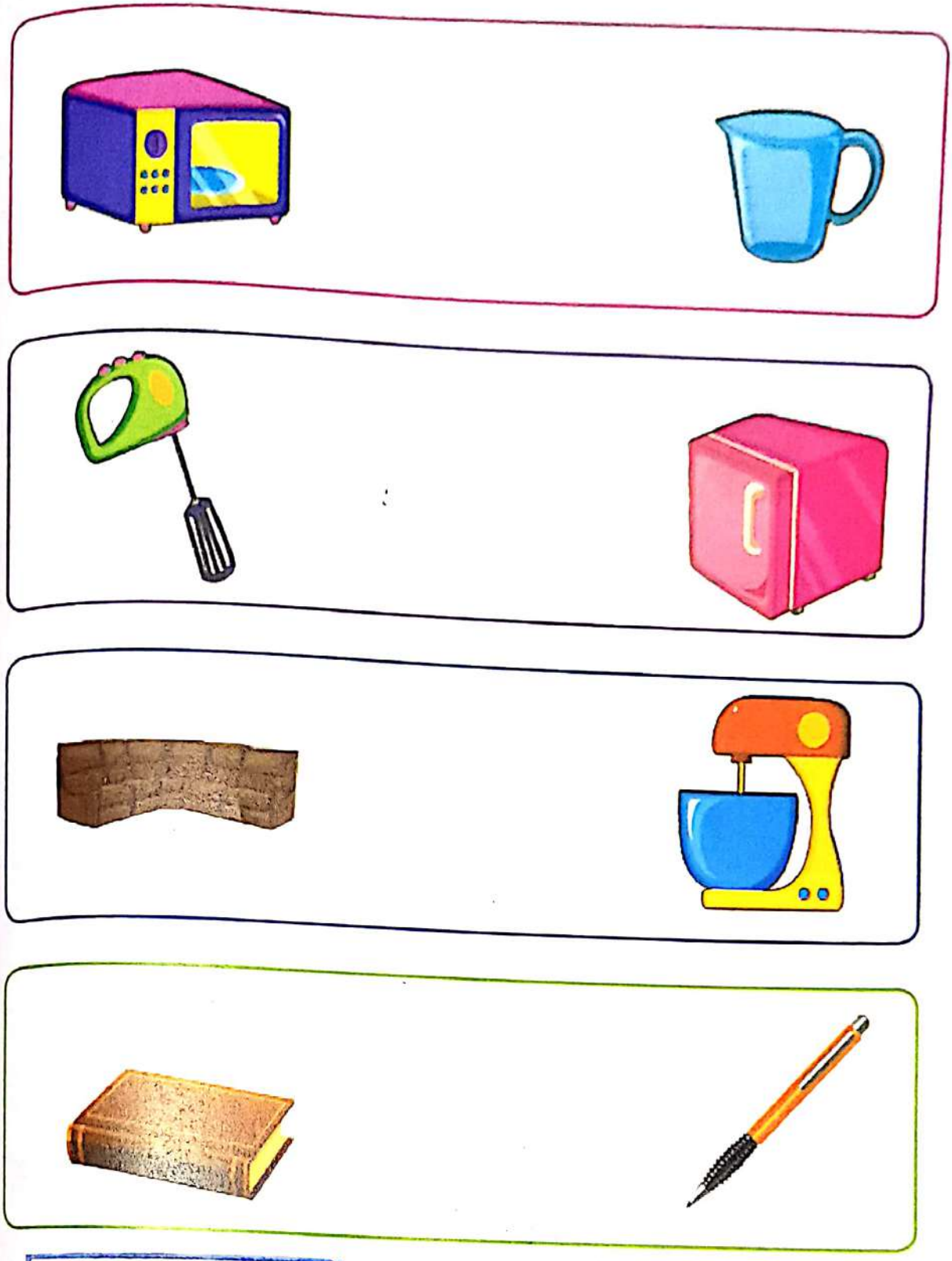

Circle the heavier object and Put a (✓) under the lighter objected .

مع تمنياتى بالنجاح والتفوق
مستر وليد المصرى
معلم خبير رياضيات
م: ٠١٢٢٩٤٧٦٩٤٨

الممسوحة ضوئيا بـ CamScanner

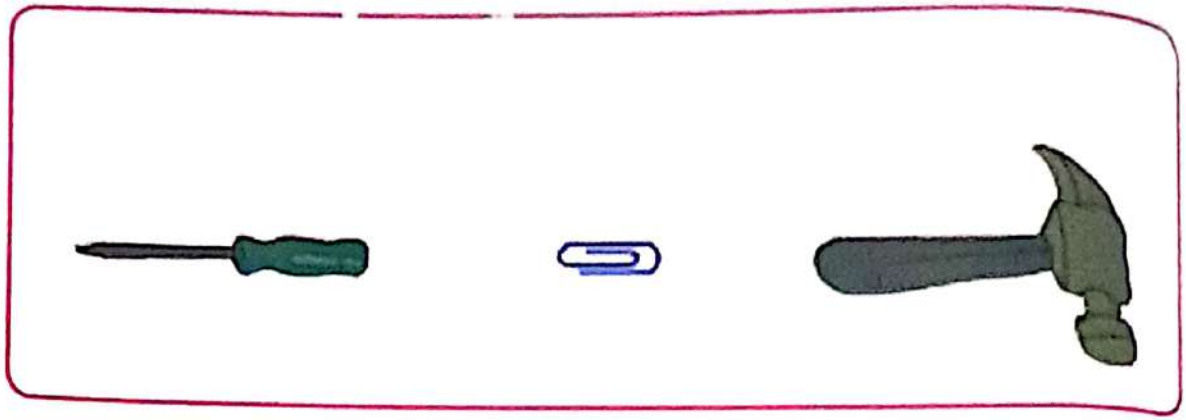

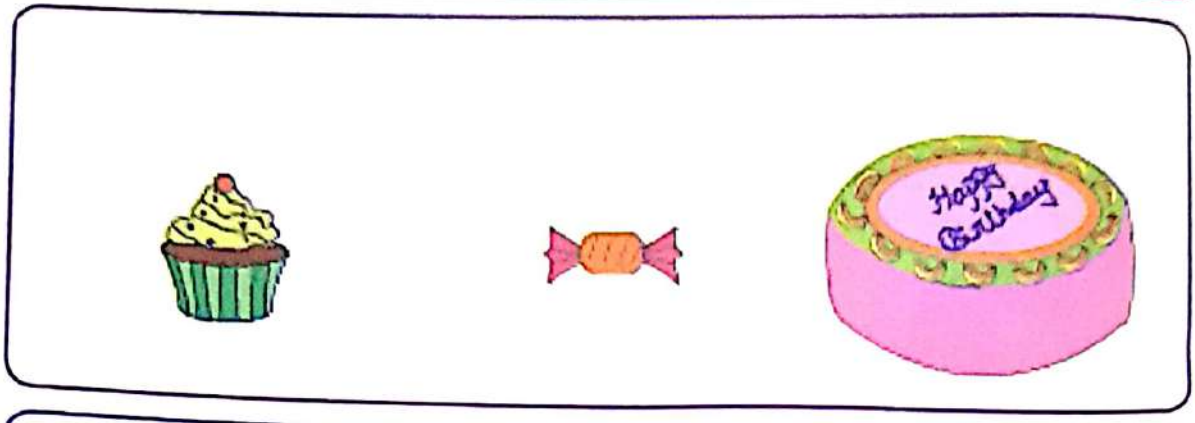

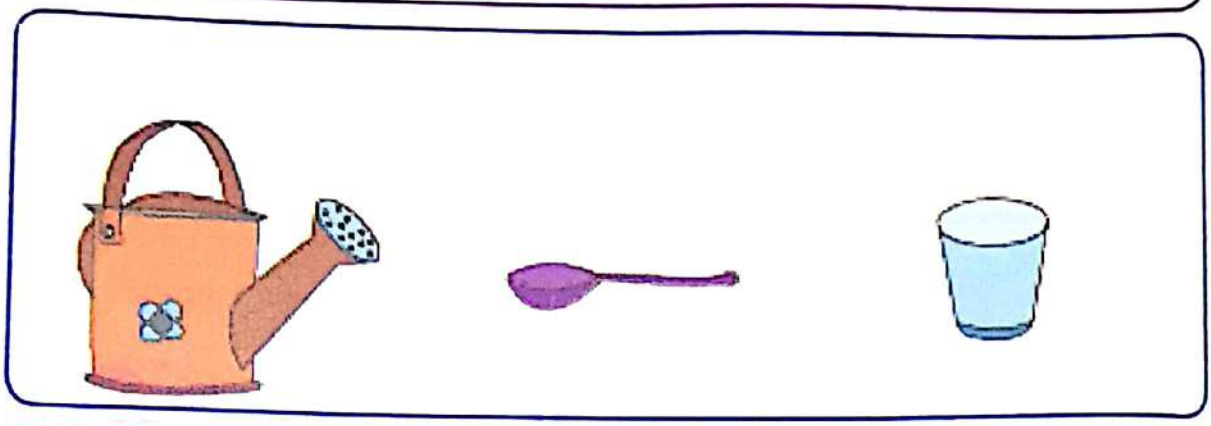

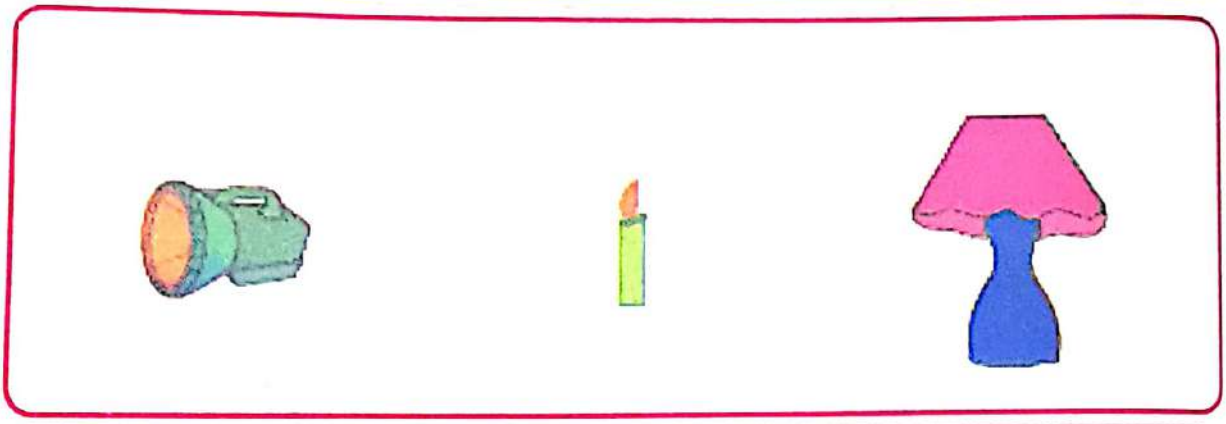

Circle the lightest object.

مع تمنياتى بالنجاح والتفوق
مستر وليد المصرى
معلم خبير رياضيات
م: ٠١٢٢٩٤٧٦٩٤٨

الممسوحة ضوئيا بـ CamScanner

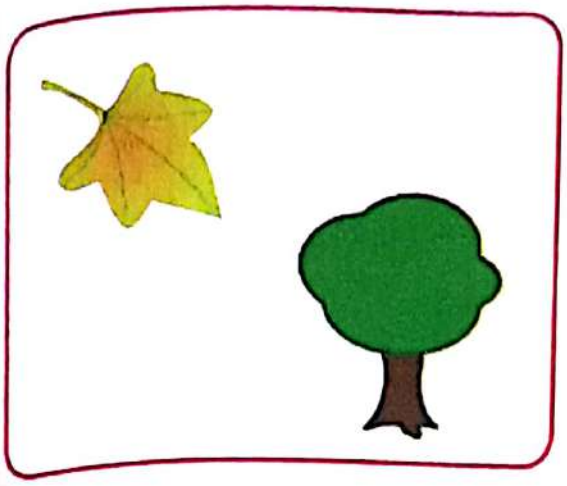

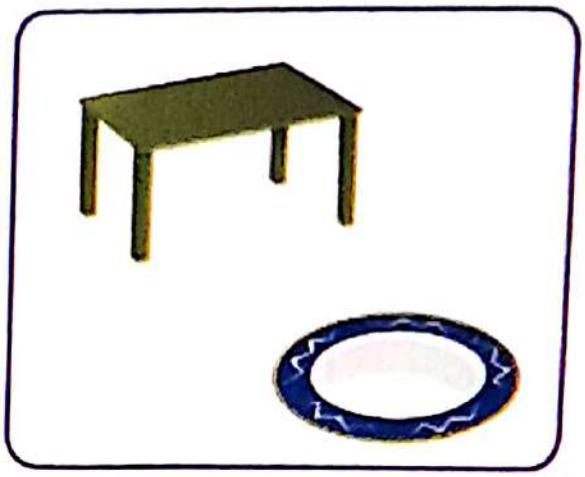

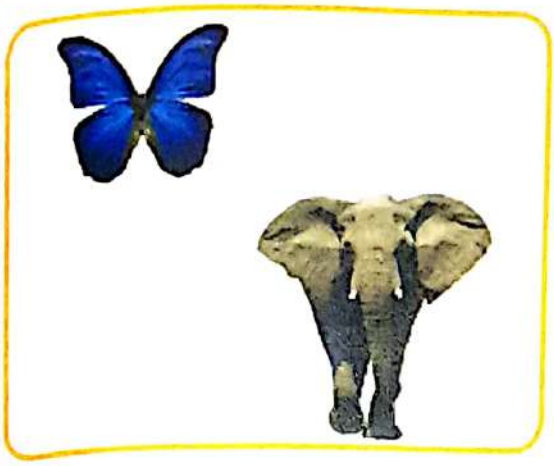

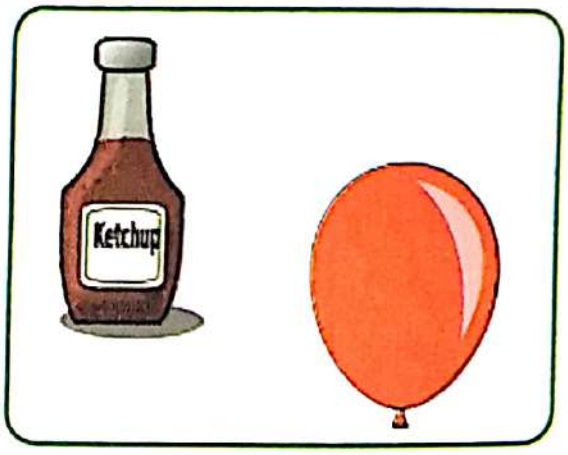

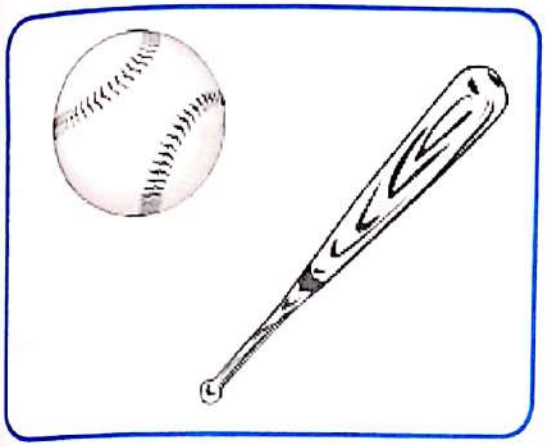

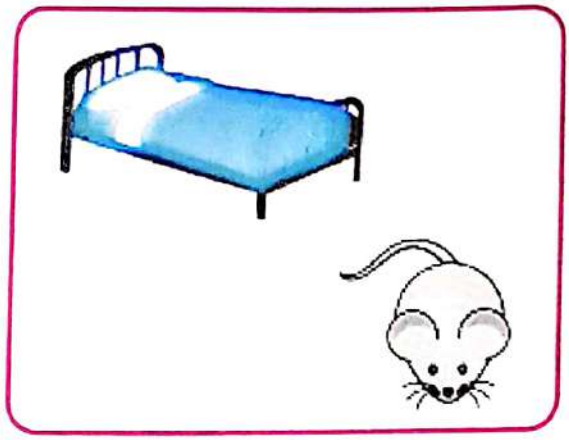

Put (✓) under the heavier object .

مع تمنياتي بالنجاح والتفوق
مستر وليد المصري
معلم خبير رياضيات
م: ٠١٢٢٩٤٧٦٩٤٨

الممسوحة ضوئيا بـ CamScanner

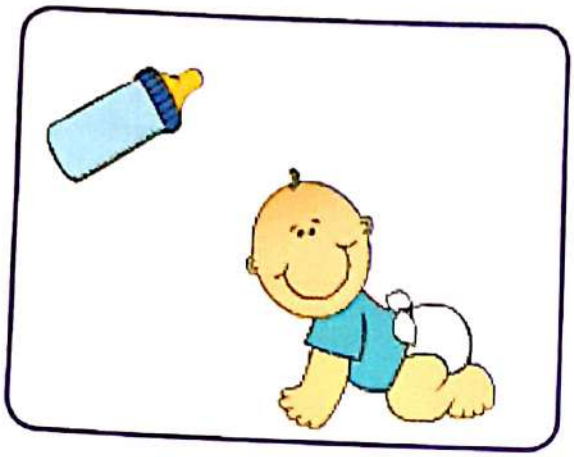

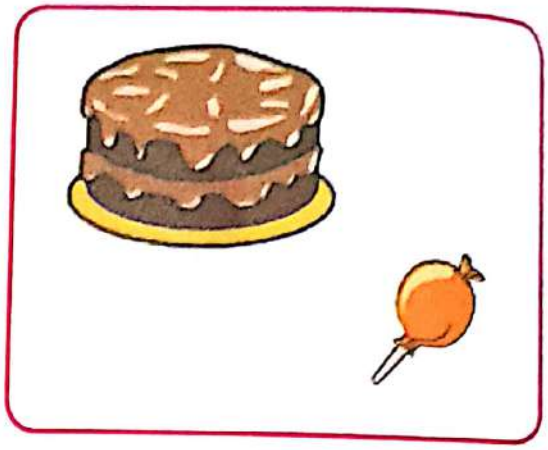

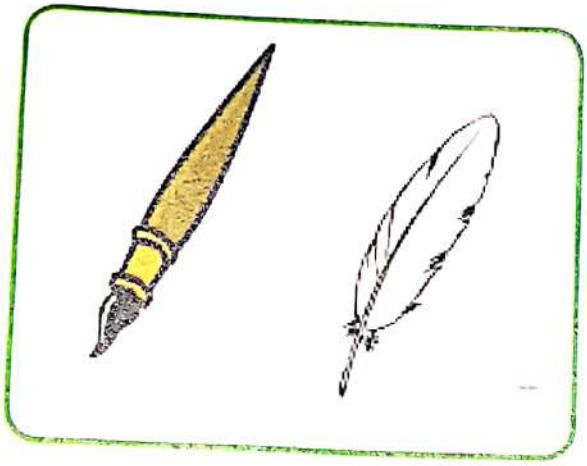

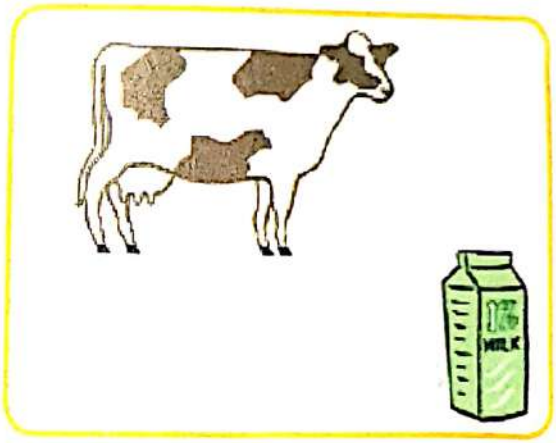

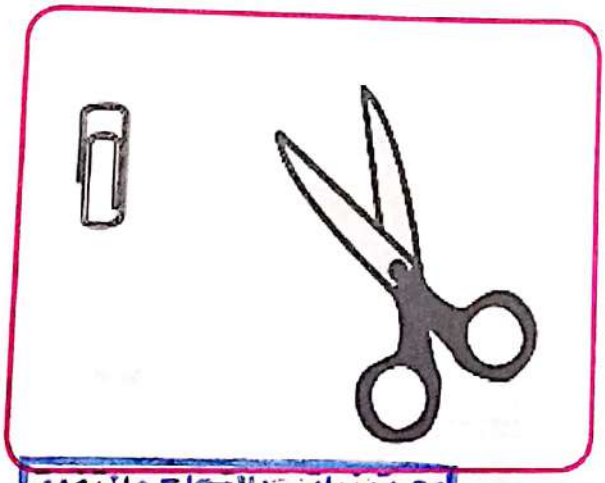

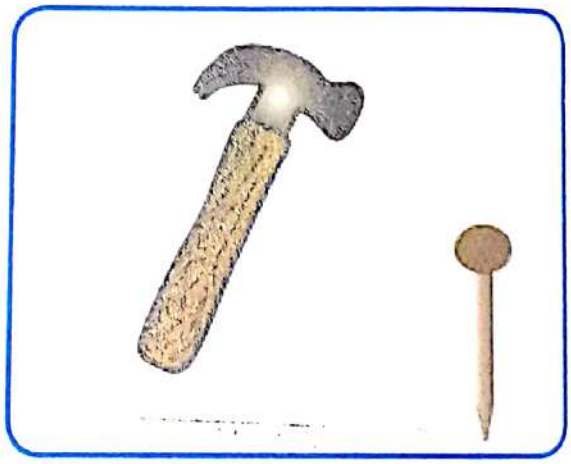

Put (✓) under the Lighter object .

مع تمنياتي بالنجاح والتفوق
مستر وليد المصري
معلم خبير رياضيات
م: ٠١٢٢٣٤٧٦٩٤٨

الممسوحة ضوئيا بـ CamScanner

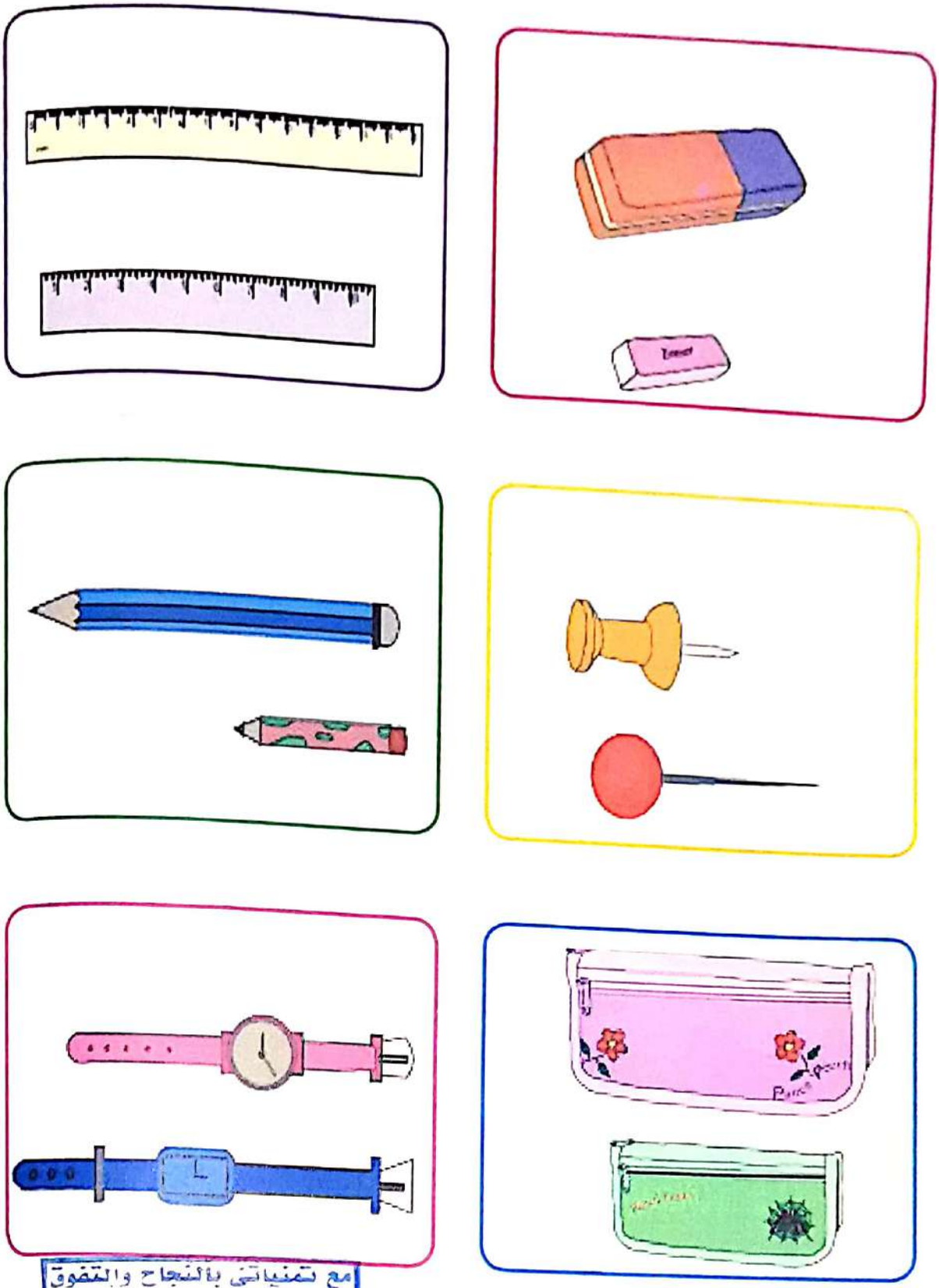

Circle the taller object .

مع تمنياتى بالنجاح والتفوق
مستر وليد المصرى
معلم خبير رياضيات
م : ٠١٢٢٩٤٧٦٩٤٨

الممسوحة ضوئيا بـ CamScanner

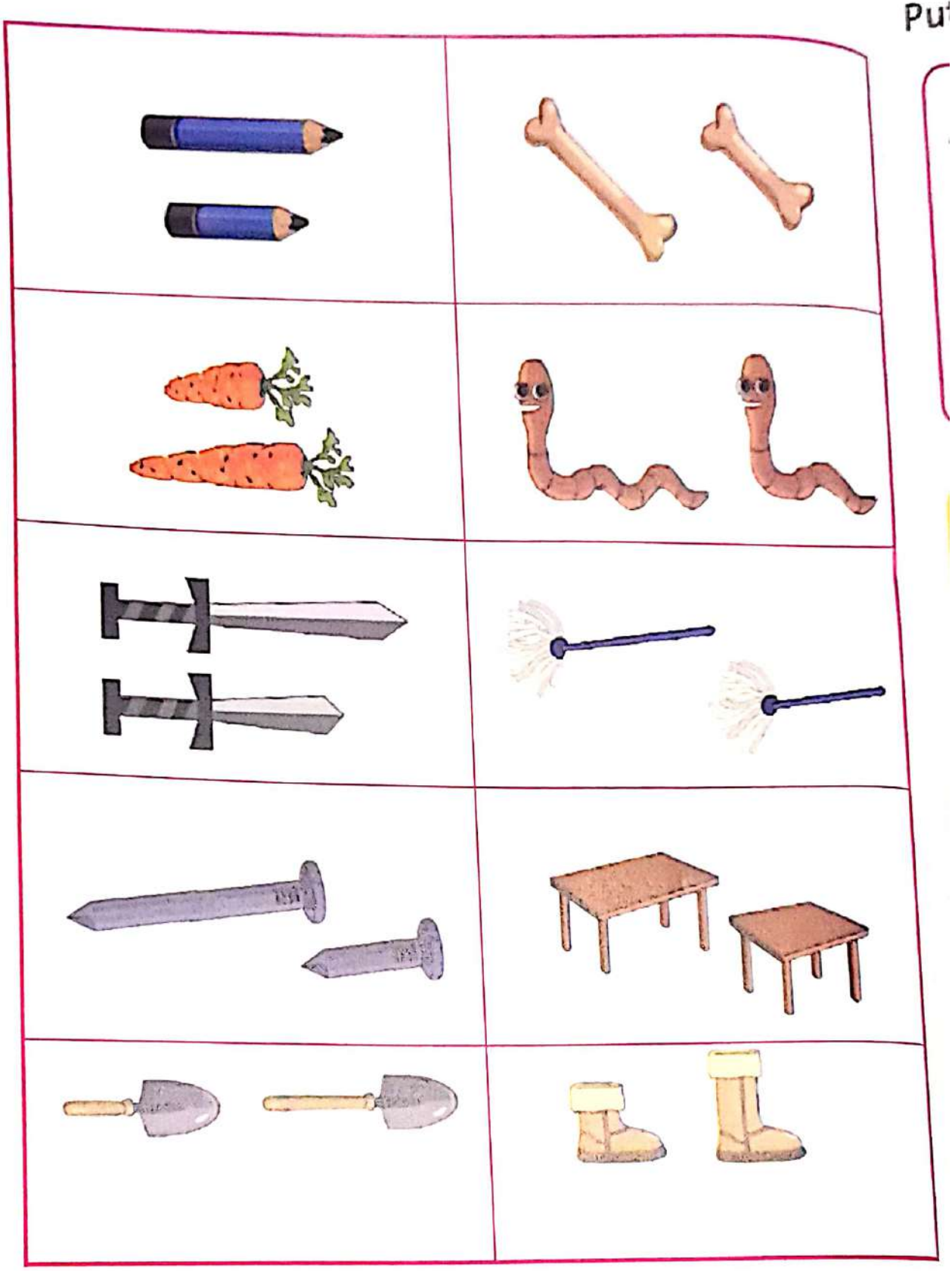

Circle the shorter object in each of the following .

Put

مع تمنياتي بالنجاح والتفوق
مستر وليد المصري
معلم خبير رياضيات
م: ٠١٢٢٩٤٧٦٩٤٨

الممسوحة ضوئيا بـ CamScanner

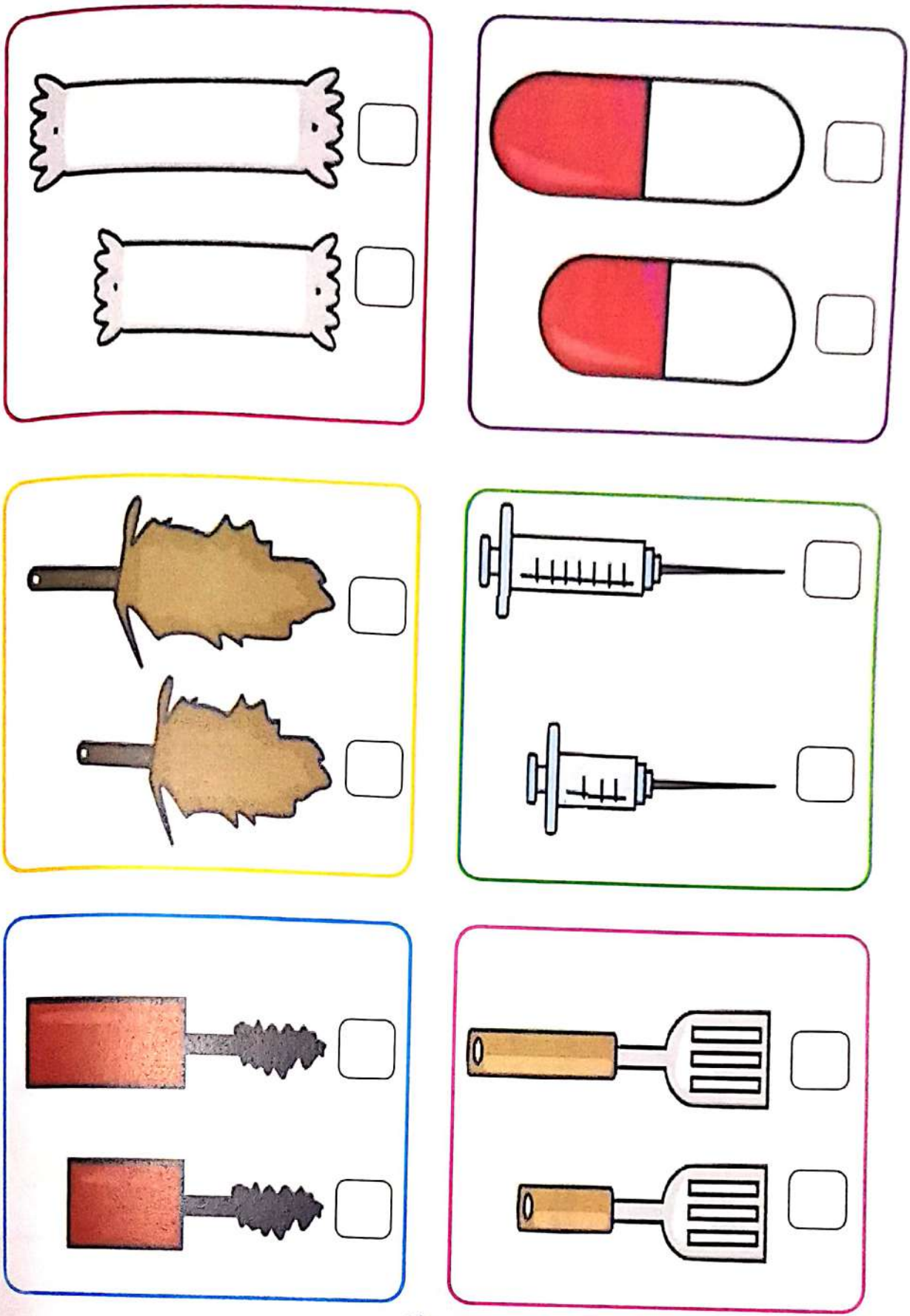

Put (✓) in the box beside the taller object .

مع تمنياتي بالنجاح والتفوق
مستر وليد الحسوى
معلم خبير رياضيات
٠١٢٢٩٤٧٦٩٤٨

الممسوحة ضوئيا بـ CamScanner

Put (✓) on the shorter object .

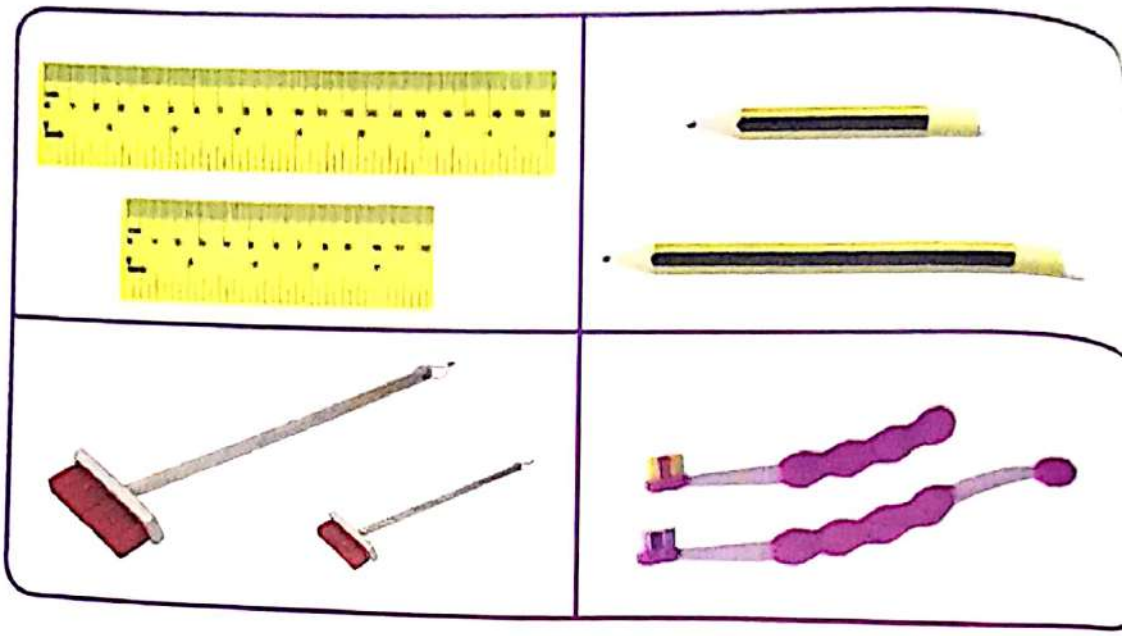

Circle the Taller in each of the following.

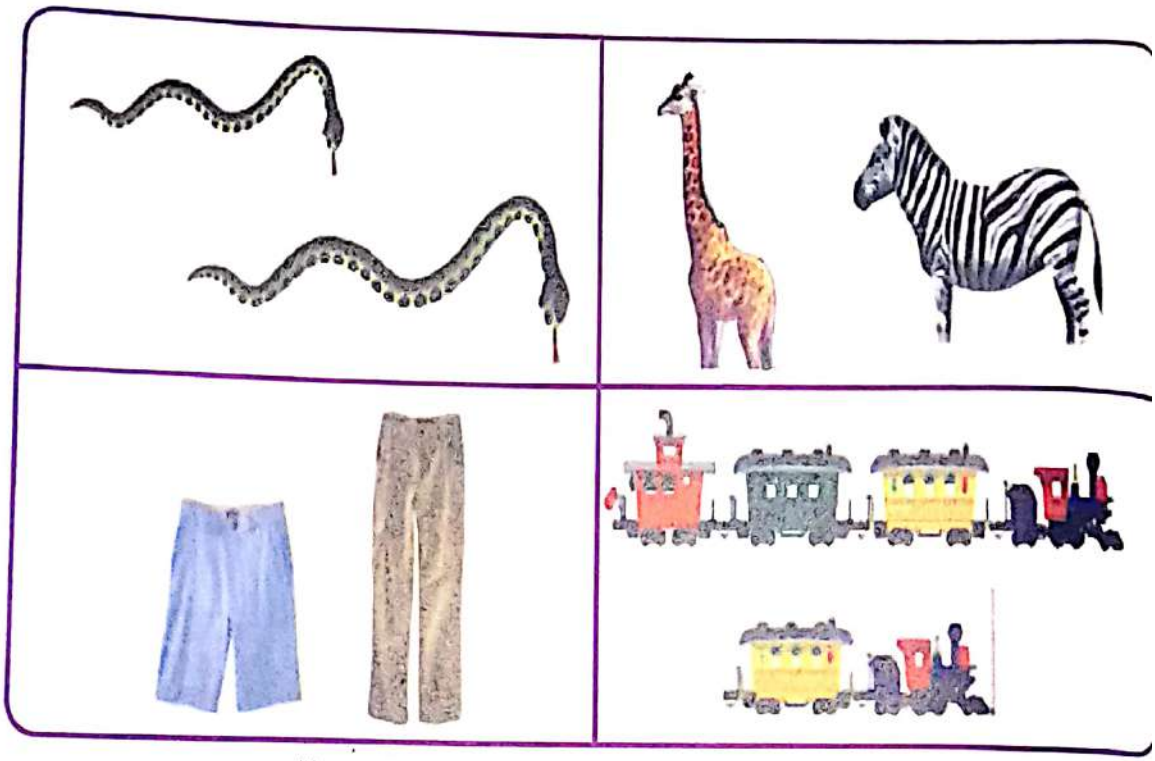

مع تمنياتى بالنجاح والتفوق
مستر/ وليد المصرى
معلم خبير رياضيات
م: ٠١٢٢٩٤٧٦٩٤٨

الممسوحة ضوئيا بـ CamScanner

Bigger than \ Smaller than ?

Put Circle according to the question .

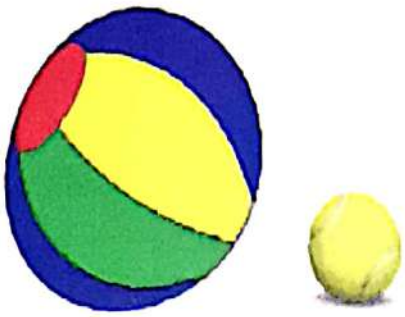

Which is bigger?

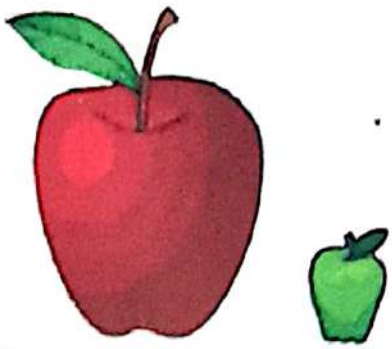

Which is smaller?

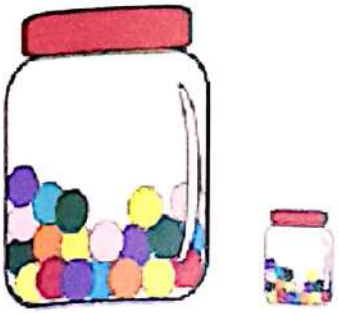

Which is smaller?

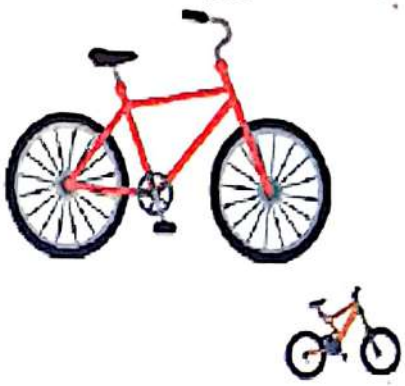

Which is bigger?

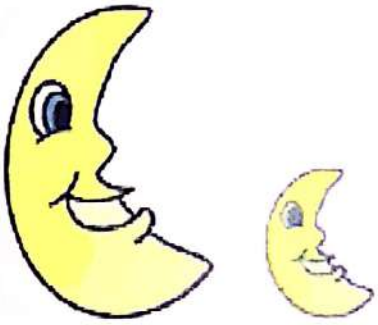

Which is bigger?

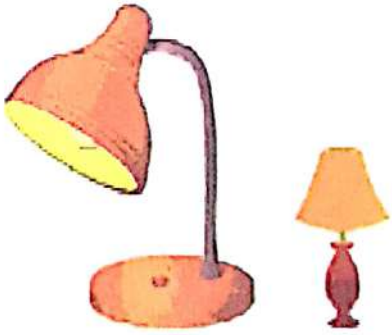

Which is smaller?

مع تمنياتي بالنجاح والتفوق
مستر وليد المصري
معلم خبير رياضيات
م: ٠١٢٢٩٤٧٦٩٤٨

الممسوحة ضوئيا بـ CamScanner

Chapter 4

Trace and Write number 0 .

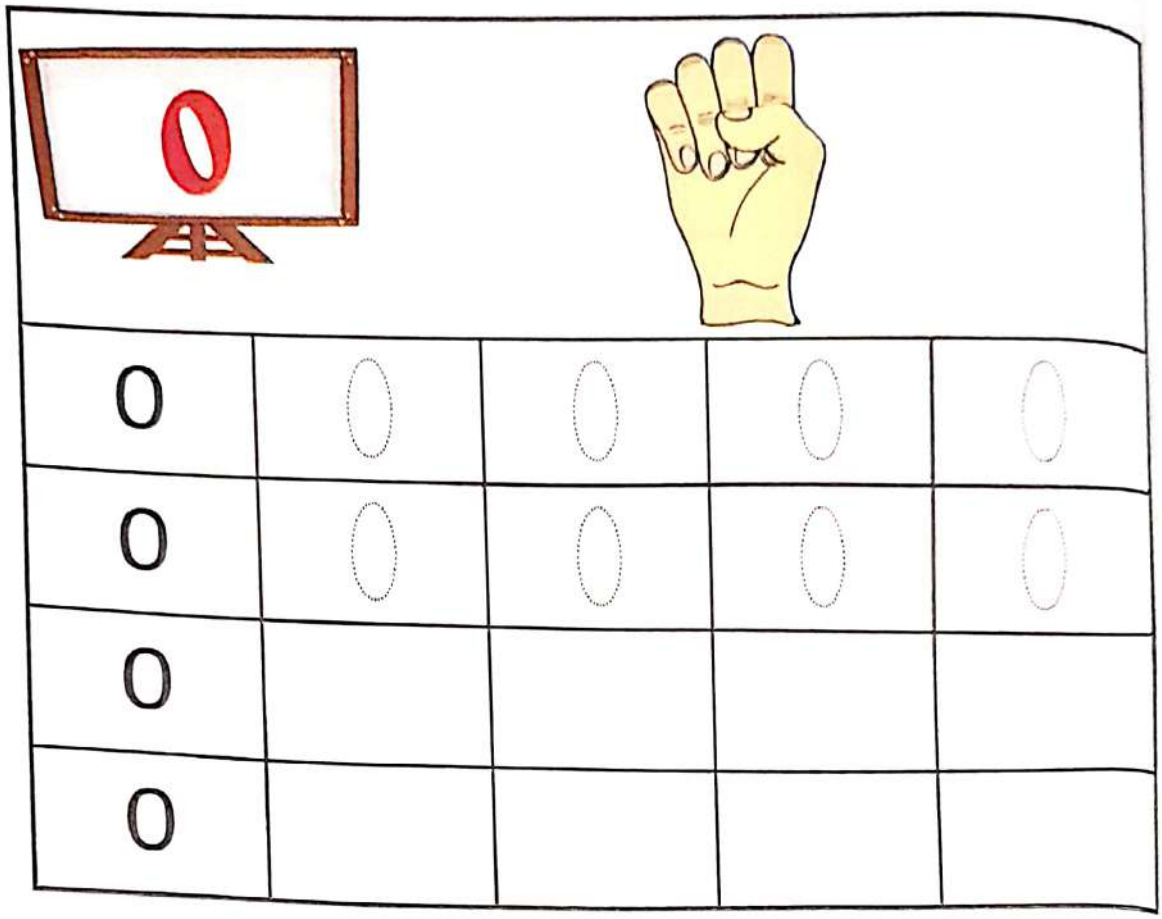

Count and Circle the correct number .

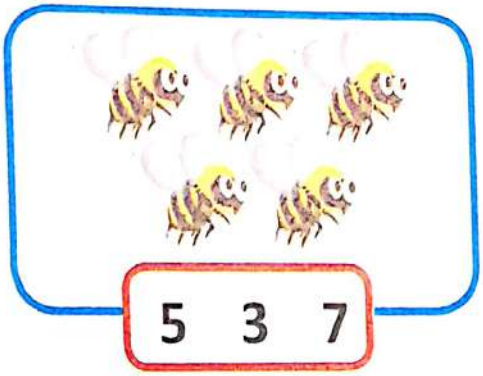

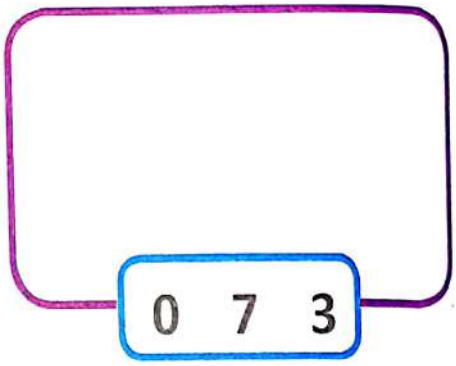

مع تمنياتى بالنجاح والتفوق
مستر وليد المصرى
معلم خبير رياضيات
م ٠١٢٢٩٤٧٦٩٤٨

الممسوحة ضوئيا بـ CamScanner

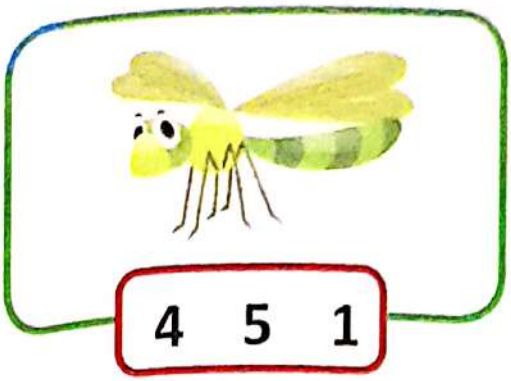

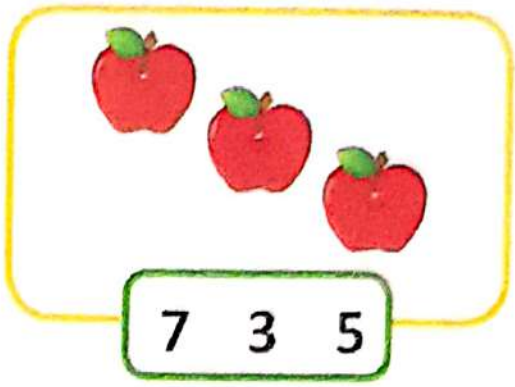

Count and Write the correct number .

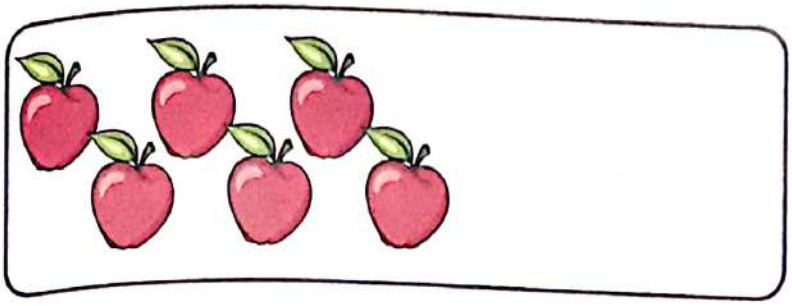

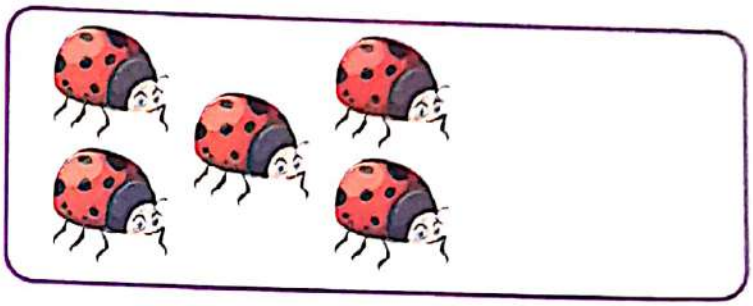

.....

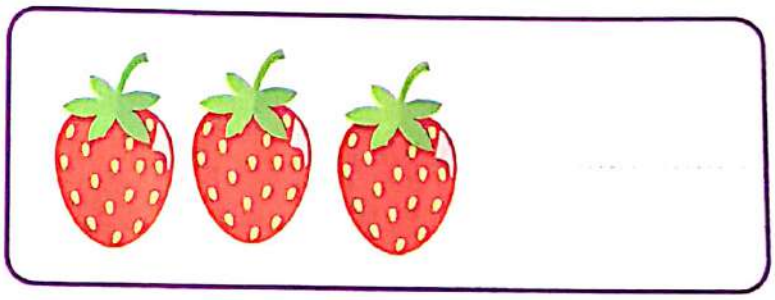

مع تمنياتى بالنجاح والتفوق
مستر وليد المصرى
معلم خبير رياضيات
م: ٠١٢٢٩٤٧٦٩٤٨

الممسوحة ضوئيا بـ CamScanner

Count and Choose the correct number.

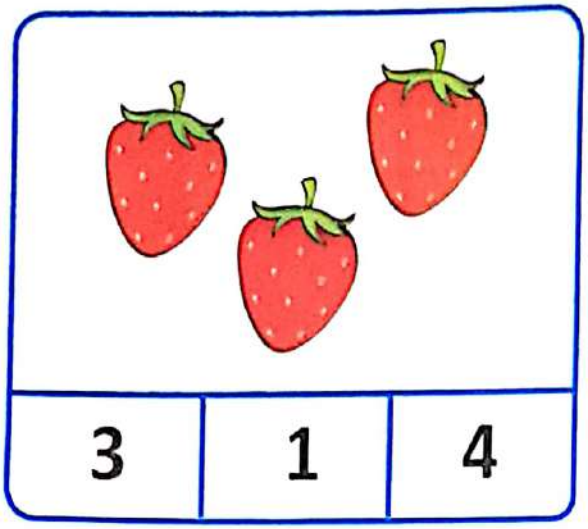

3	1	4

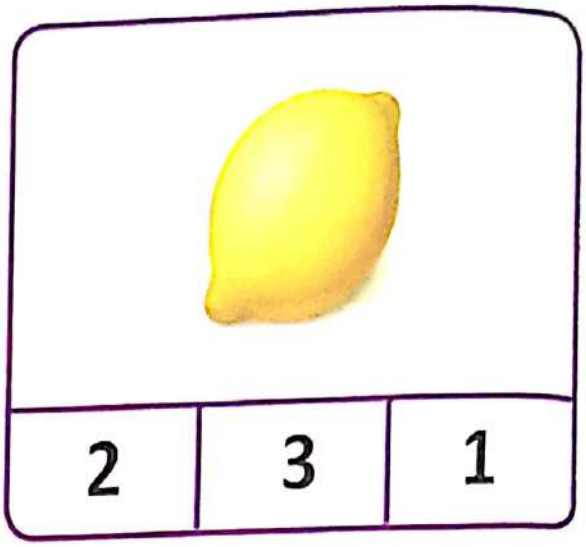

2	3	1

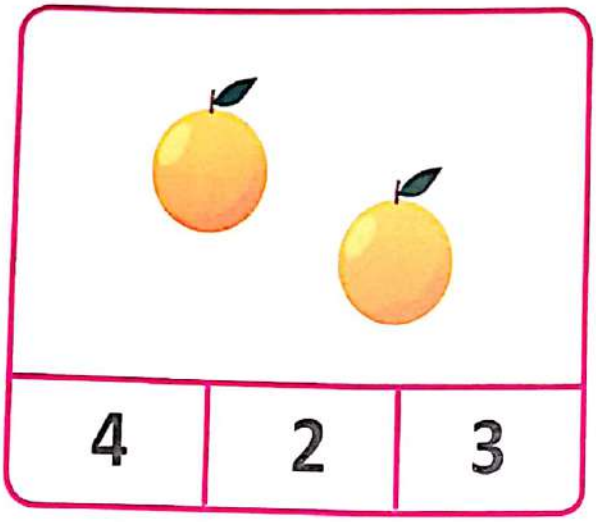

4	2	3

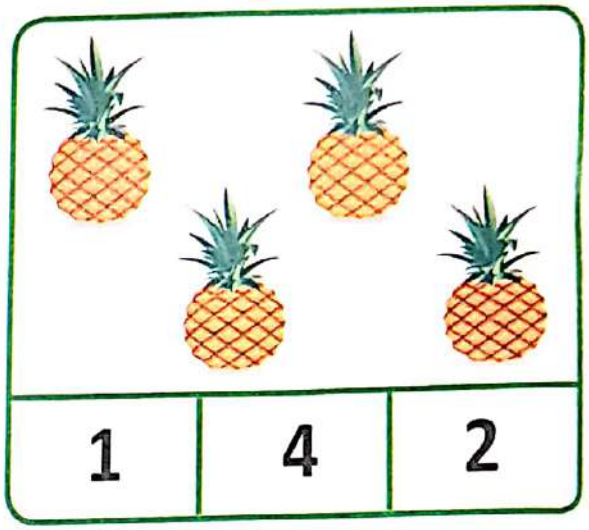

1	4	2

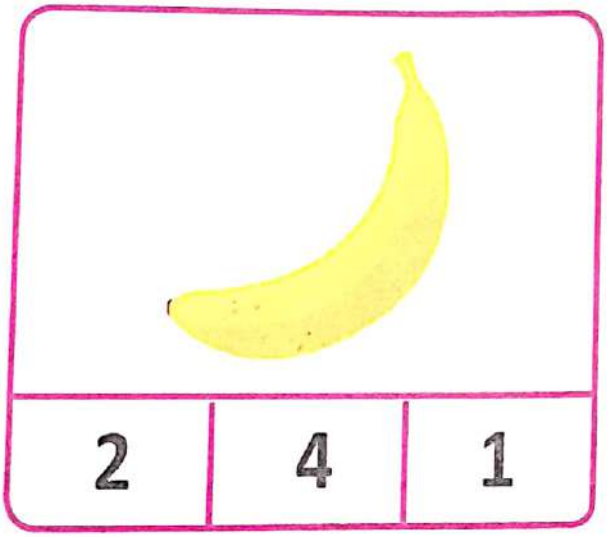

2	4	1

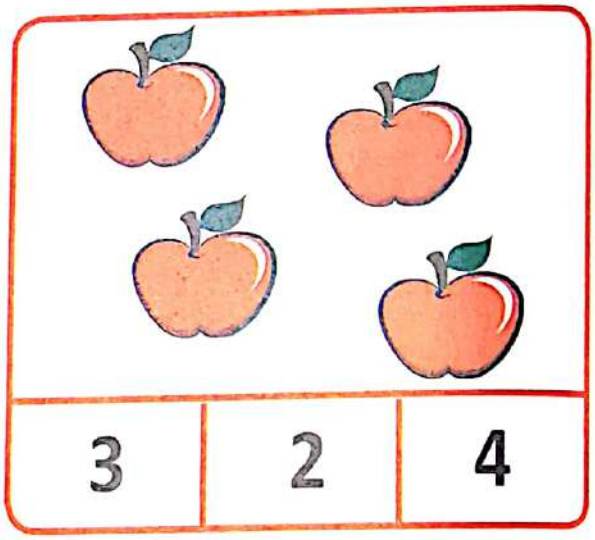

3	2	4

مع تمنياتى بالنجاح والتفوق
مستر وليد المصرى
معلم خبير رياضيات
م: ٠١٢٢٩٤٧٩٩٤٨

الممسوحة ضوئيا بـ CamScanner

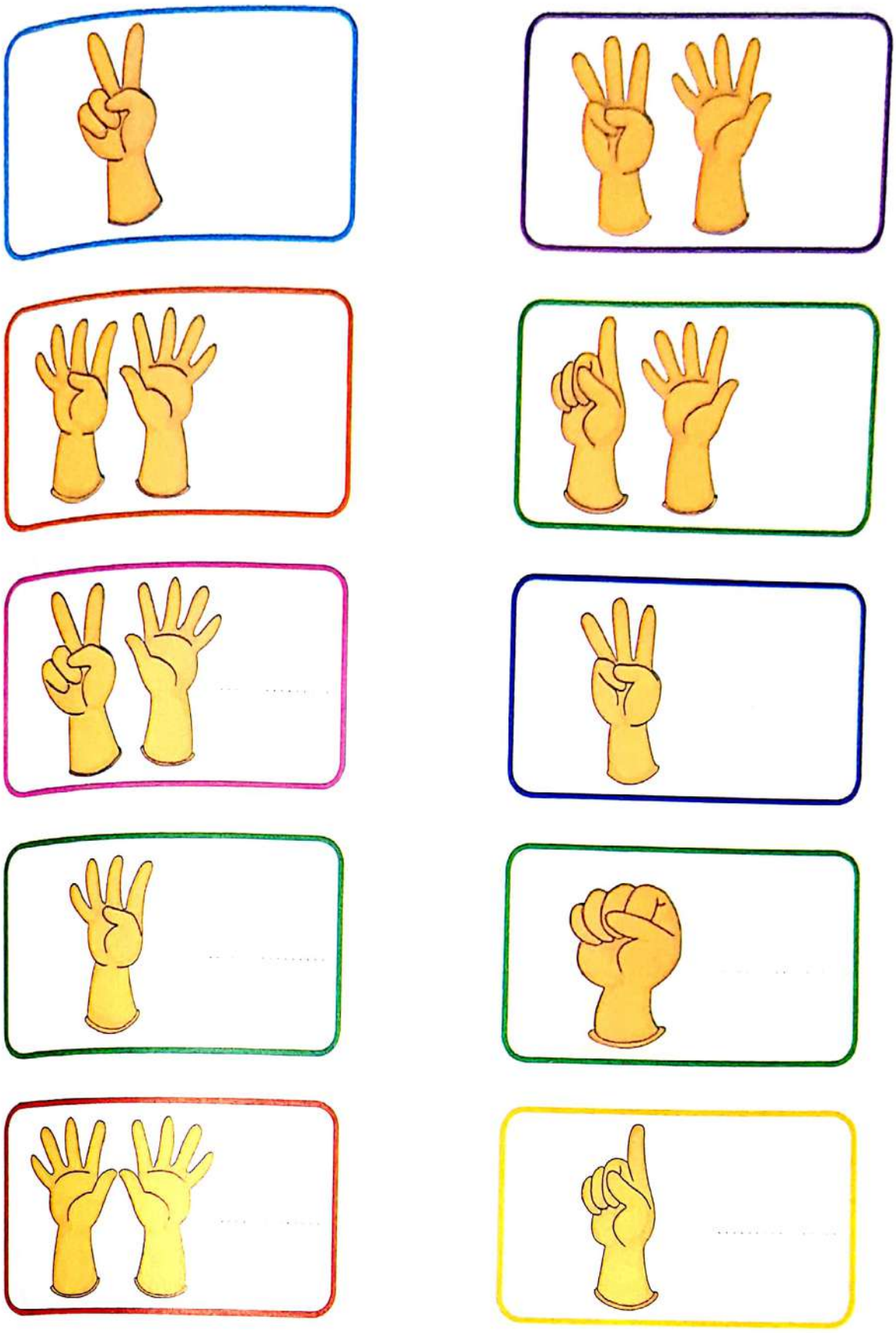

Count and Write the correct number .

مع تمنياتى بالنجاح والتفوق
مستر وليد المصرى
معلم خبير رياضيات
م: ٠١٢٢٩٤٧٦٩٤٨

الممسوحة ضوئيا بـ CamScanner

Match each set with the correct number.

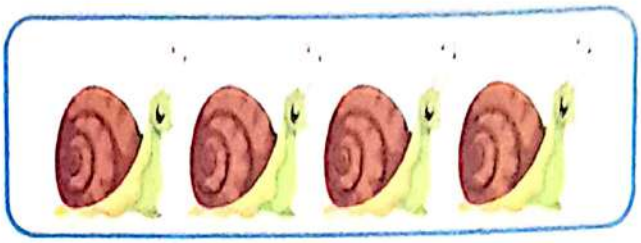

5

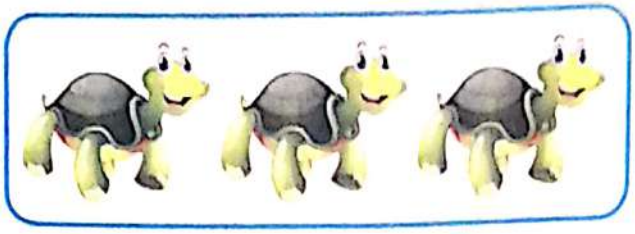

1

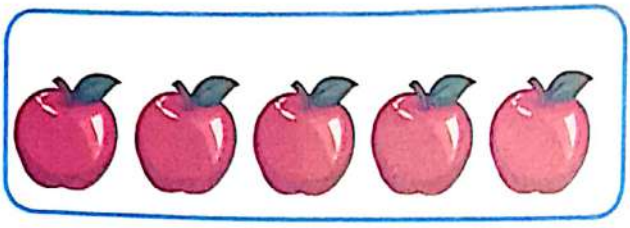

4

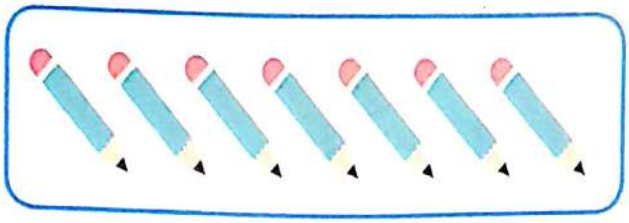

2

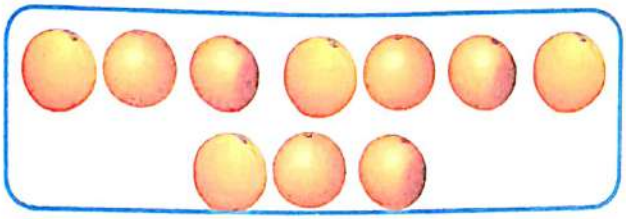

7

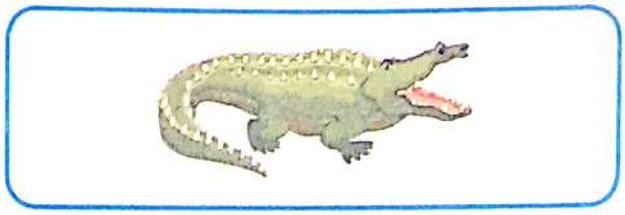

3

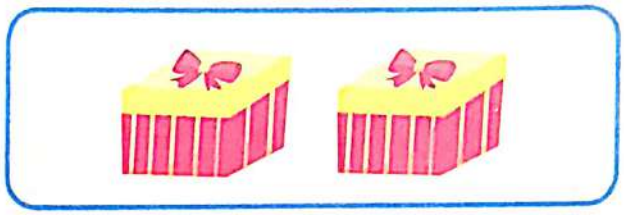

10

مع تمنياتى بالنجاح والتفوق
مستر وليد المصرى
معلم خبير رياضيات
م : ٠١٢٢٩٤٧٦٩٤٨

الممسوحة ضوئيا بـ CamScanner

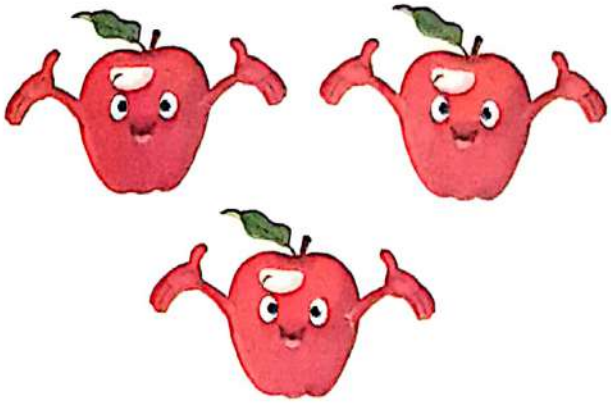

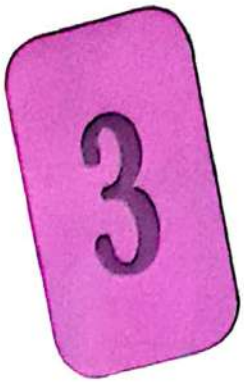

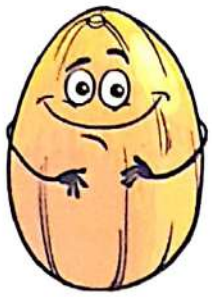

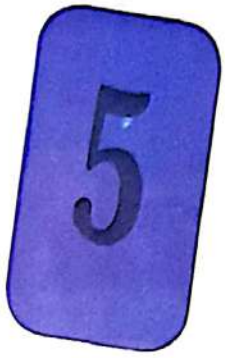

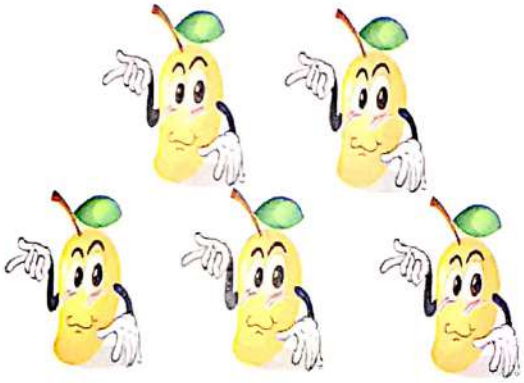

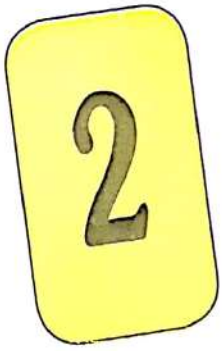

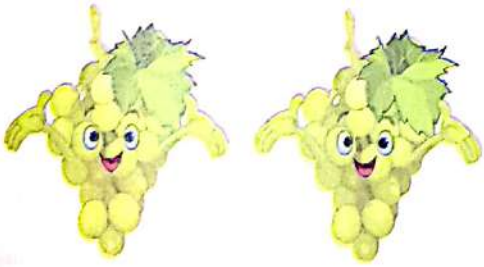

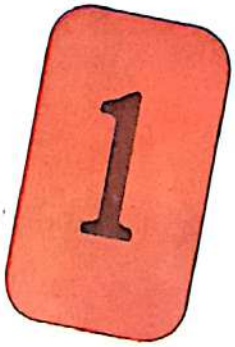

Count each food item then match it to the number .

مع تمنياتى بالنجاح والتفوق
مستر وليد المصرى
معلم خبير رياضيات
م : ٠١٢٢٩٤٧٦٩٤٨

الممسوحة ضوئيا بـ CamScanner

Count and Circle the right number .

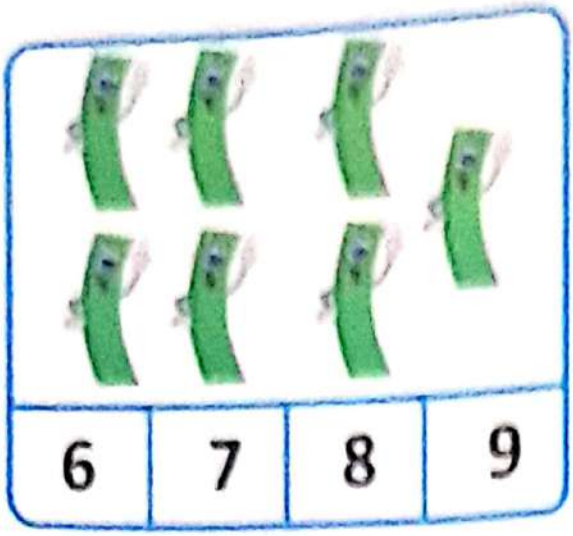

6	7	8	9

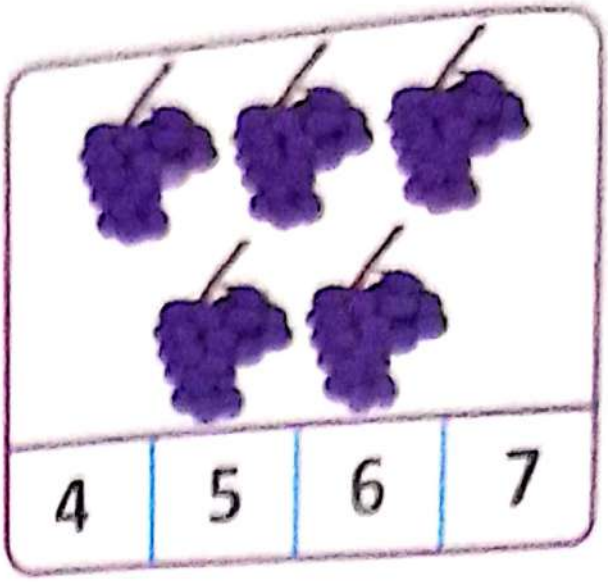

4	5	6	7

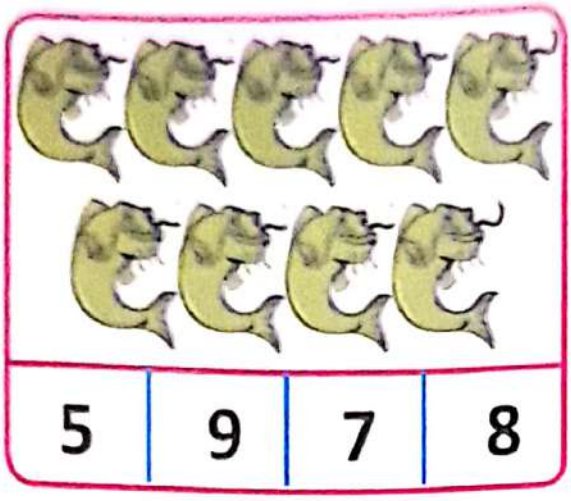

5	9	7	8

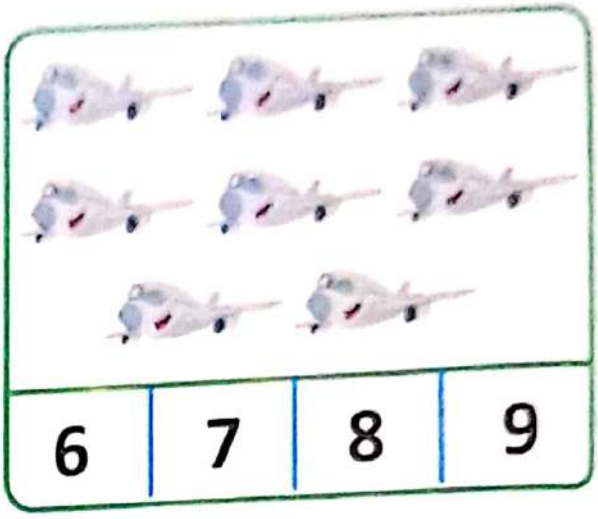

6	7	8	9

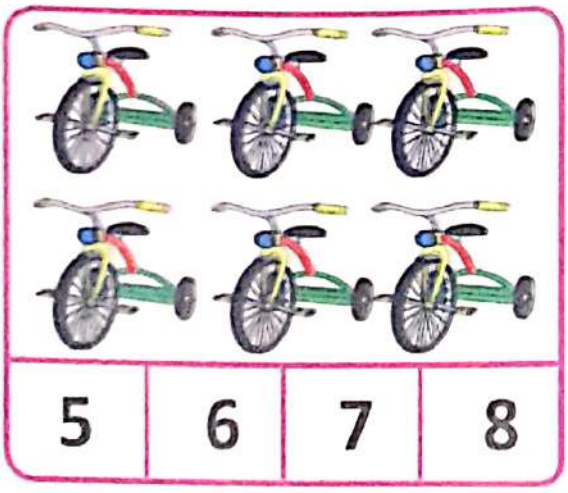

5	6	7	8

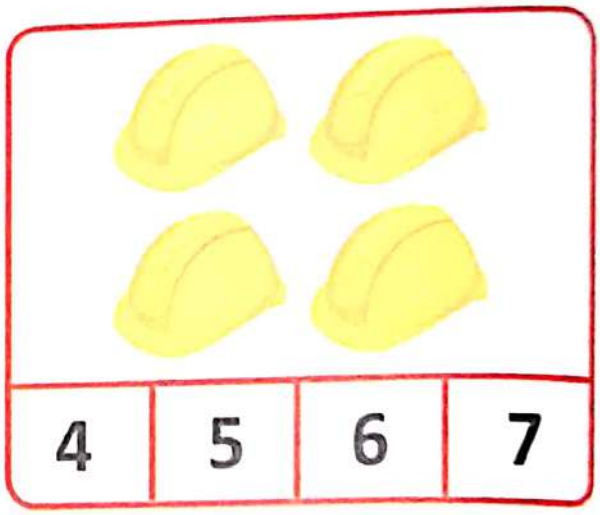

4	5	6	7

مع تمنياتي بالنجاح والتفوق
مستر وليد المصري
معلم صح رياضيات
م: ٠١٢٢٩٤٧٦٩٤٨

الممسوحة ضوئيا بـ CamScanner

Count and Write the correct number .

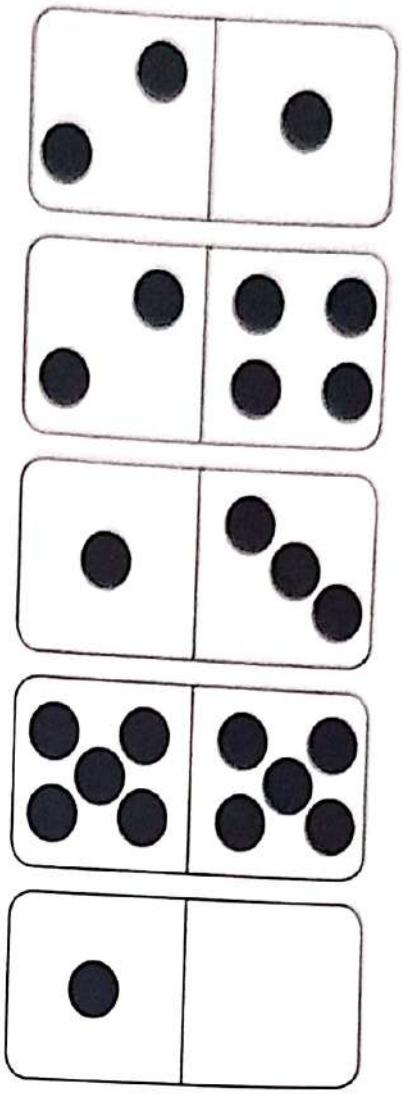

Complete.

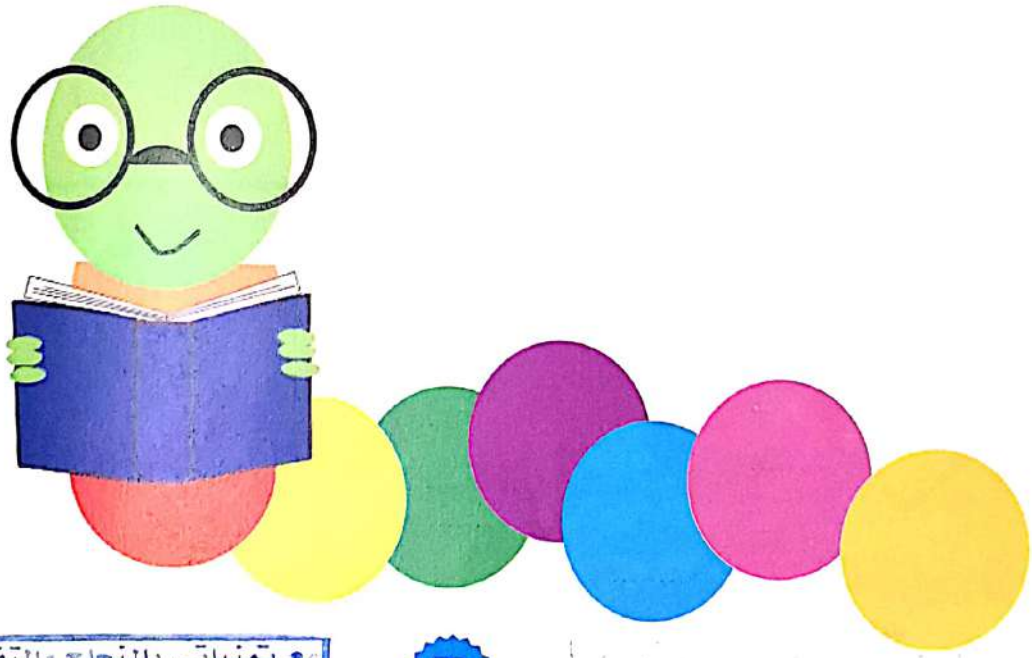

مع تمنياتى بالنجاح والتفوق
مستر وليد المصرى
معلم خبير رياضيات
م : ٠١٢٢٩٤٧٦٩٤٨

الممسوحة ضوئيا بـ CamScanner

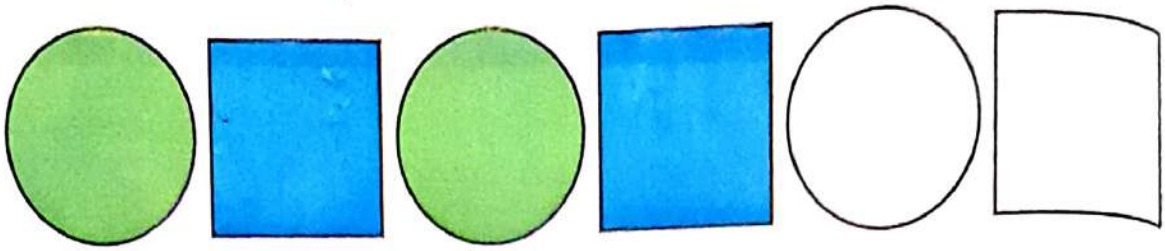

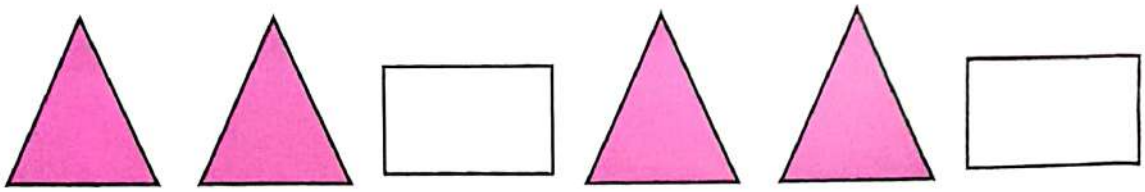

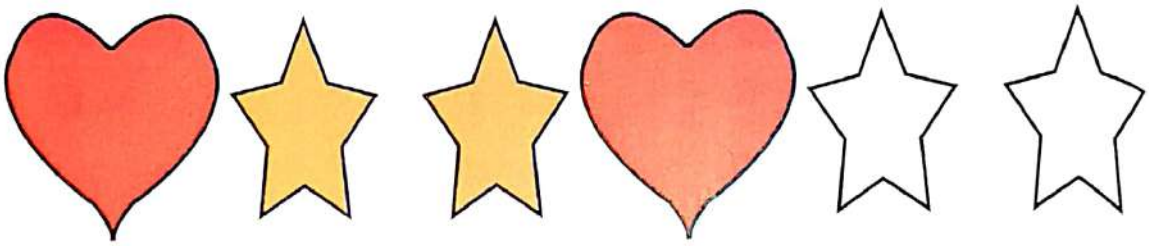

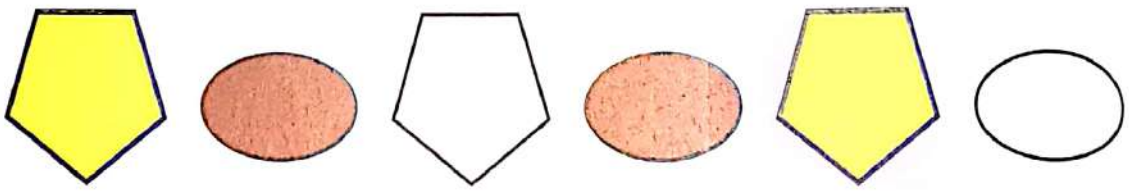

Color the next shape with the correct to complete the pattern.

مع تمنياتى بالنجاح والتفوق
مستر وليد المصرى
معلم خبير رياضيات
م : ٠١٢٢٩٤٧٦٩٤٨

الممسوحة ضوئيا بـ CamScanner

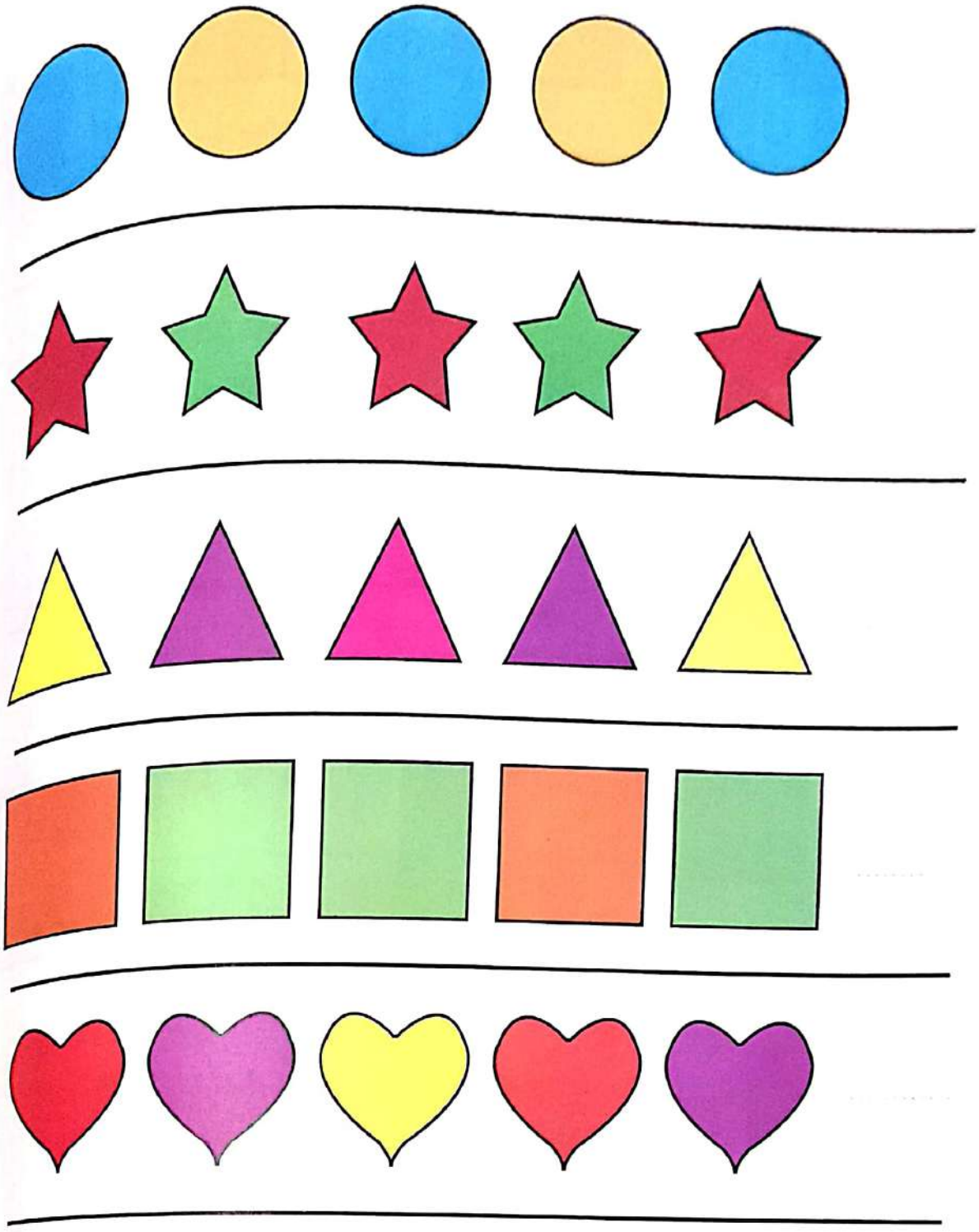

Color the next shape with the correct color to complete the pattern.

مع تمنياتى بالنجاح والتفوق
مستر وليد المصرى
معلم خبير رياضيات
م : ٠١٢٢٩٤٧٦٩٤٨

الممسوحة ضوئيا بـ CamScanner

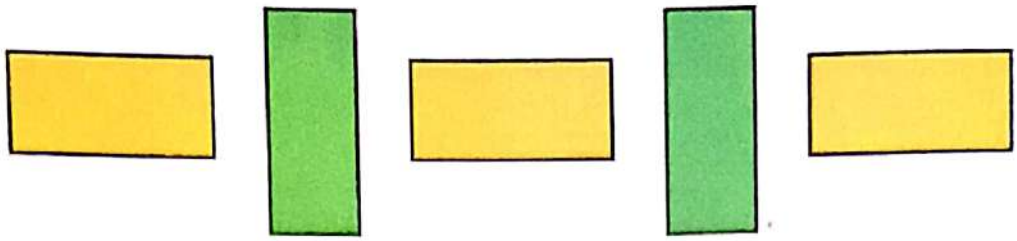

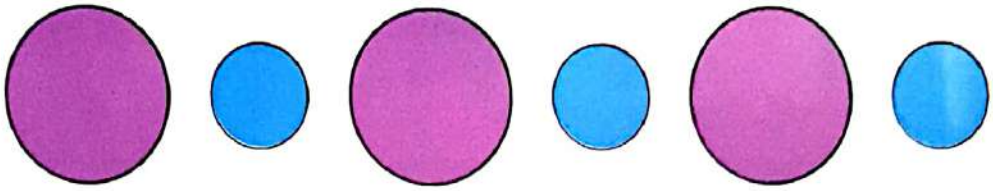

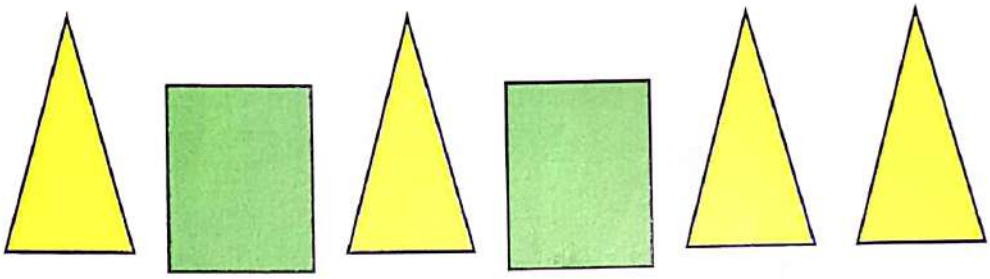

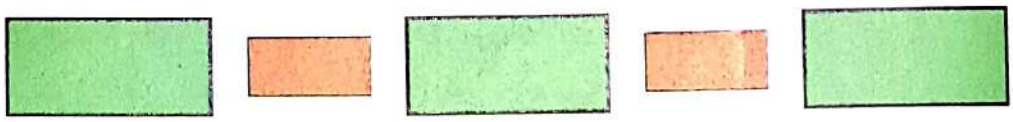

Draw the next shape in the pattern then color it with the suitable color to complete the pattern.

مع تمنياتي بالنجاح والتفوق
مستر وليد المصري
معلم خبير رياضيات
م : ٠١٢٢٩٤٧٦٩٤٨

الممسوحة ضوئيا بـ CamScanner

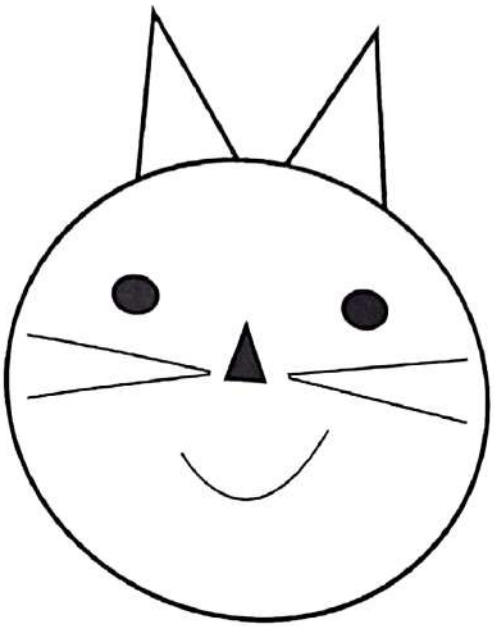

In front of you a picture of a cat using the four shapes
,Can you create your own picture using the four shapes .

مع تمنياتى بالنجاح والتفوق
مستر وليد المصرى
معلم خبير رياضيات
م : ٠١٢٢٩٤٧٦٩٤٨

الممسوحة ضوئيا بـ CamScanner

Write the number again then draw according to the number shown in each box .

6 Smiley face

4 Apples

8 Clouds

مع تمنياتي بالنجاح والتفوق
مستر وليد المصري
معلم خبير رياضيات
م : ٠١٢٢٩٤٧٦٩٤٨

الممسوحة ضوئيا بـ CamScanner

Chapter 5

Count and Choose the correct answer as in the example.

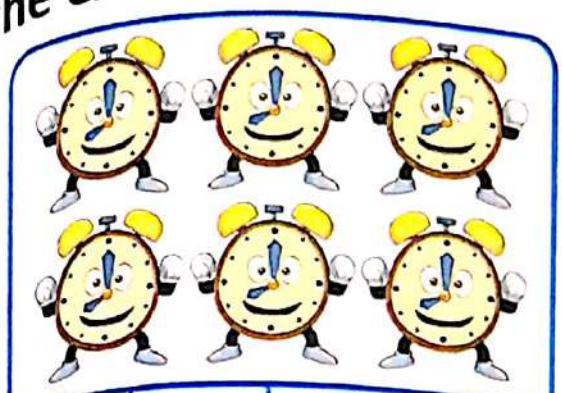

4	5	(6)	7

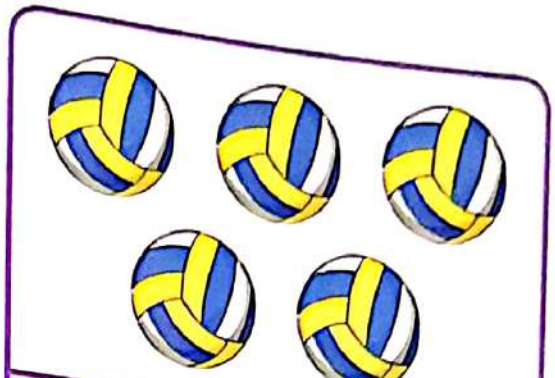

4	5	6	7

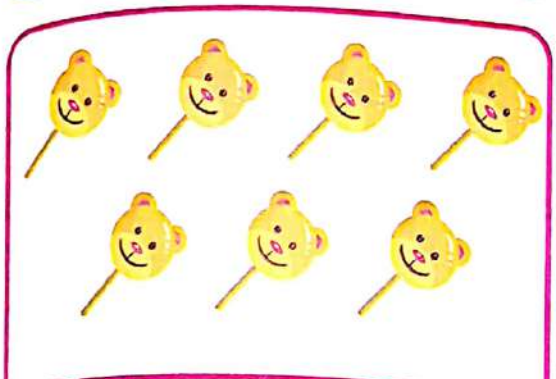

8	7	6	5

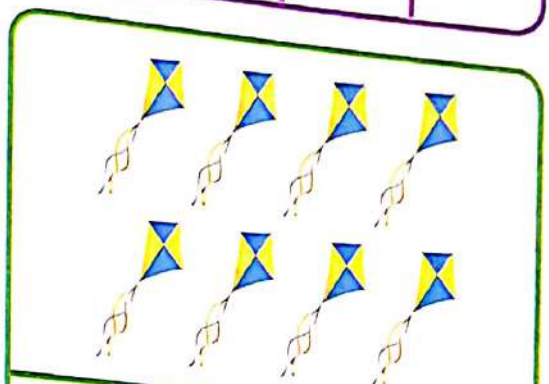

5	6	7	8

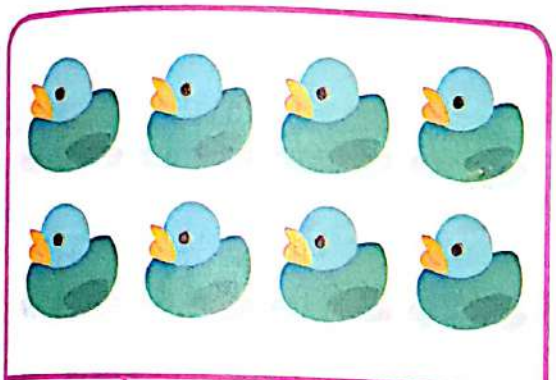

6	7	8	9

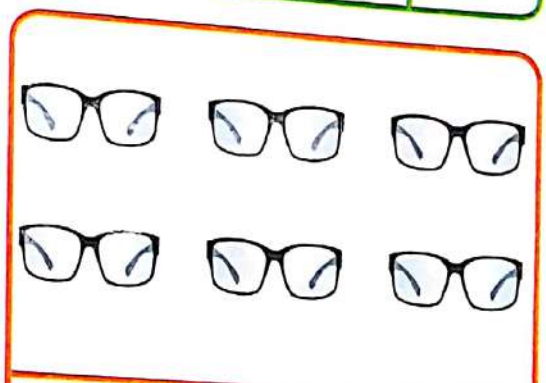

6	7	8	9

مع تمنياتي بالنجاح والتفوق
مستر وليد المصري
معلم خبير رياضيات
م : ٠١٢٢٩٤٧٦٩٤٨

الممسوحة ضوئيا بـ CamScanner

What is the total number?

4 + 4 = ☐

5 + 1 = ☐

2 + 5 = ☐

3 + 2 = ☐

مع تمنياتي بالنجاح والتفوق
مستر وليد المصري
معلم خبير رياضيات
م : ٠١٢٢٩٤٧٦٩٤٨

الممسوحة ضوئيا بـ CamScanner

Find the sum of fruits in each row.

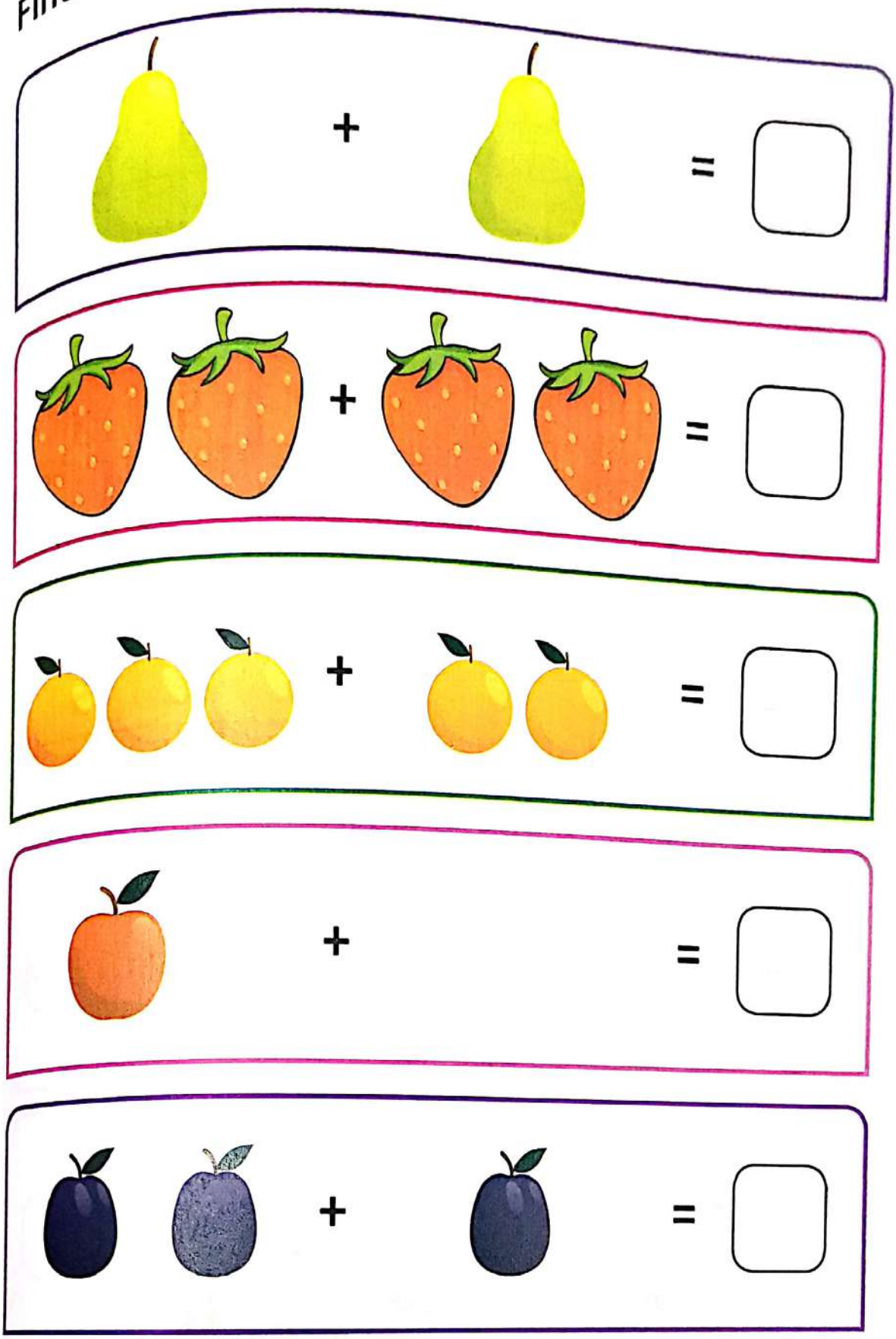

مع تمنياتى بالنجاح والتفوق
مستر وليد المصرى
معلم خبير رياضيات
م : ٠١٢٢٩٤٧٦٩٤٨

الممسوحة ضوئيا بـ CamScanner

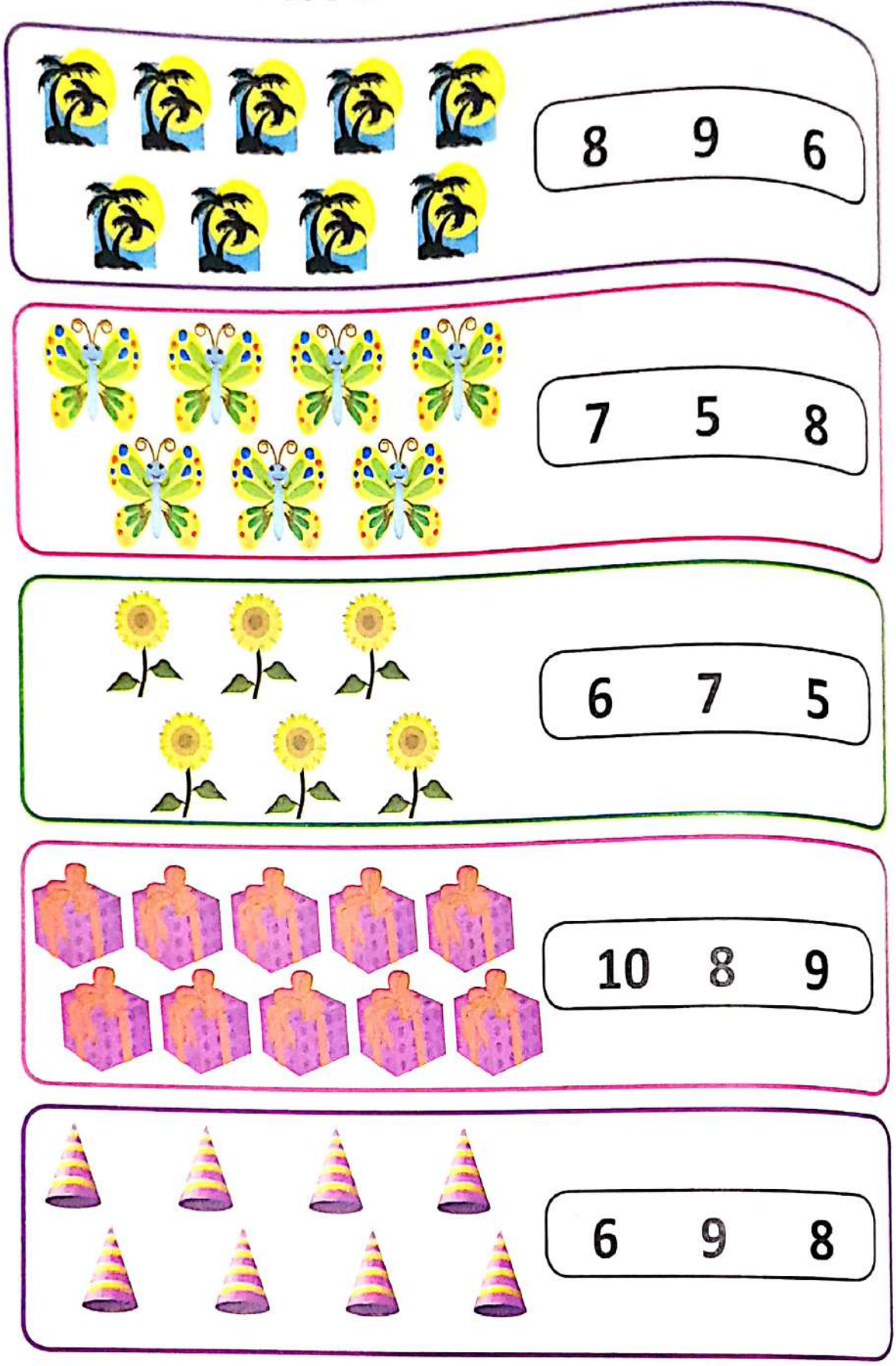

Count and Choose the correct answer.

مع تمنياتي بالنجاح والتفوق
مستر وليد المصري
معلم خبير رياضيات
م: ٠١٢٢٩٤٧٦٩٤٨

الممسوحة ضوئيا بـ CamScanner

Put (✓) inside the square that is equal to number 5.

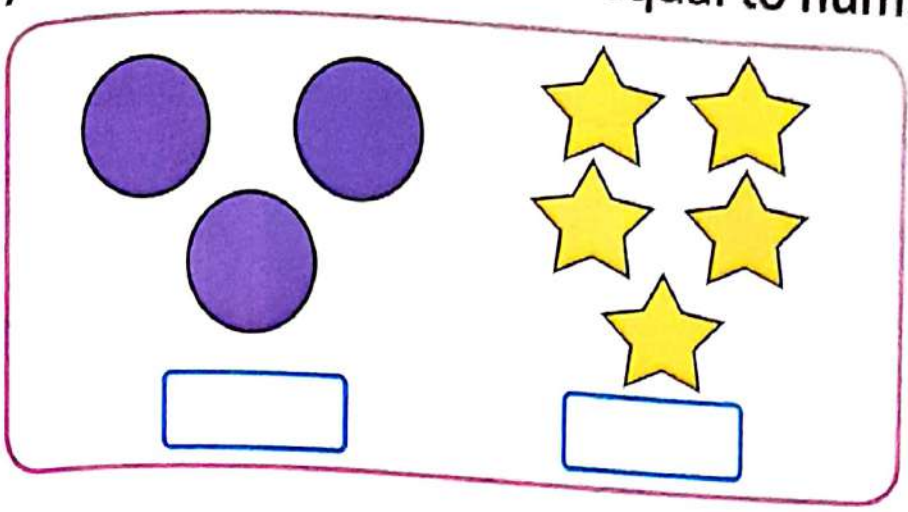

Put (✓) inside the square that is equal to number 3.

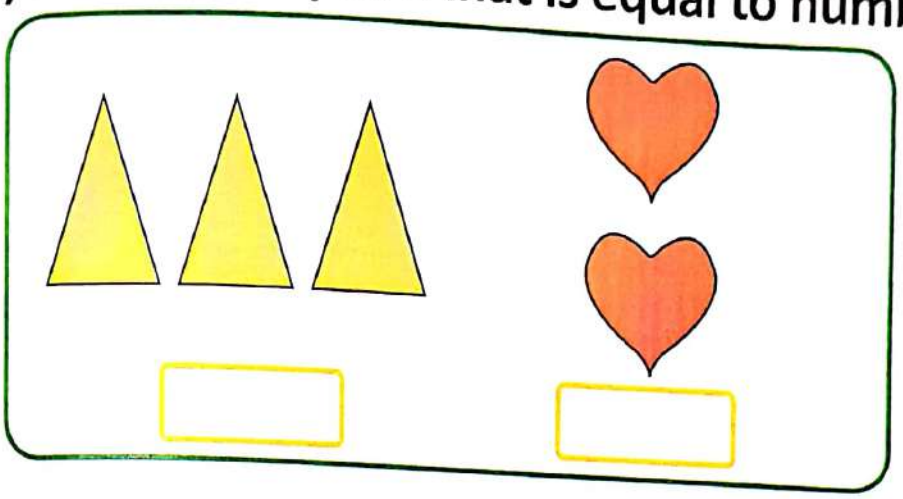

Put (✓) inside the square that is equal to number 8.

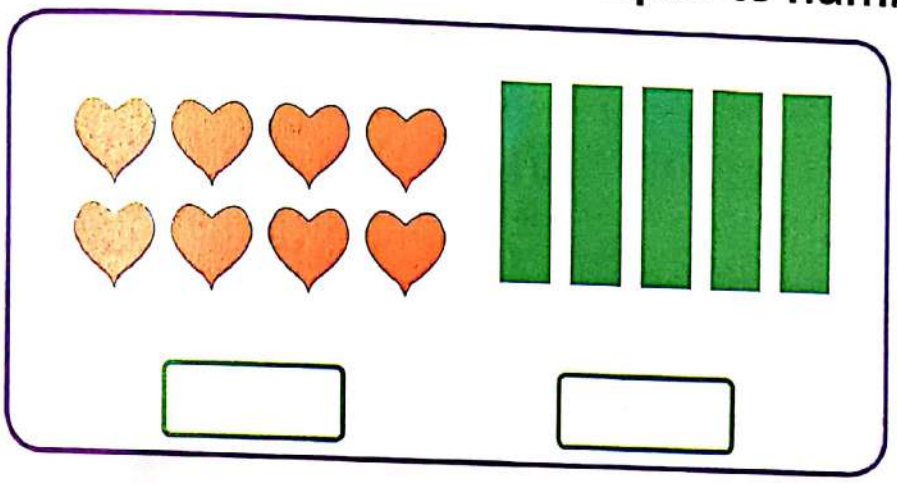

مع تمنياتى بالنجاح والتفوق
مستر وليد المصرى
معلم خبير رياضيات
م: ٠١٢٢٩٤٧٦٩٤٨

الممسوحة ضوئيا بـ CamScanner

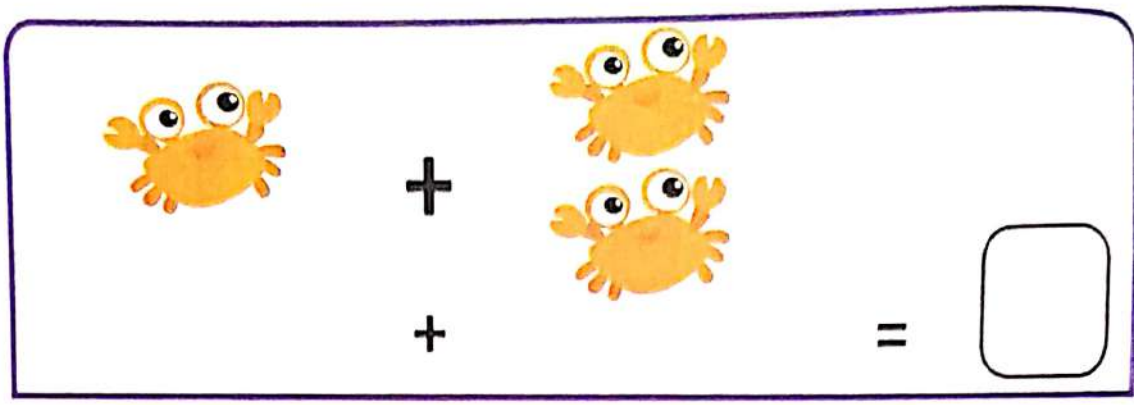

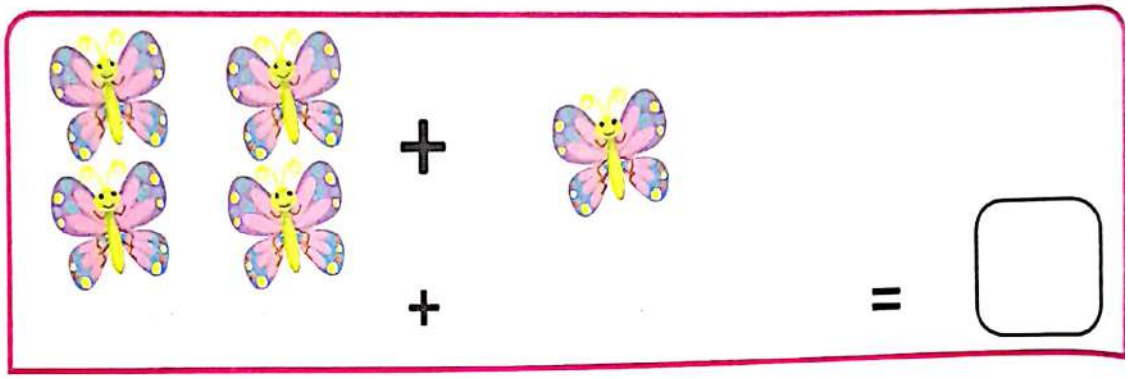

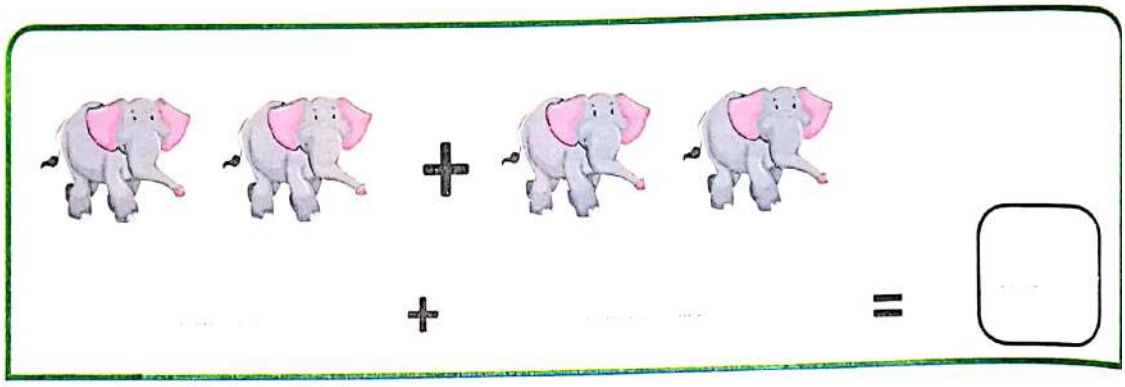

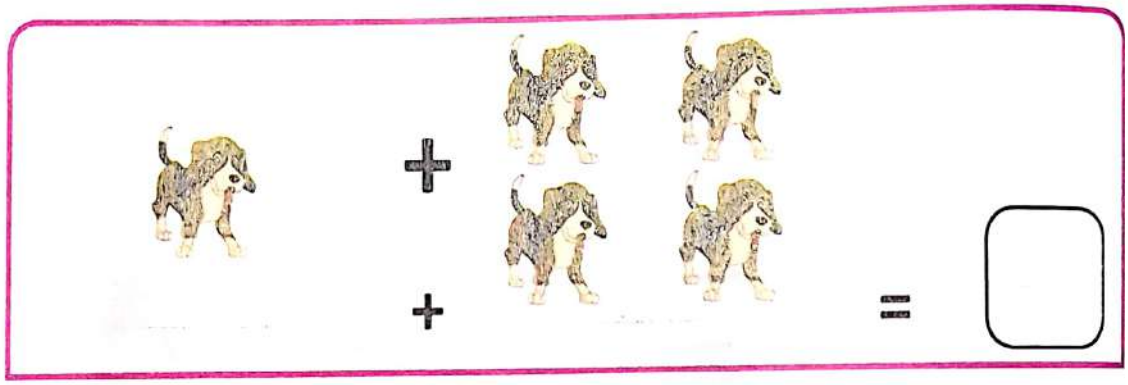

Count & Write the addition sentence & Find the answer .

مع تمنياتى بالنجاح والتفوق
مستر وليد المصرى
معلم خبير رياضيات
م : ٠١٢٣٩٤٧٦٩٤٨

الممسوحة ضوئيا بـ CamScanner

Put (✓) inside the square that is smaller than number 3.

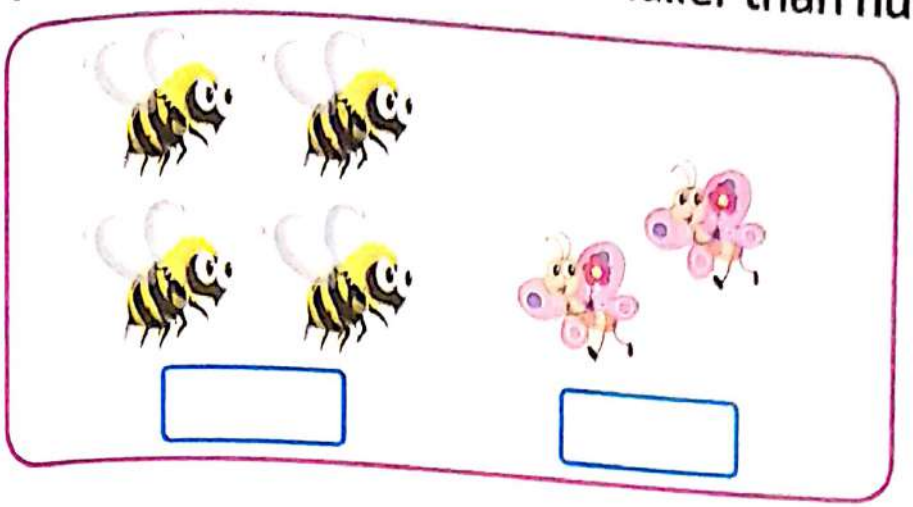

Put (✓) inside the square that is equal to number 0.

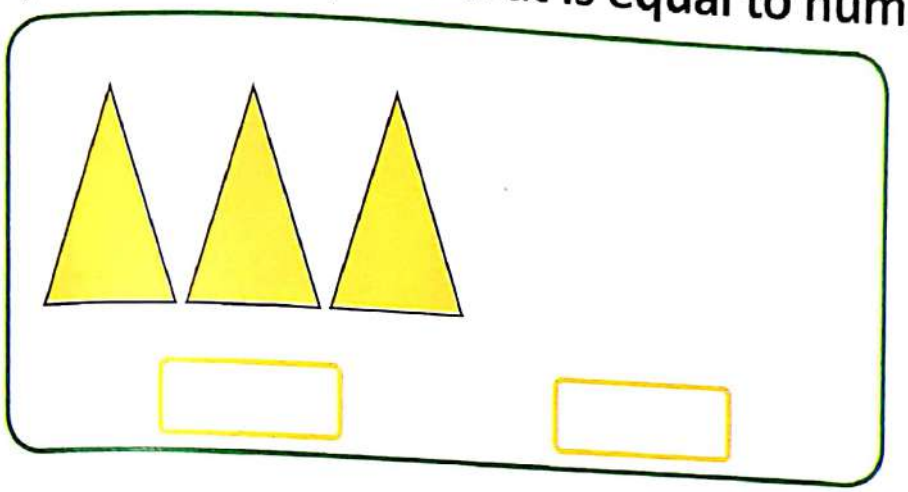

Put (✓) inside the square that is smaller than number 5.

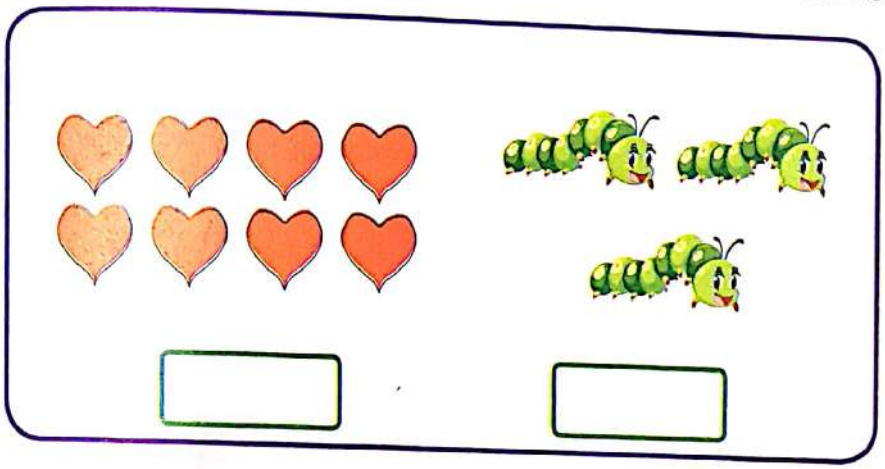

مع تمنياتي بالنجاح والتفوق
مستر وليد المصري
معلم خبير رياضيات
م: ٠١٢٢٩٤٧٦٩٤٨

الممسوحة ضوئيا بـ CamScanner

Put (✓) inside the square that is greater than number

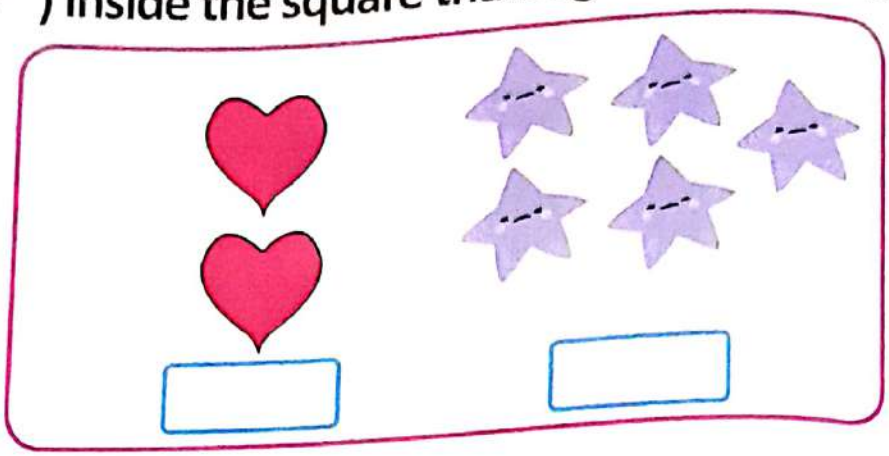

Put (✓) inside the square that is smaller than number

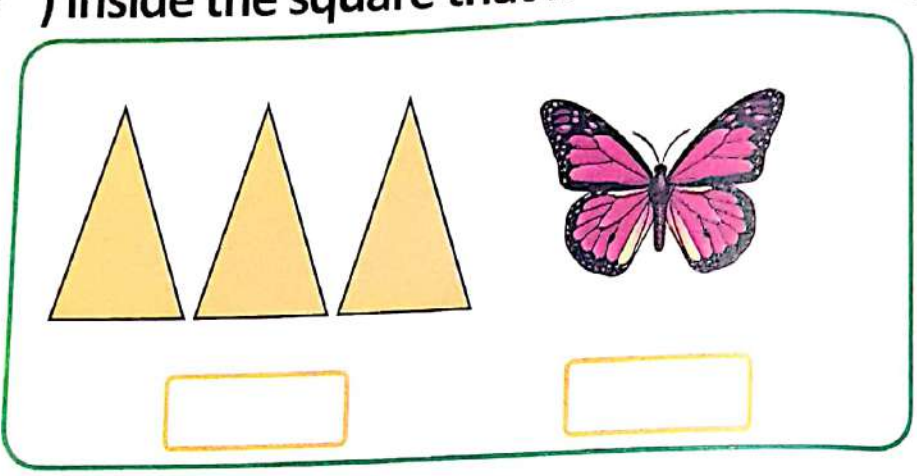

Put (✓) inside the square that is greater than numbe

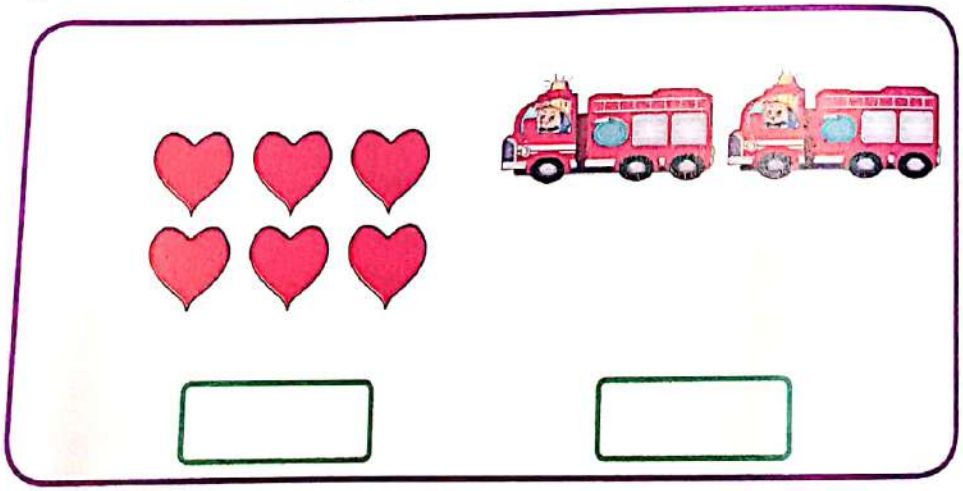

مع تمنياتى بالنجاح والتفوق
مستر وليد المصرى
معلم خبير رياضيات
م: ٠١٢٢٩٤٧٦٩٤٨

الممسوحة ضوئيا بـ CamScanner

Count and Write the number in each box.

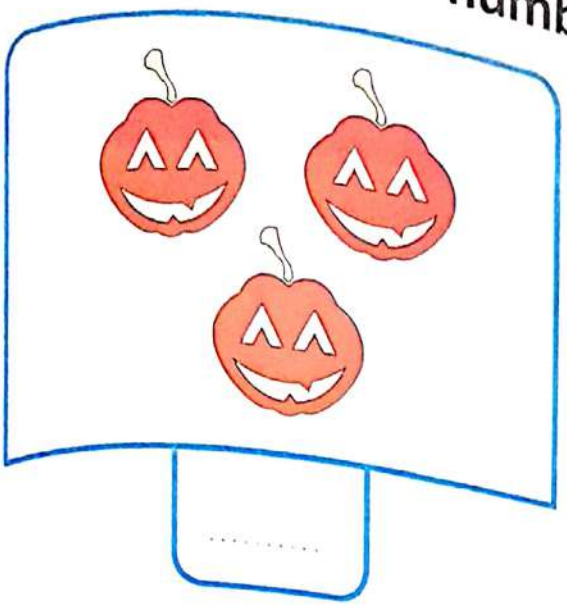

.....

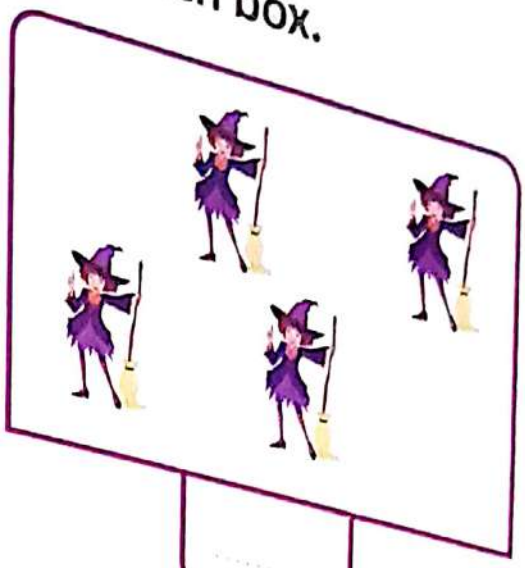

.....

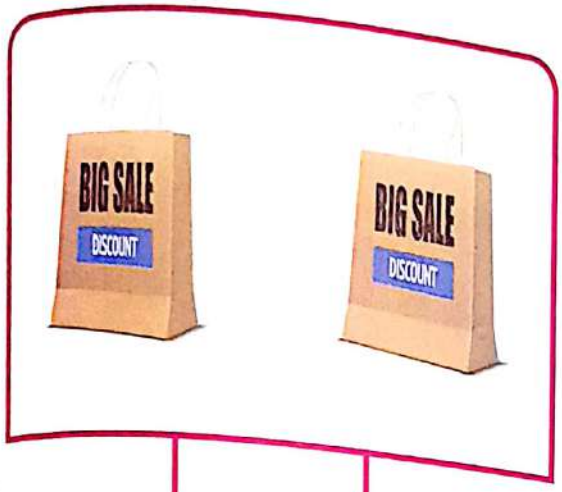

.....

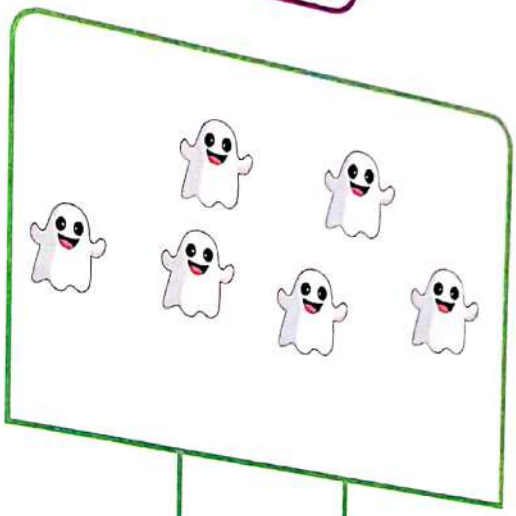

.....

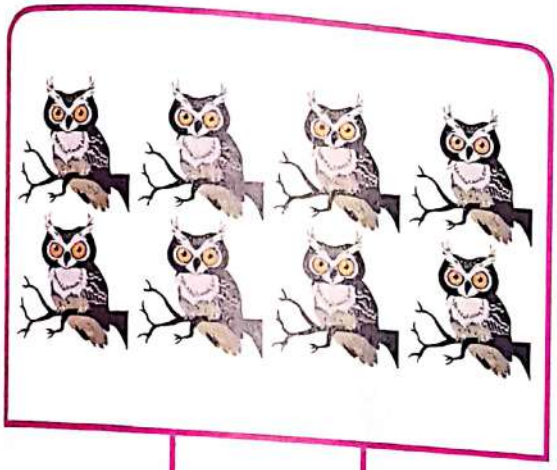

.....

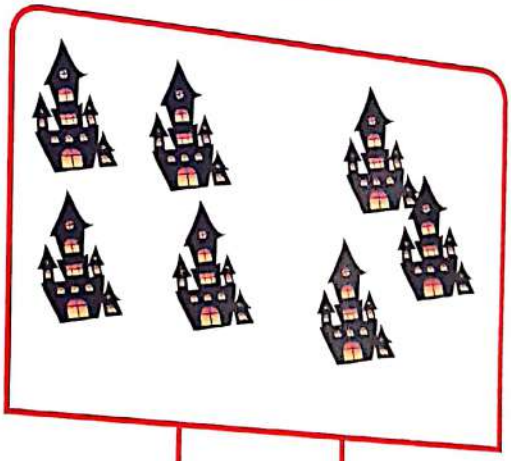

.....

مع تمنياتى بالنجاح والتفوق
مستر وليد المصرى
معلم خبير رياضيات
م : ٠١٢٢٩٤٧٦٩٤٨

الممسوحة ضوئيا بـ CamScanner

Draw additional objects to make equal sets.

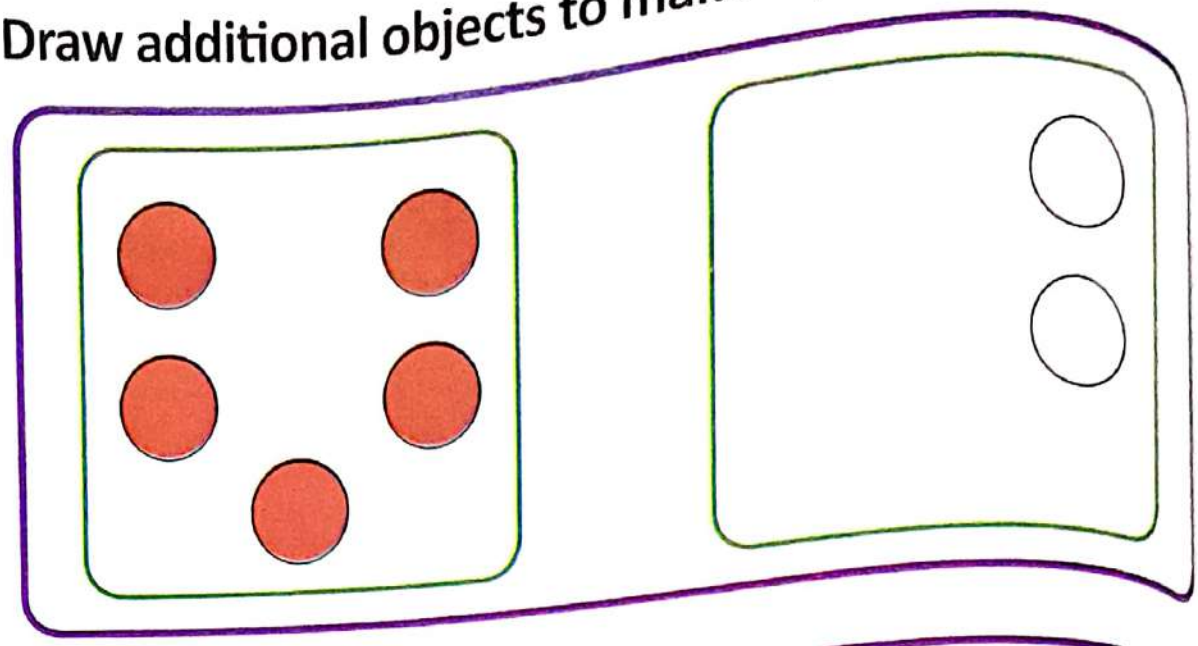

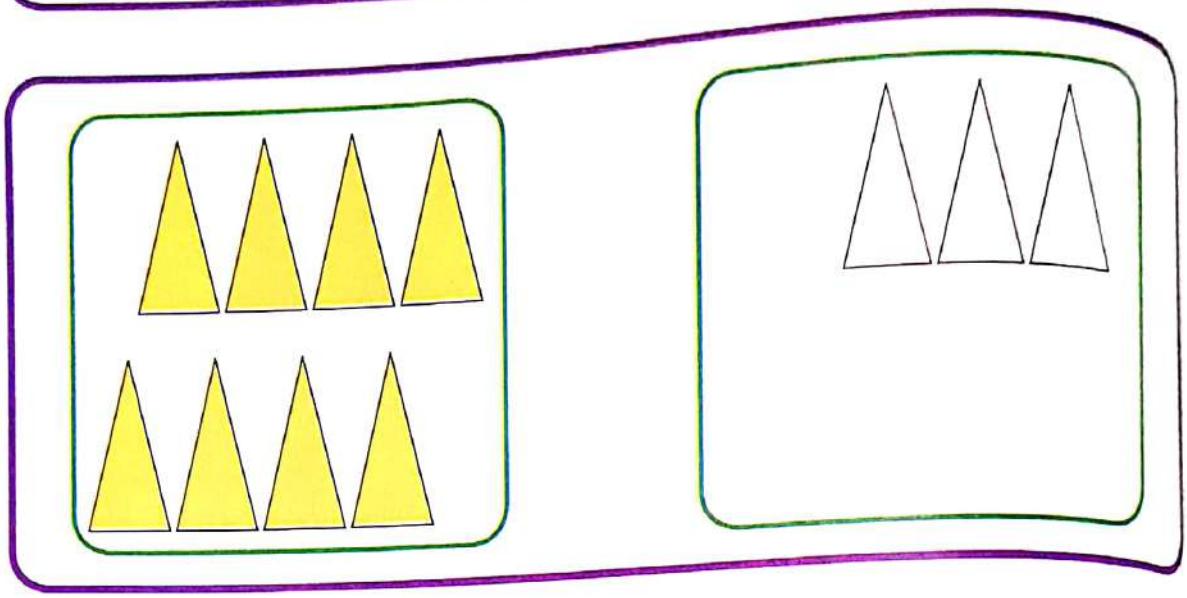

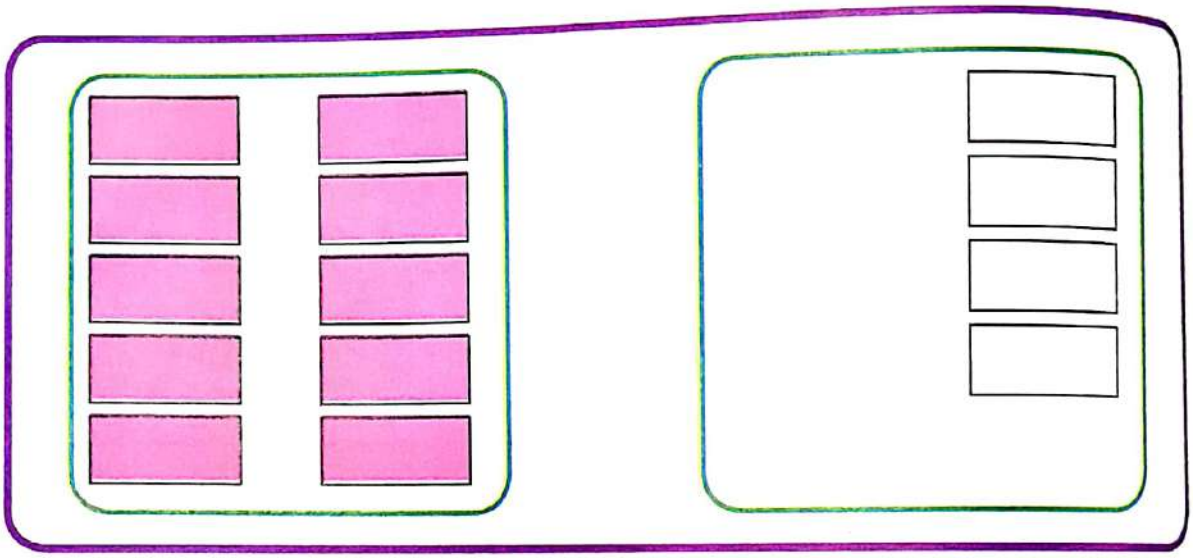

مع تمنياتى بالنجاح والتفوق
مستر وليد المصرى
معلم خبير رياضيات
م : ٠١٢٢٩٤٧٦٩٤٨

الممسوحة ضوئيا بـ CamScanner

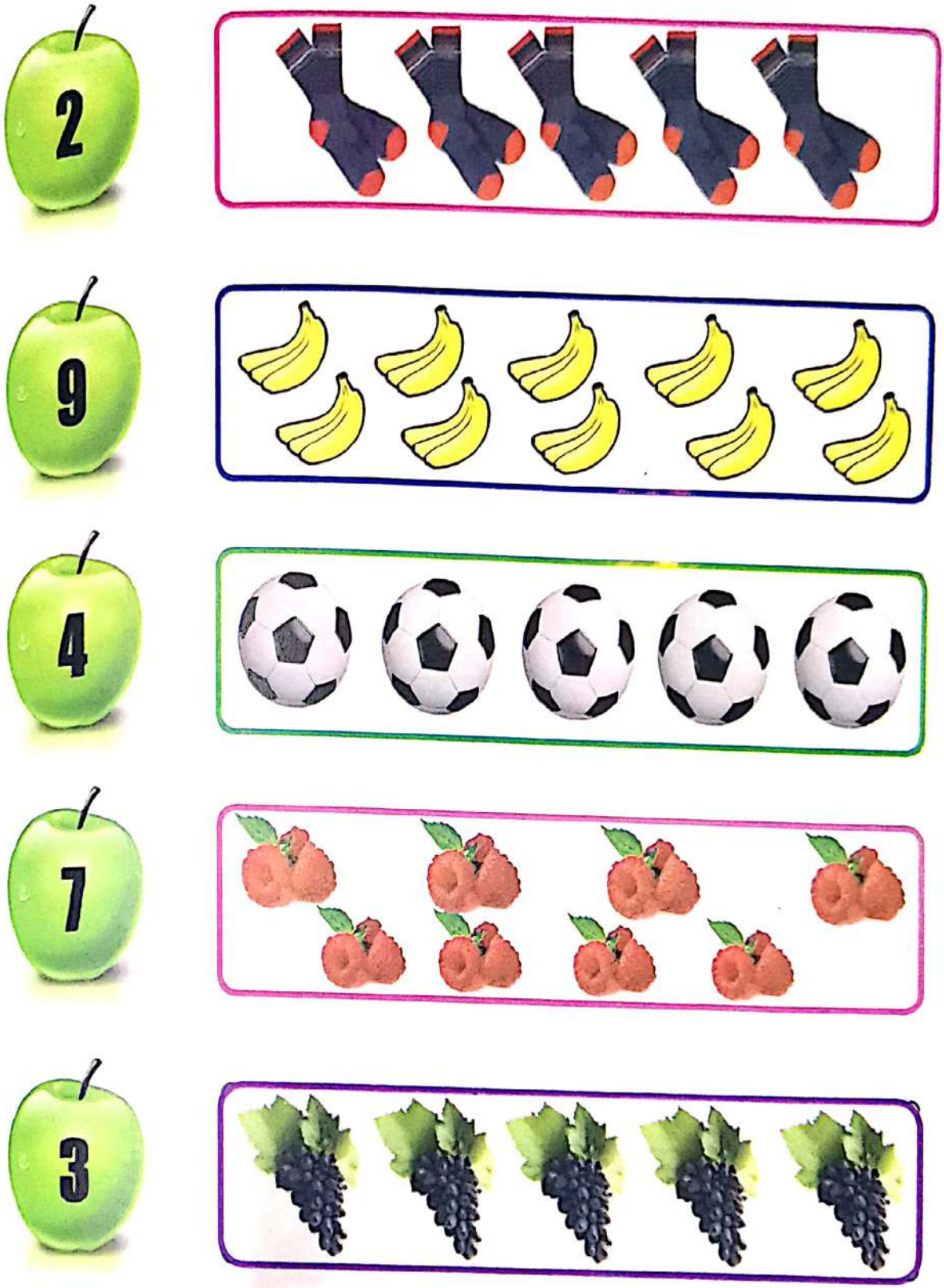

Circle the number of objects according to the number shown on each apple .

مع تمنياتى بالنجاح والتفوق
مستر وليد المصرى
معلم خبير رياضيات
د: ٠١٢٢٩٤٧٦٩٤٨

الممسوحة ضوئيا بـ CamScanner

Chapter 6

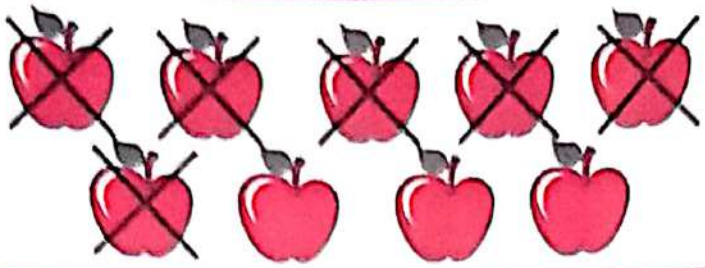

Subtract and Write the correct answer.

9 - 6 =

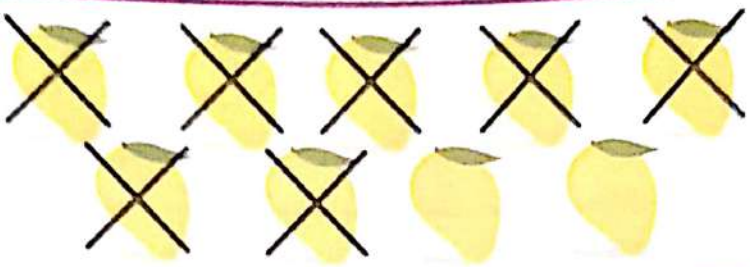

9 - 7 =

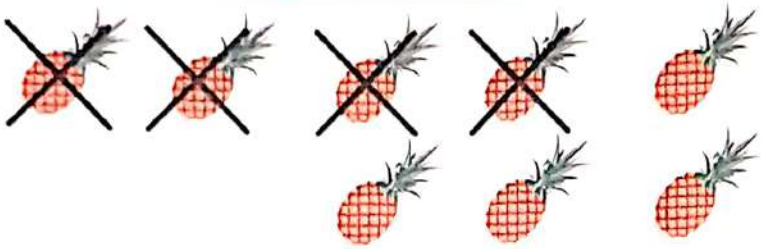

8 - 4 =

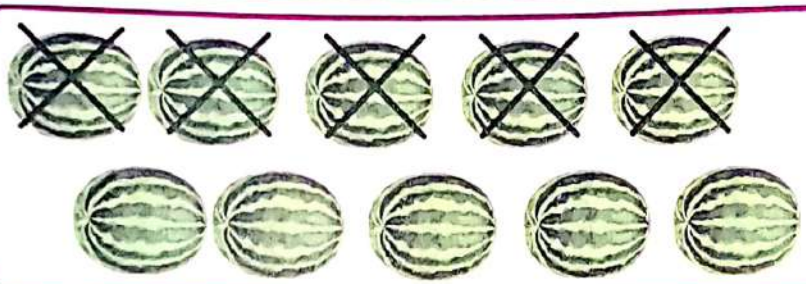

10 - 5 =

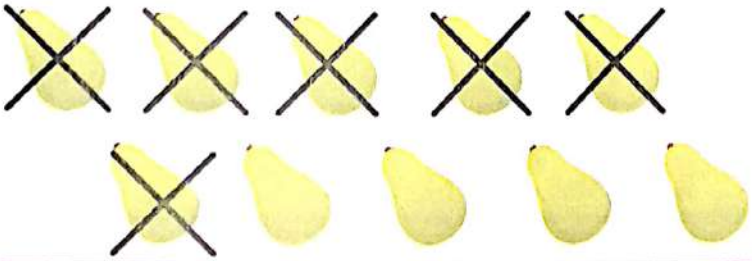

9 - 5 =

مع تمنياتى بالنجاح والتفوق
مستر وليد المصرى
معلم خبير رياضيات
م : ٠١٢٢٩٤٧٦٩٤٨

الممسوحة ضوئيا بـ CamScanner

Subtract and Write the correct answer.

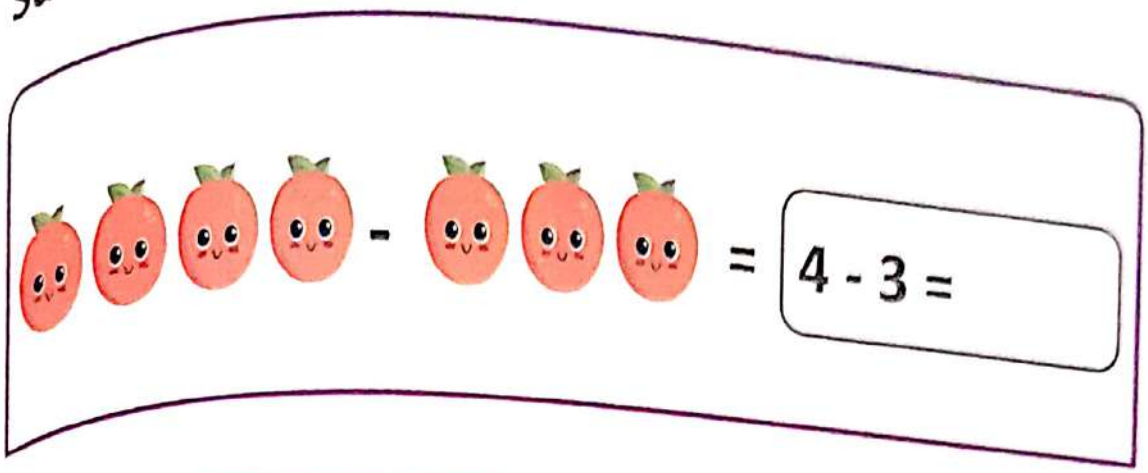

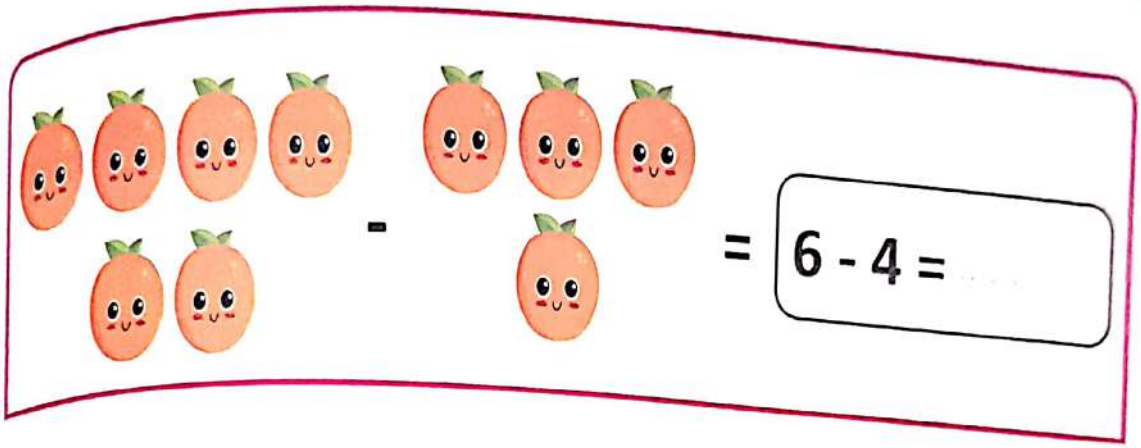

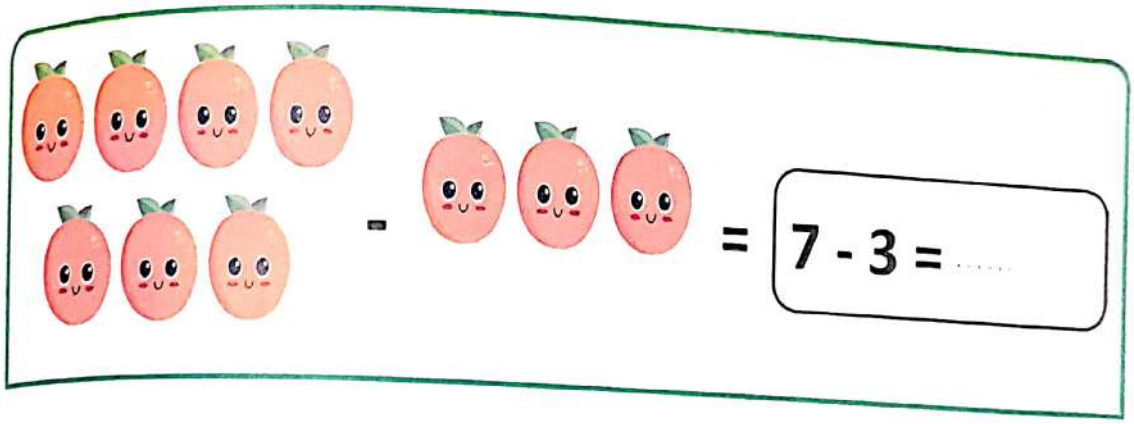

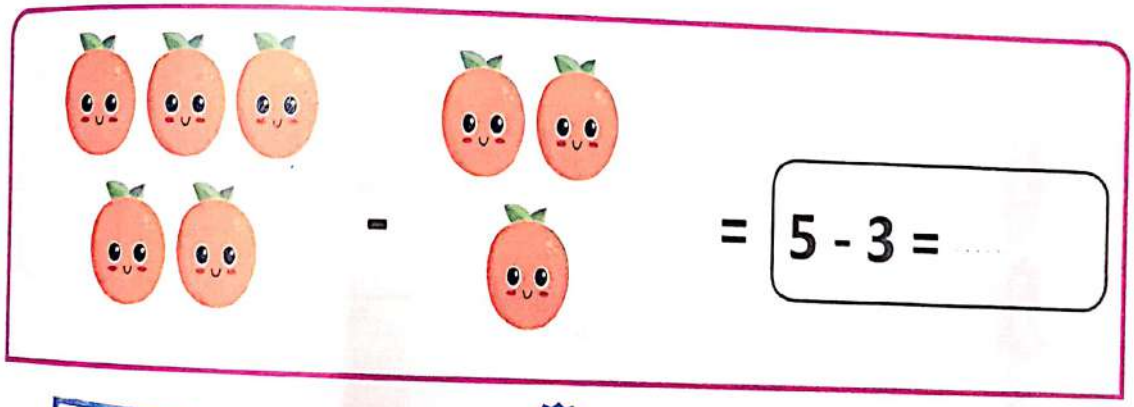

مع تمنياتى بالنجاح والتفوق
مستر وليد المصرى
معلم خبير رياضيات
م : ٠١٢٢٩٤٧٦٩٤٨

الممسوحة ضوئيا بـ CamScanner

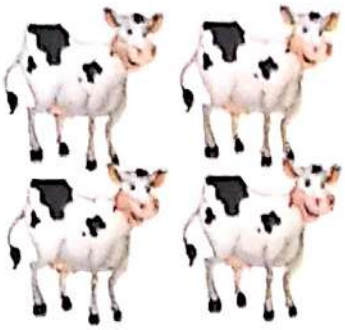

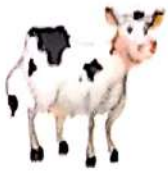

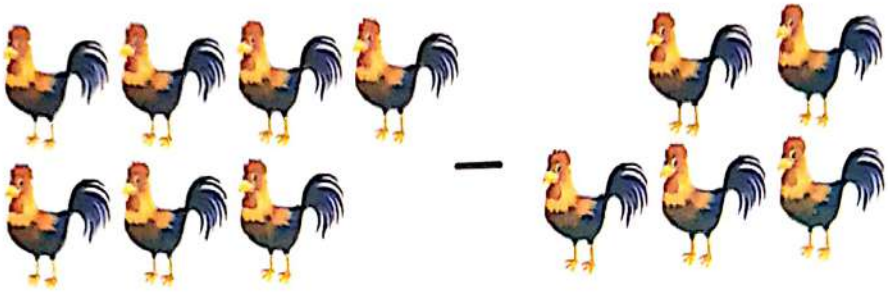

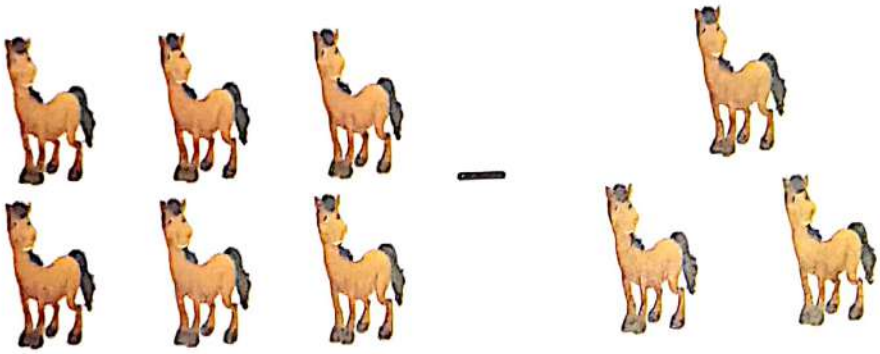

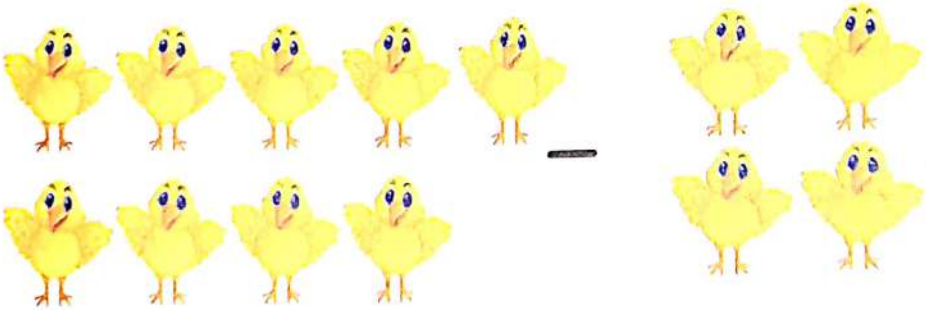

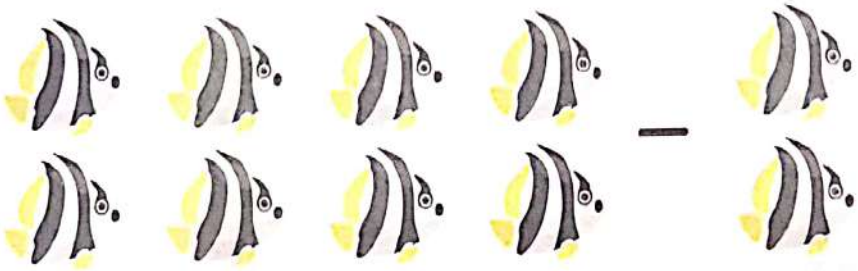

Subtract and Write the correct answer.

مع تمنياتي بالنجاح والتفوق
مستر وليد المصري
معلم خبير رياضيات
م : ٠١٢٢٩٤٧٦٩٤٨

الممسوحة ضوئيا بـ CamScanner

Subtract and Write the correct answer.

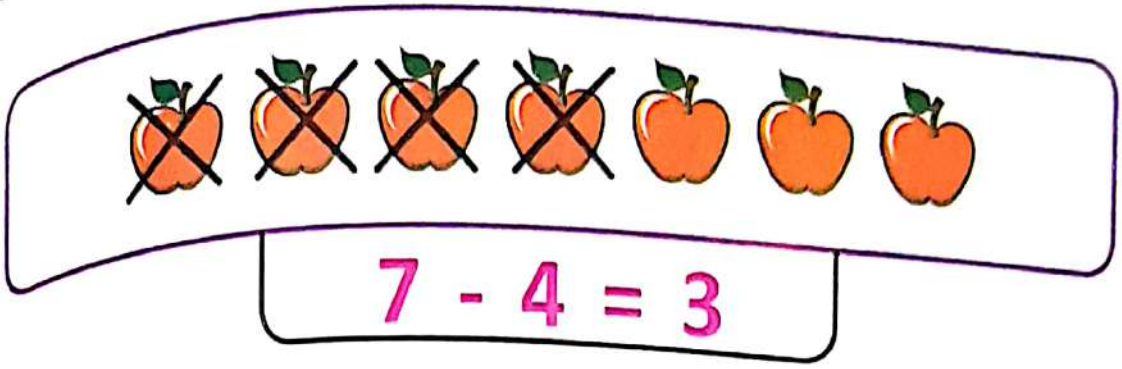

7 - 4 = 3

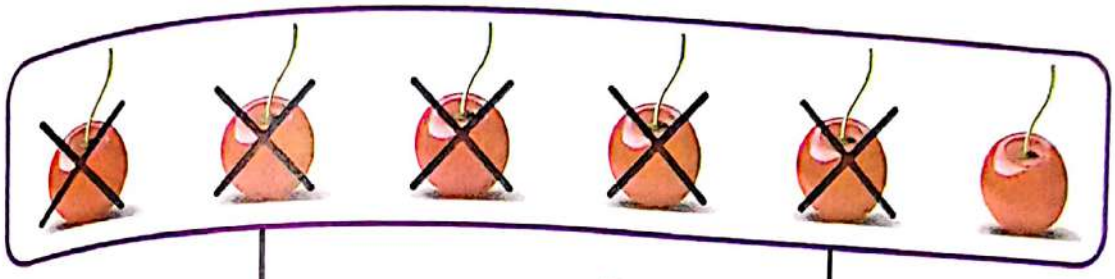

..... - ..... = ...

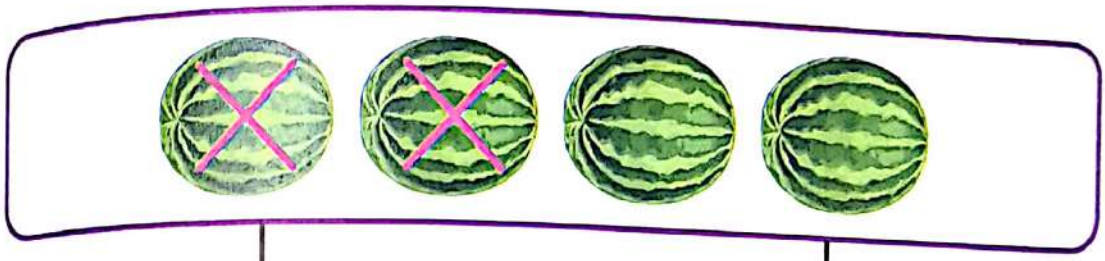

..... - ..... = ...

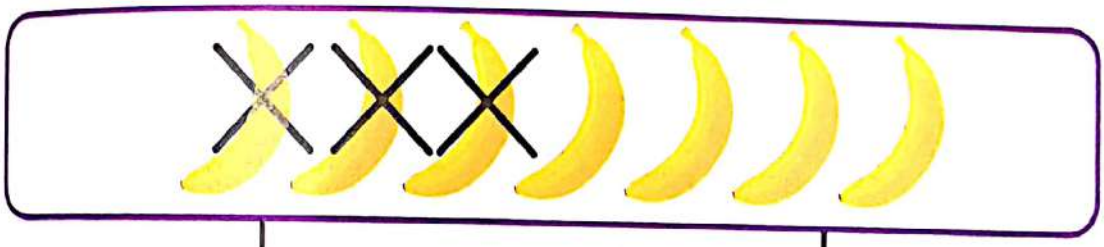

..... - ..... = ...

مع تمنياتى بالنجاح والتفوق
مستر وليد المصرى
معلم خبير رياضيات
م: ٠١٢٢٩٤٧٦٩٤٨

الممسوحة ضوئيا بـ CamScanner

Heavier than \ lighter than?

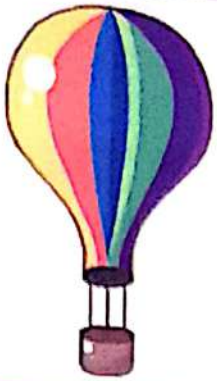

Circle the lighter object.

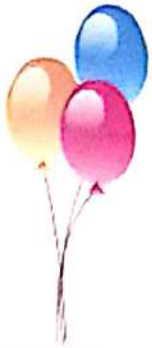

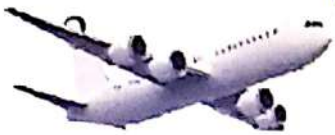

Circle the heavier object.

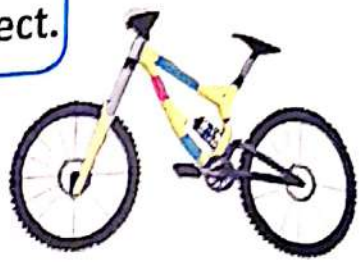

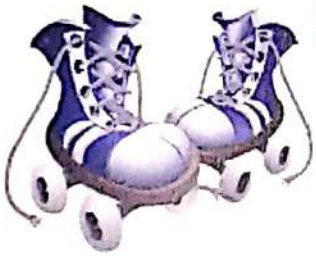

Circle the lighter object.

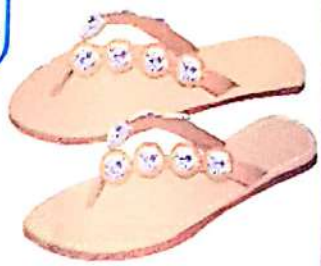

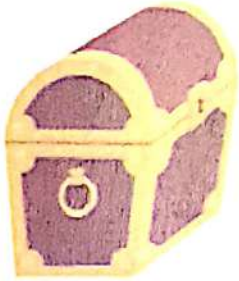

Circle the heavier object.

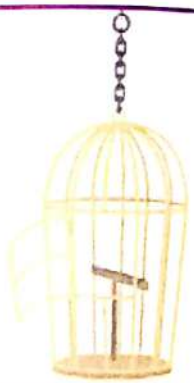

مع تمنياتي بالنجاح والتفوق
مستر وليد المصري
معلم خبير رياضيات
م : ٠١٢٢٩٤٧٦٩٤٨

الممسوحة ضوئيا بـ CamScanner

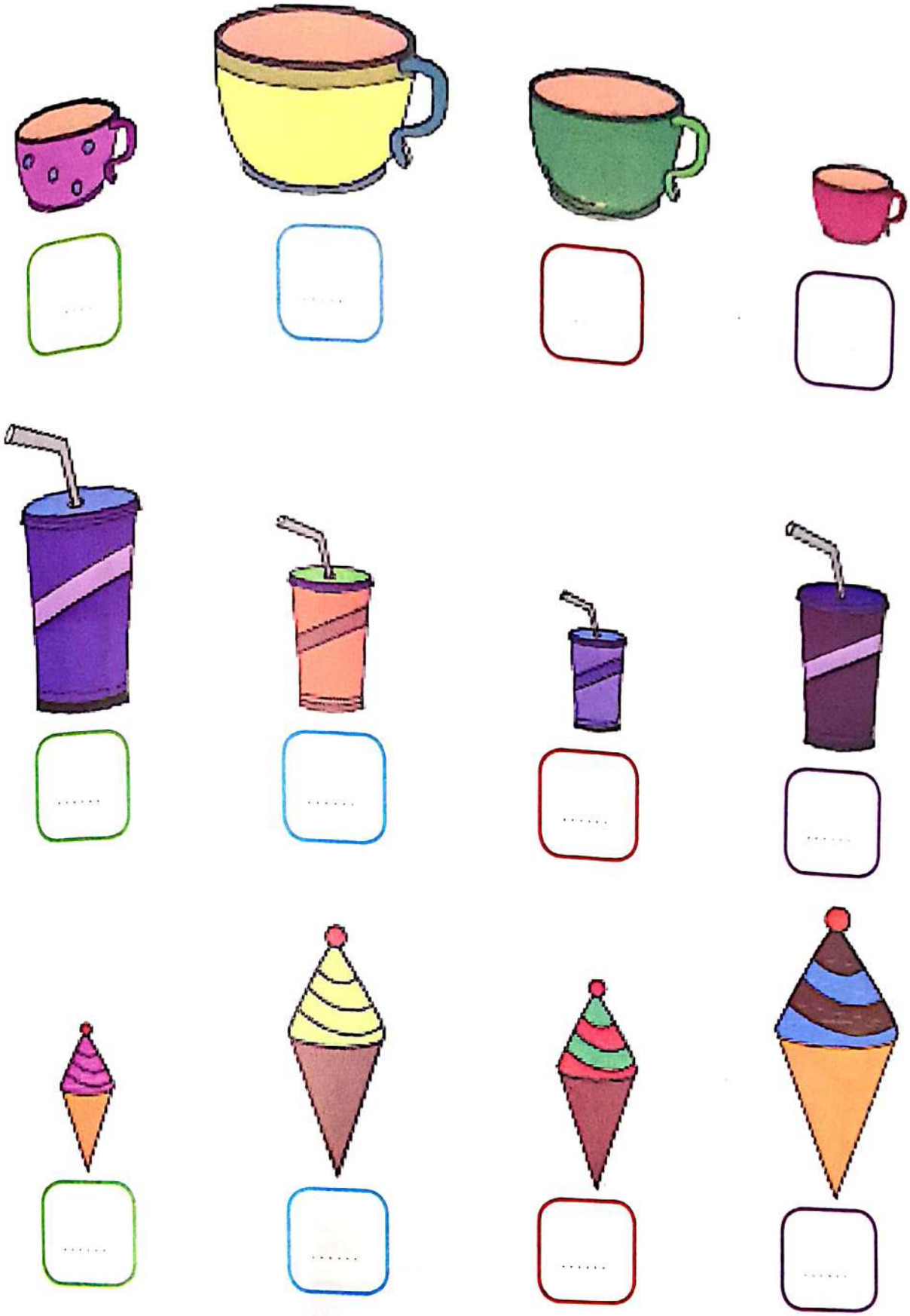

Put (✓) under the biggest object.

مع تمنياتى بالنجاح والتفوق
مستر وليد المصرى
معلم خبير رياضيات
م: ٠١٢٢٩٤٧٦٩٤٨

الممسوحة ضوئيا بـ CamScanner

Which is shorter \ Which is longer?

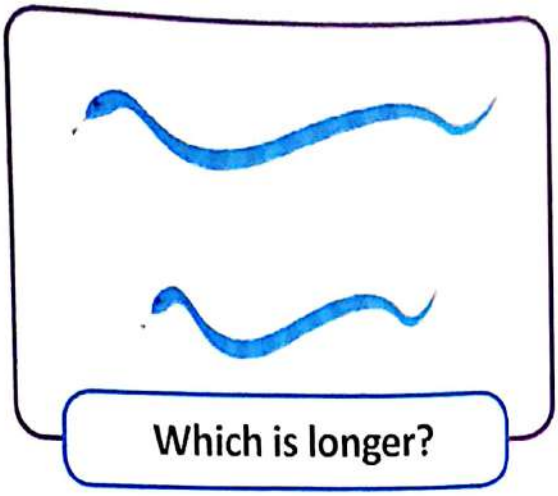

Circle according to the question in each of the following.

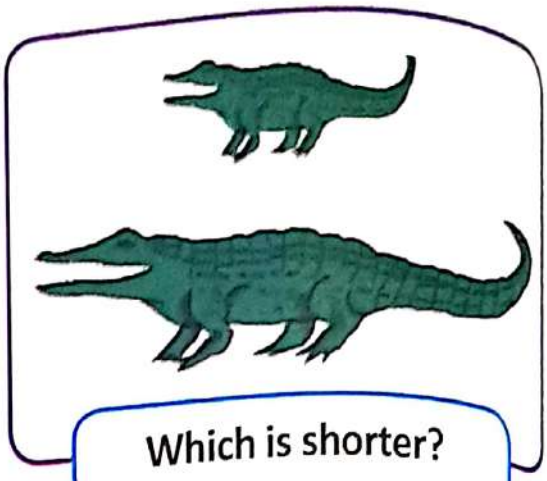

Which is longer?

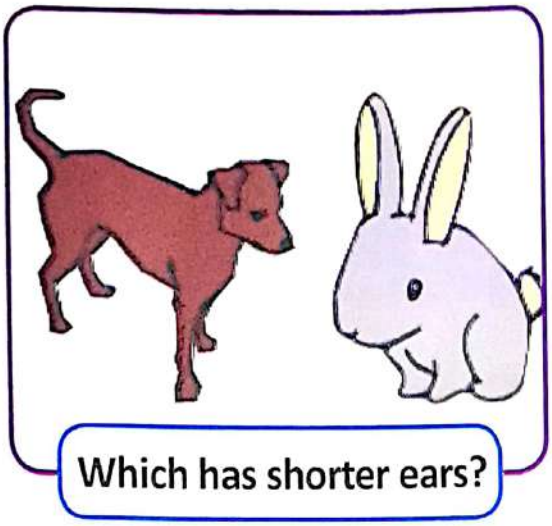

Which is shorter?

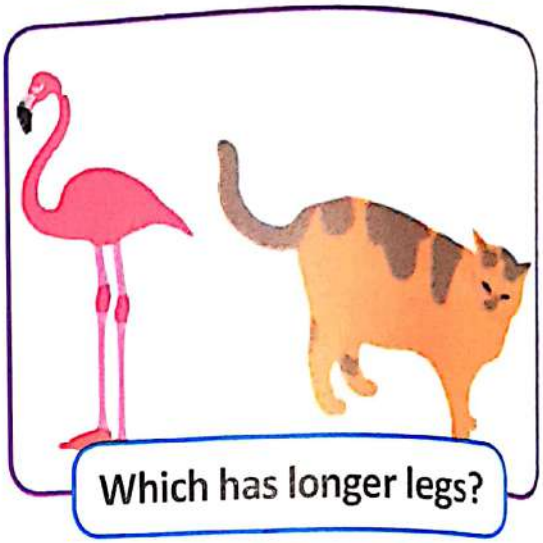

Which has shorter ears?

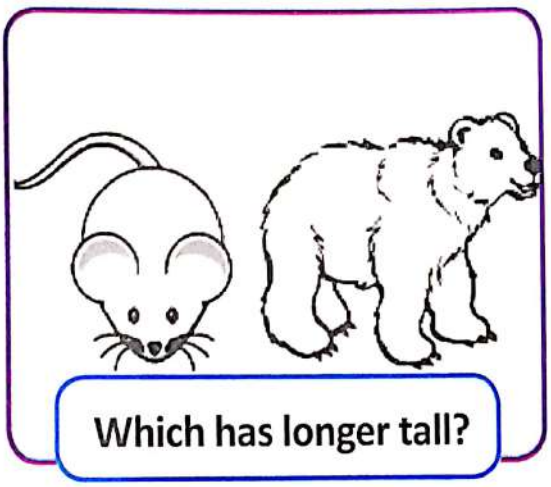

Which has longer legs?

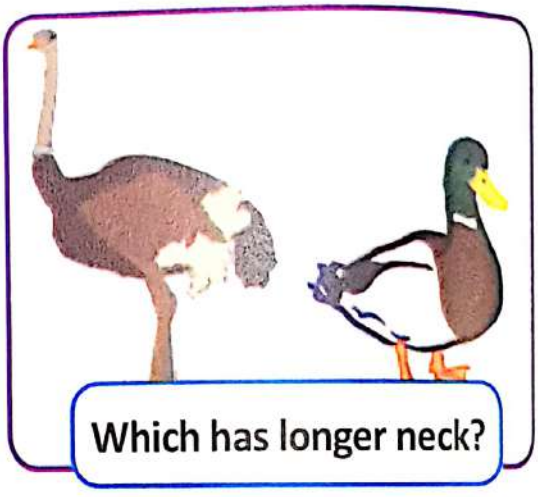

Which has longer tall?

Which has longer neck?

مع تمنياتى بالنجاح والتفوق
مستر وليد المصرى
• معلم خبير رياضيات
م : ٠١٢٢٩٤٧٦٩٤٨

الممسوحة ضوئيا بـ CamScanner

Which is heavier in each of the following?

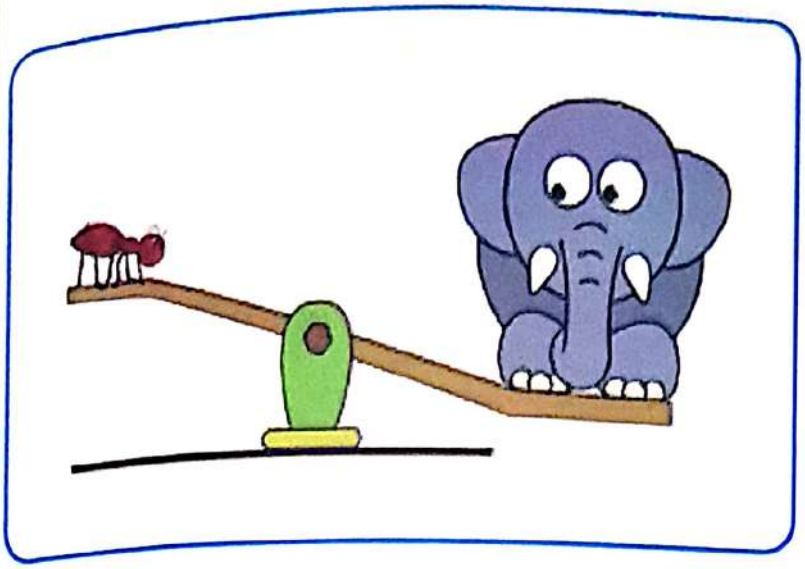

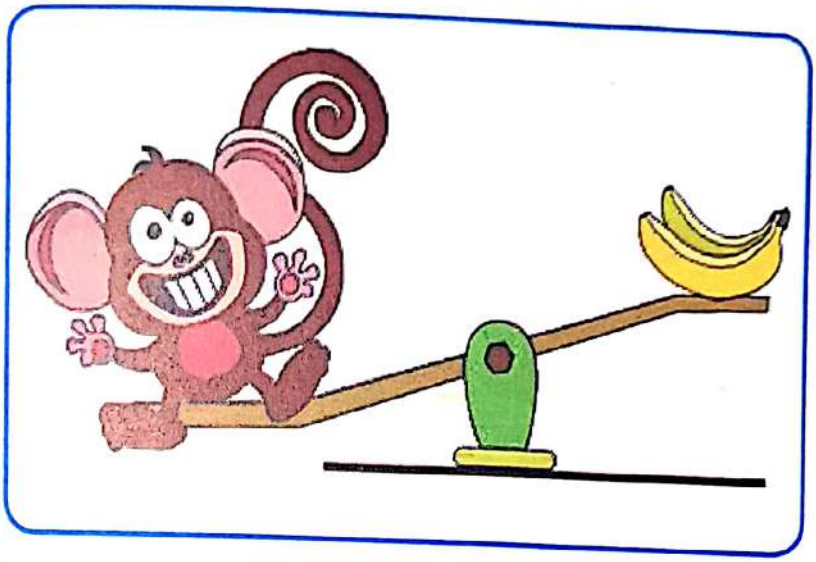

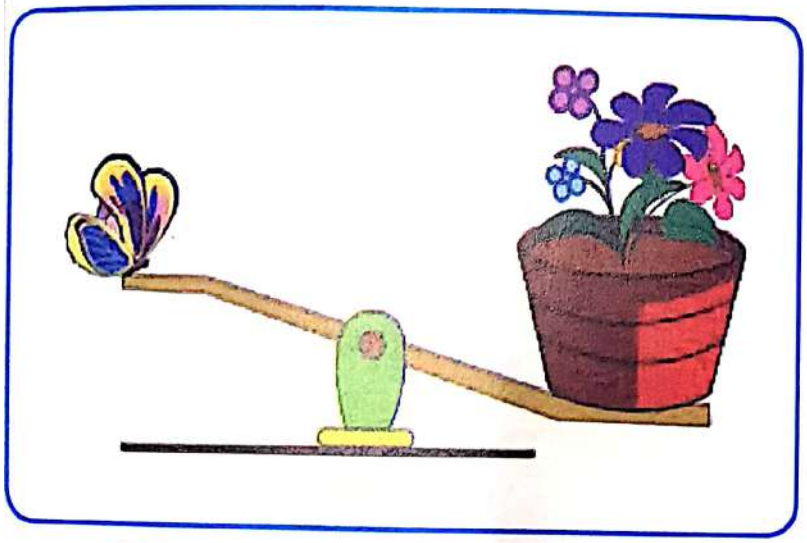

مع تمنياتى بالنجاح والتفوق
مستر وليد المصرى
معلم خبير رياضيات
م : ٠١٢٢٩٤٧٦٩٤٨

الممسوحة ضوئيا بـ CamScanner

Put (✓) under the longest object.

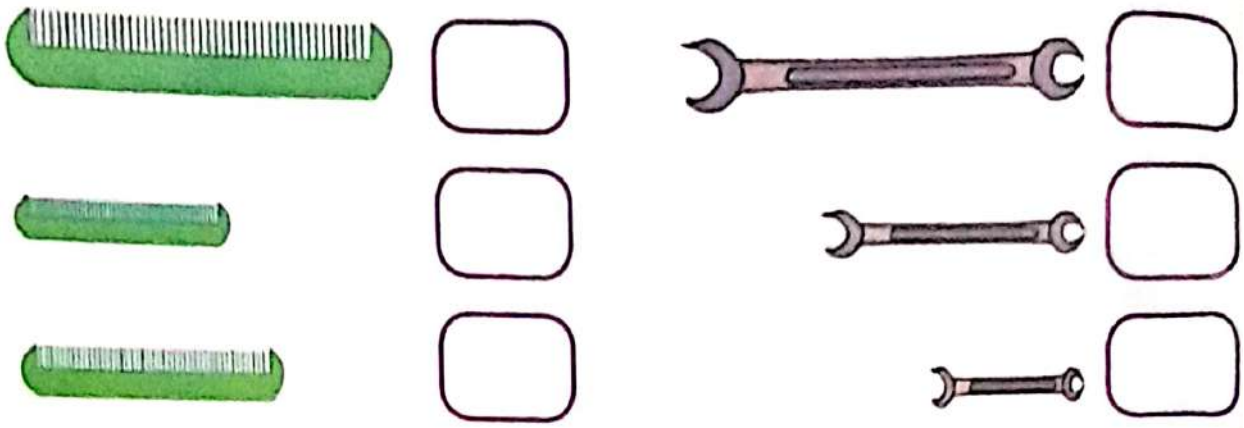

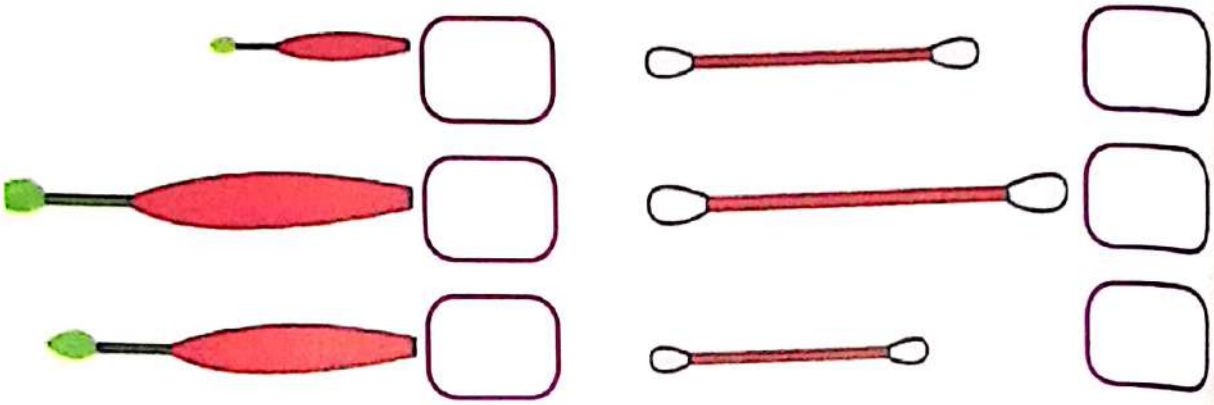

Put (✓) under the shortest object.

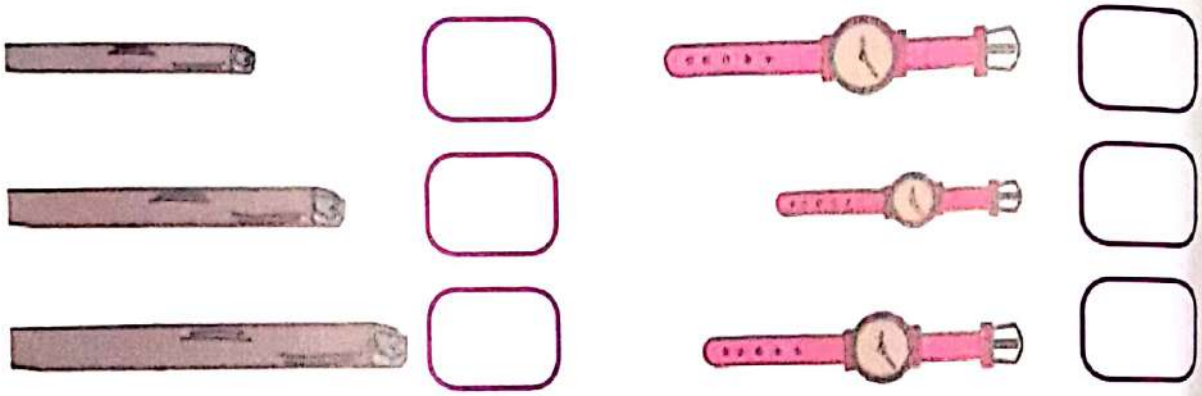

مع تمنياتي بالنجاح والتفوق
مستر وليد المصري
معلم خبير رياضيات
م: ٠١٢٢٩٤٧٦٩٤٨

الممسوحة ضوئيا بـ CamScanner

Count the fruits in each side write the addition sentence and find the total number of fruits .

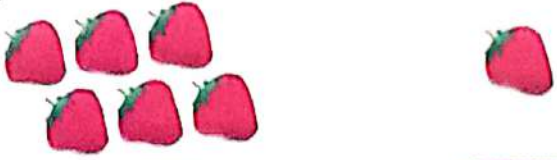

..... + ... = ...

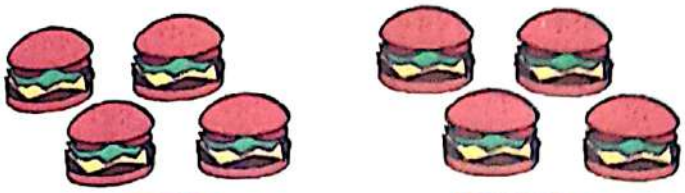

..... + ... = ...

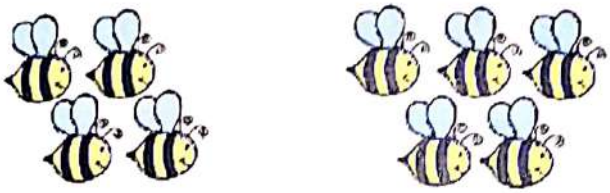

..... + ... = ...

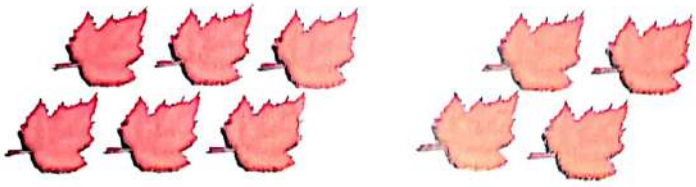

..... + ... = ...

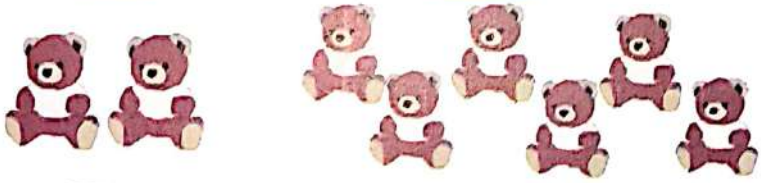

..... + ... = ...

مع تمنياتى بالنجاح والتفوق
مستر وليد المصرى
معلم خبير رياضيات
م : ٠١٢٢٩٤٧٦٩٤٨

الممسوحة ضوئيا بـ CamScanner

Color by number

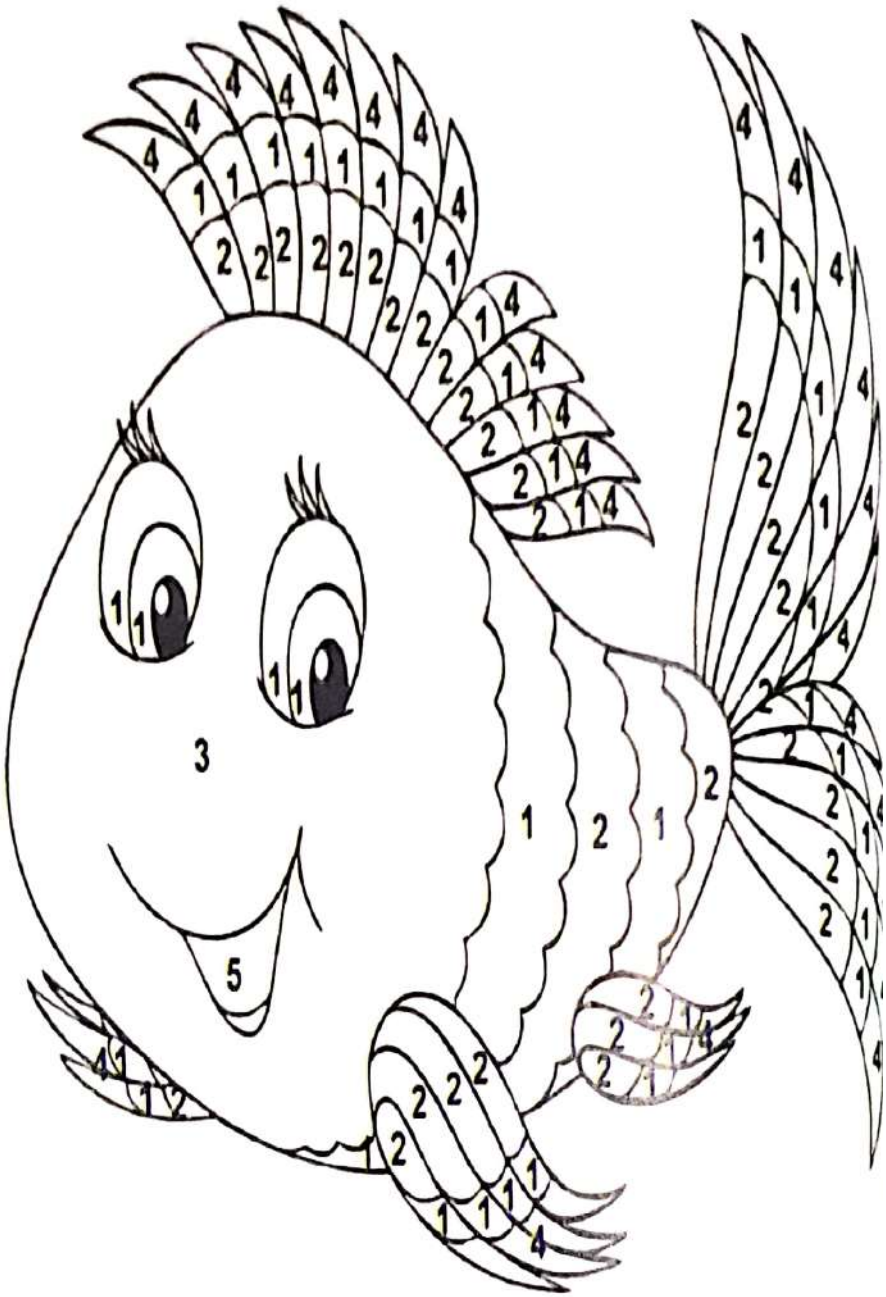

1 - Blue

2 - Orange

3 - Yellow

4 - Red

5 - Pink

6 - White

مع تمنياتى بالنجاح والتفوق
مستر وليد المصرى
معلم خبير رياضيات
م : ٠١٢٢٩٤٧٦٩٤٨

الممسوحة ضوئيا بـ CamScanner